www.20file.org

Solutions Manual for

Thermodynamics: An Engineering Approach

Seventh Edition

Yunus A. Cengel, Michael A. Boles

McGraw-Hill, 2011

Chapter 4
ENERGY ANALYSIS OF CLOSED SYSTEMS

PROPRIETARY AND CONFIDENTIAL

This Manual is the proprietary property of The McGraw-Hill Companies, Inc. ("McGraw-Hill") and protected by copyright and other state and federal laws. By opening and using this Manual the user agrees to the following restrictions, and if the recipient does not agree to these restrictions, the Manual should be promptly returned unopened to McGraw-Hill: **This Manual is being provided only to authorized professors and instructors for use in preparing for the classes using the affiliated textbook. No other use or distribution of this Manual is permitted. This Manual may not be sold and may not be distributed to or used by any student or other third party. No part of this Manual may be reproduced, displayed or distributed in any form or by any means, electronic or otherwise, without the prior written permission of McGraw-Hill.**

PROPRIETARY MATERIAL. © 2011 The McGraw-Hill Companies, Inc. Limited distribution permitted only to teachers and educators for course preparation. If you are a student using this Manual, you are using it without permission.

www.20file.org

Moving Boundary Work

4-1C Yes.

4-2C The area under the process curve, and thus the boundary work done, is greater in the constant pressure case.

4-3 $1\ \text{kPa}\cdot\text{m}^3 = 1\ \text{k(N/m}^2)\cdot\text{m}^3 = 1\ \text{kN}\cdot\text{m} = 1\ \text{kJ}$

4-4

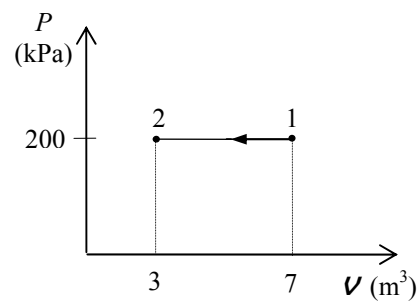

Helium is compressed in a piston-cylinder device. The initial and final temperatures of helium and the work required to compress it are to be determined.

Assumptions The process is quasi-equilibrium.

Properties The gas constant of helium is R = 2.0769 kJ/kg·K (Table A-1).

Analysis The initial specific volume is

$$v_1 = \frac{V_1}{m} = \frac{7\ \text{m}^3}{1\ \text{kg}} = 7\ \text{m}^3/\text{kg}$$

Using the ideal gas equation,

$$T_1 = \frac{P_1 v_1}{R} = \frac{(150\ \text{kPa})(7\ \text{m}^3/\text{kg})}{2.0769\ \text{kJ/kg}\cdot\text{K}} = \mathbf{505.1\ K}$$

Since the pressure stays constant,

$$T_2 = \frac{V_2}{V_1}T_1 = \frac{3\ \text{m}^3}{7\ \text{m}^3}(505.1\ \text{K}) = \mathbf{216.5\ K}$$

and the work integral expression gives

$$W_{b,\text{out}} = \int_1^2 P\,dV = P(V_2 - V_1) = (150\ \text{kPa})(3-7)\ \text{m}^3\left(\frac{1\ \text{kJ}}{1\ \text{kPa}\cdot\text{m}^3}\right) = -600\ \text{kJ}$$

That is,

$$W_{b,\text{in}} = \mathbf{600\ kJ}$$

PROPRIETARY MATERIAL. © 2011 The McGraw-Hill Companies, Inc. Limited distribution permitted only to teachers and educators for course preparation. If you are a student using this Manual, you are using it without permission.

www.20file.org

4-

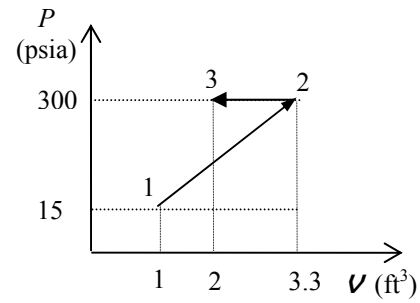

5E The boundary work done during the process shown in the figure is to be determined.

Assumptions The process is quasi-equilibrium.

Analysis The work done is equal to the the sumof the areas under the process lines 1-2 and 2-3:

$$W_{b,\text{out}} = \text{Area} = \frac{P_1 + P_2}{2}(V_2 - V_1) + P_2(V_3 - V_2)$$

$$= \frac{(300+15)\text{psia}}{2}(3.3-1)\,\text{ft}^3)\left(\frac{1\,\text{Btu}}{5.404\,\text{psia}\cdot\text{ft}^3}\right)$$

$$+(300\,\text{psia})(2-3.3)\text{ft}^3\left(\frac{1\,\text{Btu}}{5.404\,\text{psia}\cdot\text{ft}^3}\right)$$

$$= \mathbf{-5.14\ Btu}$$

The negative sign shows that the work is done on the system.

4-6

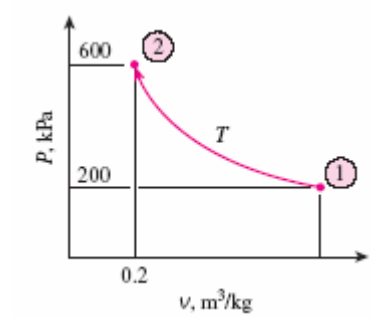

The work done during the isothermal process shown in the figure is to be determined.

Assumptions The process is quasi-equilibrium.

Analysis From the ideal gas equation,

$$P = \frac{RT}{v}$$

For an isothermal process,

$$v_1 = v_2\frac{P_2}{P_1} = (0.2\ \text{m}^3/\text{kg})\frac{600\ \text{kPa}}{200\ \text{kPa}} = 0.6\ \text{m}^3/\text{kg}$$

Substituting ideal gas equation and this result into the boundary work integral produces

$$W_{b,\text{out}} = \int_1^2 P\,dv = mRT\int_1^2 \frac{dv}{v}$$

$$= mP_1v_1\ln\frac{v_2}{v_1} = (3\ \text{kg})(200\ \text{kPa})(0.6\ \text{m}^3)\ln\frac{0.2\ \text{m}^3}{0.6\ \text{m}^3}\left(\frac{1\ \text{kJ}}{1\ \text{kPa}\cdot\text{m}^3}\right)$$

$$= \mathbf{-395.5\ kJ}$$

The negative sign shows that the work is done on the system.

PROPRIETARY MATERIAL. © 2011 The McGraw-Hill Companies, Inc. Limited distribution permitted only to teachers and educators for course preparation. If you are a student using this Manual, you are using it without permission.

www.20file.org

4-7

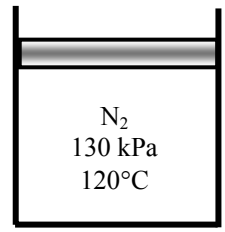

A piston-cylinder device contains nitrogen gas at a specified state. The boundary work is to be determined for the polytropic expansion of nitrogen.

Properties The gas constant for nitrogen is 0.2968 kJ/kg.K (Table A-2).

Analysis The mass and volume of nitrogen at the initial state are

$$m = \frac{P_1 V_1}{RT_1} = \frac{(130\text{ kPa})(0.07\text{ m}^3)}{(0.2968\text{ kJ/kg.K})(120+273\text{ K})} = 0.07802\text{ kg}$$

$$V_2 = \frac{mRT_2}{P_2} = \frac{(0.07802\text{ kg})(0.2968\text{ kPa.m}^3\text{/kg.K})(100+273\text{ K})}{100\text{ kPa}} = 0.08637\text{ m}^3$$

The polytropic index is determined from

$$P_1 V_1^n = P_2 V_2^n \longrightarrow (130\text{ kPa})(0.07\text{ m}^3)^n = (100\text{ kPa})(0.08637\text{ m}^3)^n \longrightarrow n = 1.249$$

The boundary work is determined from

$$W_b = \frac{P_2 V_2 - P_1 V_1}{1-n} = \frac{(100\text{ kPa})(0.08637\text{ m}^3) - (130\text{ kPa})(0.07\text{ m}^3)}{1-1.249} = \mathbf{1.86\text{ kJ}}$$

4-8

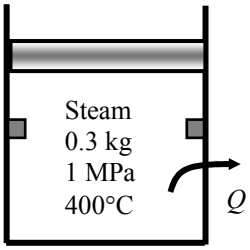

A piston-cylinder device with a set of stops contains steam at a specified state. Now, the steam is cooled. The compression work for two cases and the final temperature are to be determined.

Analysis (a) The specific volumes for the initial and final states are (Table A-6)

$$\left.\begin{array}{l} P_1 = 1\text{ MPa} \\ T_1 = 400°\text{C} \end{array}\right\} v_1 = 0.30661\text{ m}^3\text{/kg} \qquad \left.\begin{array}{l} P_2 = 1\text{ MPa} \\ T_2 = 250°\text{C} \end{array}\right\} v_2 = 0.23275\text{ m}^3\text{/kg}$$

Noting that pressure is constant during the process, the boundary work is determined from

$$W_b = mP(v_1 - v_2) = (0.3\text{ kg})(1000\text{ kPa})(0.30661 - 0.23275)\text{m}^3\text{/kg} = \mathbf{22.16\text{ kJ}}$$

(b) The volume of the cylinder at the final state is 60% of initial volume. Then, the boundary work becomes

$$W_b = mP(v_1 - 0.60 v_1) = (0.3\text{ kg})(1000\text{ kPa})(0.30661 - 0.60\times 0.30661)\text{m}^3\text{/kg} = \mathbf{36.79\text{ kJ}}$$

The temperature at the final state is

$$\left.\begin{array}{l} P_2 = 0.5\text{ MPa} \\ v_2 = (0.60\times 0.30661)\text{ m}^3\text{/kg} \end{array}\right\} T_2 = \mathbf{151.8°C} \quad \text{(Table A-5)}$$

PROPRIETARY MATERIAL. © 2011 The McGraw-Hill Companies, Inc. Limited distribution permitted only to teachers and educators for course preparation. If you are a student using this Manual, you are using it without permission.

www.20file.org

4-9

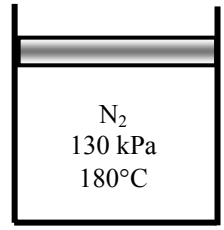

A piston-cylinder device contains nitrogen gas at a specified state. The final temperature and the boundary work are to be determined for the isentropic expansion of nitrogen.

Properties The properties of nitrogen are R = 0.2968 kJ/kg.K , k = 1.395 (Tables A-2a, A-2b)

Analysis The mass and the final volume of nitrogen are

$$m = \frac{P_1 V_1}{RT_1} = \frac{(130\text{ kPa})(0.07\text{ m}^3)}{(0.2968\text{ kJ/kg.K})(180+273\text{ K})} = 0.06768\text{ kg}$$

$$P_1 V_1^k = P_2 V_2^k \longrightarrow (130\text{ kPa})(0.07\text{ m}^3)^{1.395} = (80\text{ kPa})V_2^{1.395} \longrightarrow V_2 = 0.09914\text{ m}^3$$

The final temperature and the boundary work are determined as

$$T_2 = \frac{P_2 V_2}{mR} = \frac{(80\text{ kPa})(0.09914\text{ m}^3)}{(0.06768\text{ kg})(0.2968\text{ kPa.m}^3\text{/kg.K})} = \mathbf{395\ K}$$

$$W_b = \frac{P_2 V_2 - P_1 V_1}{1-k} = \frac{(80\text{ kPa})(0.09914\text{ m}^3) - (130\text{ kPa})(0.07\text{ m}^3)}{1-1.395} = \mathbf{2.96\ kJ}$$

4-10

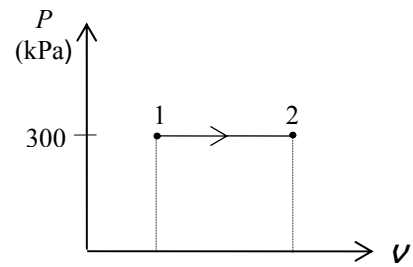

Saturated water vapor in a cylinder is heated at constant pressure until its temperature rises to a specified value. The boundary work done during this process is to be determined.

Assumptions The process is quasi-equilibrium.

Properties Noting that the pressure remains constant during this process, the specific volumes at the initial and the final states are (Table A-4 through A-6)

$$\left.\begin{array}{l} P_1 = 300\text{ kPa} \\ \text{Sat. vapor} \end{array}\right\} v_1 = v_{g@300\text{ kPa}} = 0.60582\text{ m}^3\text{/kg}$$

$$\left.\begin{array}{l} P_2 = 300\text{ kPa} \\ T_2 = 200°\text{C} \end{array}\right\} v_2 = 0.71643\text{ m}^3\text{/kg}$$

Analysis The boundary work is determined from its definition to be

$$W_{b,\text{out}} = \int_1^2 P\,dV = P(V_2 - V_1) = mP(v_2 - v_1)$$

$$= (5\text{ kg})(300\text{ kPa})(0.71643 - 0.60582)\text{ m}^3\text{/kg}\left(\frac{1\text{ kJ}}{1\text{ kPa}\cdot\text{m}^3}\right)$$

$$= \mathbf{165.9\ kJ}$$

Discussion The positive sign indicates that work is done by the system (work output).

PROPRIETARY MATERIAL. © 2011 The McGraw-Hill Companies, Inc. Limited distribution permitted only to teachers and educators for course preparation. If you are a student using this Manual, you are using it without permission.

www.20file.org

4-11

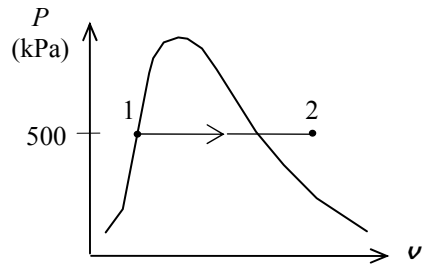

Refrigerant-134a in a cylinder is heated at constant pressure until its temperature rises to a specified value. The boundary work done during this process is to be determined.

Assumptions The process is quasi-equilibrium.

Properties Noting that the pressure remains constant during this process, the specific volumes at the initial and the final states are (Table A-11 through A-13)

$$\left.\begin{array}{l} P_1 = 500 \text{ kPa} \\ \text{Sat. liquid} \end{array}\right\} v_1 = v_{f\,@\,500\text{ kPa}} = 0.0008059 \text{ m}^3/\text{kg}$$

$$\left.\begin{array}{l} P_2 = 500 \text{ kPa} \\ T_2 = 70°\text{C} \end{array}\right\} v_2 = 0.052427 \text{ m}^3/\text{kg}$$

Analysis The boundary work is determined from its definition to be

$$m = \frac{V_1}{v_1} = \frac{0.05 \text{ m}^3}{0.0008059 \text{ m}^3/\text{kg}} = 62.04 \text{ kg}$$

and

$$W_{b,\text{out}} = \int_1^2 P\,dV = P(V_2 - V_1) = mP(v_2 - v_1)$$

$$= (62.04 \text{ kg})(500 \text{ kPa})(0.052427 - 0.0008059)\text{m}^3/\text{kg}\left(\frac{1 \text{ kJ}}{1 \text{ kPa}\cdot\text{m}^3}\right)$$

$$= \mathbf{1600\ kJ}$$

Discussion The positive sign indicates that work is done by the system (work output).

PROPRIETARY MATERIAL. © 2011 The McGraw-Hill Companies, Inc. Limited distribution permitted only to teachers and educators for course preparation. If you are a student using this Manual, you are using it without permission.

www.20file.org

4-12 Problem 4-11 is reconsidered. The effect of pressure on the work done as the pressure varies from 400 kPa to 1200 kPa is to be investigated. The work done is to be plotted versus the pressure.

Analysis The problem is solved using EES, and the solution is given below.

```
"Knowns"
Vol_1L=200 [L]
x_1=0 "saturated liquid state"
P=900 [kPa]
T_2=70 [C]

"Solution"
Vol_1=Vol_1L*convert(L,m^3)
"The work is the boundary work done by the R-134a during the constant pressure process."

W_boundary=P*(Vol_2-Vol_1)

"The mass is:"
Vol_1=m*v_1
v_1=volume(R134a,P=P,x=x_1)
Vol_2=m*v_2
v_2=volume(R134a,P=P,T=T_2)

"Plot information:"
v[1]=v_1
v[2]=v_2
P[1]=P
P[2]=P
T[1]=temperature(R134a,P=P,x=x_1)
T[2]=T_2
```

P [kPa]	$W_{boundary}$ [kJ]
200	1801
400	1661
500	1601
600	1546
700	1493
800	1442
900	1393
1000	1344
1100	1297
1200	1250

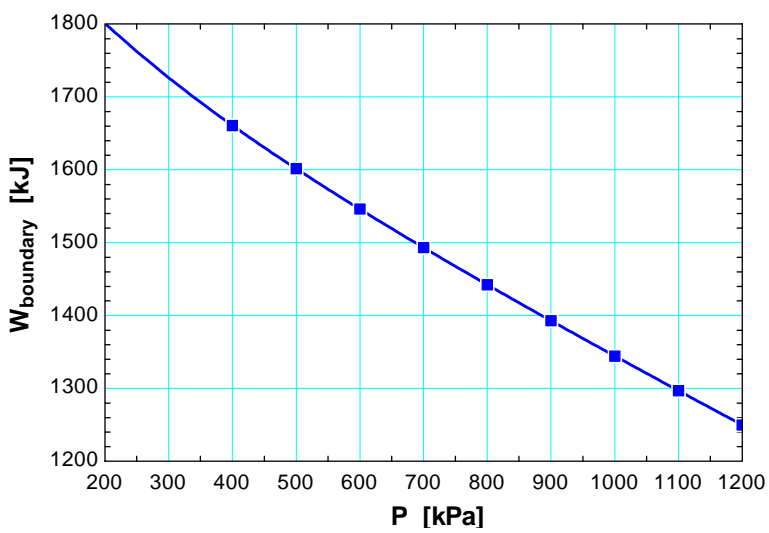

PROPRIETARY MATERIAL. © 2011 The McGraw-Hill Companies, Inc. Limited distribution permitted only to teachers and educators for course preparation. If you are a student using this Manual, you are using it without permission.

www.20file.org

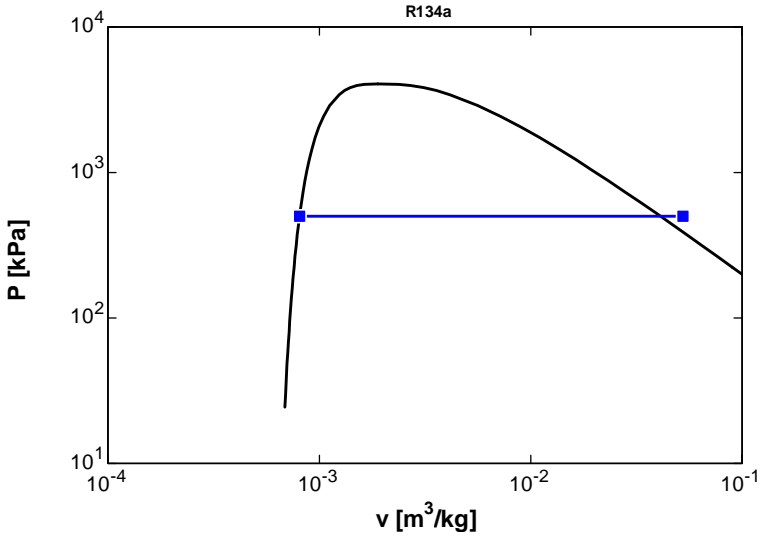

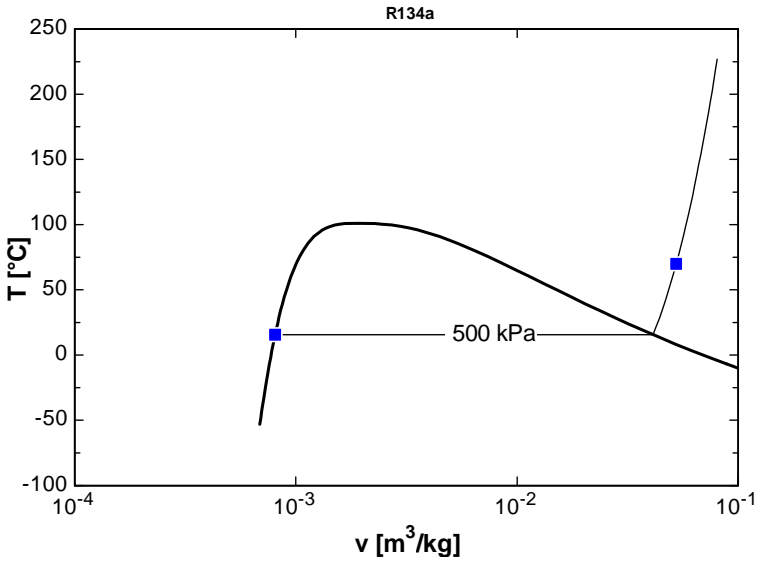

PROPRIETARY MATERIAL. © 2011 The McGraw-Hill Companies, Inc. Limited distribution permitted only to teachers and educators for course preparation. If you are a student using this Manual, you are using it without permission.

www.20file.org

4-13

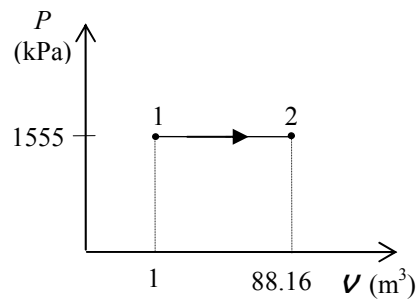

Water is expanded isothermally in a closed system. The work produced is to be determined.

Assumptions The process is quasi-equilibrium.

Analysis From water table

$$P_1 = P_2 = P_{\text{sat @ 200°C}} = 1554.9 \text{ kPa}$$
$$v_1 = v_{\text{f @ 200°C}} = 0.001157 \text{ m}^3/\text{kg}$$
$$v_2 = v_f + x v_{fg}$$
$$= 0.001157 + 0.80(0.12721 - 0.001157)$$
$$= 0.10200 \text{ m}^3/\text{kg}$$

The definition of specific volume gives

$$V_2 = V_1 \frac{v_2}{v_1} = (1 \text{ m}^3)\frac{0.10200 \text{ m}^3/\text{kg}}{0.001157 \text{ m}^3/\text{kg}} = 88.16 \text{ m}^3$$

The work done during the process is determined from

$$W_{b,\text{out}} = \int_1^2 P dV = P(V_2 - V_1) = (1554.9 \text{ kPa})(88.16 - 1)\text{m}^3\left(\frac{1 \text{ kJ}}{1 \text{ kPa} \cdot \text{m}^3}\right) = \mathbf{1.355 \times 10^5 \text{ kJ}}$$

4-14

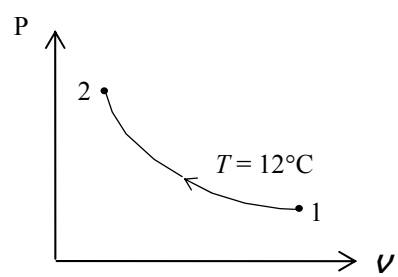

Air in a cylinder is compressed at constant temperature until its pressure rises to a specified value. The boundary work done during this process is to be determined.

Assumptions **1** The process is quasi-equilibrium. **2** Air is an ideal gas.

Properties The gas constant of air is R = 0.287 kJ/kg.K (Table A-1).

Analysis The boundary work is determined from its definition to be

$$W_{b,\text{out}} = \int_1^2 P dV = P_1 V_1 \ln\frac{V_2}{V_1} = mRT \ln\frac{P_1}{P_2}$$
$$= (2.4 \text{ kg})(0.287 \text{ kJ/kg} \cdot \text{K})(285 \text{ K})\ln\frac{150 \text{ kPa}}{600 \text{ kPa}}$$
$$= \mathbf{-272 \text{ kJ}}$$

Discussion The negative sign indicates that work is done on the system (work input).

4-15 Several sets of pressure and volume data are taken as a gas expands. The boundary work done during this process is to be determined using the experimental data.

Assumptions The process is quasi-equilibrium.

Analysis Plotting the given data on a P-V diagram on a graph paper and evaluating the area under the process curve, the work done is determined to be **0.25 kJ**.

PROPRIETARY MATERIAL. © 2011 The McGraw-Hill Companies, Inc. Limited distribution permitted only to teachers and educators for course preparation. If you are a student using this Manual, you are using it without permission.

www.20file.org

4-16

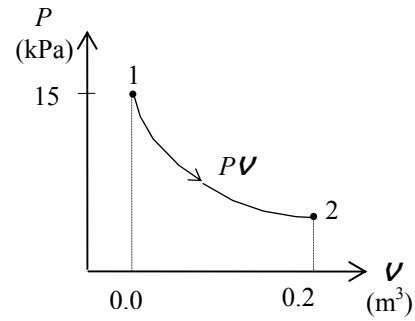

A gas in a cylinder expands polytropically to a specified volume. The boundary work done during this process is to be determined.

Assumptions The process is quasi-equilibrium.

Analysis The boundary work for this polytropic process can be determined directly from

$$P_2 = P_1\left(\frac{V_1}{V_2}\right)^n = (350\text{ kPa})\left(\frac{0.03\text{ m}^3}{0.2\text{ m}^3}\right)^{1.5} = 20.33\text{ kPa}$$

and

$$W_{b,\text{out}} = \int_1^2 P\,dV = \frac{P_2V_2 - P_1V_1}{1-n}$$

$$= \frac{(20.33\times 0.2 - 350\times 0.03)\text{ kPa}\cdot\text{m}^3}{1-1.5}\left(\frac{1\text{ kJ}}{1\text{ kPa}\cdot\text{m}^3}\right)$$

$$= \mathbf{12.9\ kJ}$$

Discussion The positive sign indicates that work is done by the system (work output).

PROPRIETARY MATERIAL. © 2011 The McGraw-Hill Companies, Inc. Limited distribution permitted only to teachers and educators for course preparation. If you are a student using this Manual, you are using it without permission.

www.20file.org

4-17 Problem 4-16 is reconsidered. The process described in the problem is to be plotted on a *P*-*V* diagram, and the effect of the polytropic exponent n on the boundary work as the polytropic exponent varies from 1.1 to 1.6 is to be plotted.

Analysis The problem is solved using EES, and the solution is given below.

```
Function BoundWork(P[1],V[1],P[2],V[2],n)
"This function returns the Boundary Work for the polytropic process.  This function is required
since the expression for boundary work depens on whether n=1 or n<>1"
  If n<>1 then
     BoundWork:=(P[2]*V[2]-P[1]*V[1])/(1-n)"Use Equation 3-22 when n=1"
  else
    BoundWork:= P[1]*V[1]*ln(V[2]/V[1]) "Use Equation 3-20 when n=1"
  endif
end

"Inputs from the diagram window"
{n=1.5
P[1] = 350 [kPa]
V[1] = 0.03 [m^3]
V[2] = 0.2 [m^3]
Gas$='AIR'}
"System:  The gas enclosed in the piston-cylinder device."
"Process: Polytropic expansion or compression, P*V^n = C"
P[2]*V[2]^n=P[1]*V[1]^n
"n = 1.3" "Polytropic exponent"

"Input Data"
W_b = BoundWork(P[1],V[1],P[2],V[2],n)"[kJ]"
"If we modify this problem and specify the mass, then we can calculate the final temperature of
the fluid for compression or expansion"
m[1] = m[2] "Conservation of mass for the closed system"
"Let's solve the problem for m[1] = 0.05 kg"
m[1] = 0.05 [kg]

"Find the temperatures from the pressure and specific volume."
T[1]=temperature(gas$,P=P[1],v=V[1]/m[1])
T[2]=temperature(gas$,P=P[2],v=V[2]/m[2])
```

PROPRIETARY MATERIAL. © 2011 The McGraw-Hill Companies, Inc. Limited distribution permitted only to teachers and educators for course preparation. If you are a student using this Manual, you are using it without permission.

www.20file.org

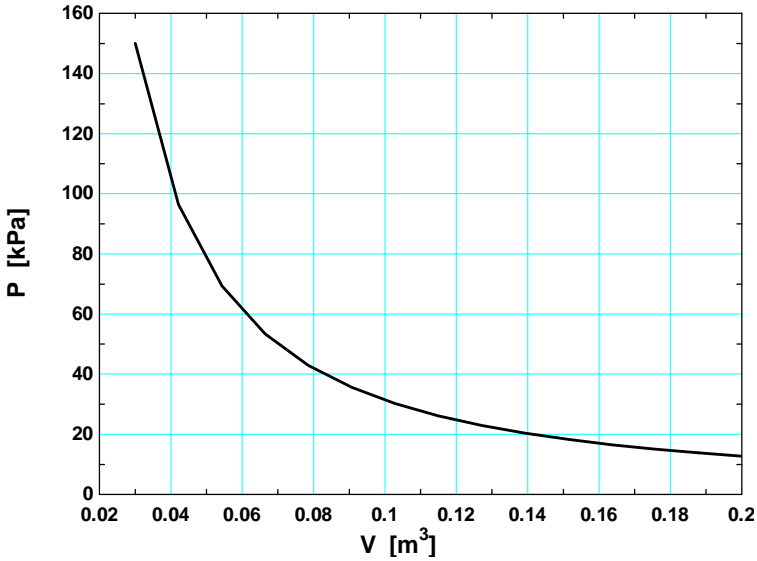

n	W_b [kJ]
1.1	18.14
1.156	17.25
1.211	16.41
1.267	15.63
1.322	14.9
1.378	14.22
1.433	13.58
1.489	12.98
1.544	12.42
1.6	11.89

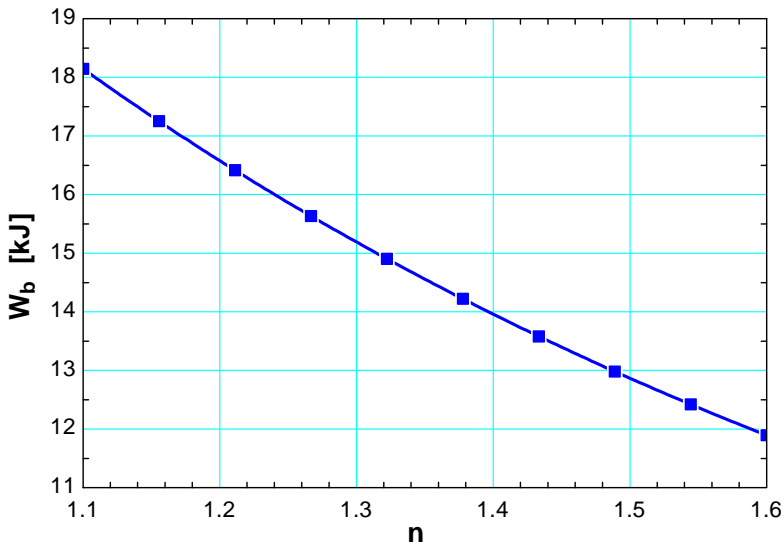

PROPRIETARY MATERIAL. © 2011 The McGraw-Hill Companies, Inc. Limited distribution permitted only to teachers and educators for course preparation. If you are a student using this Manual, you are using it without permission.

www.20file.org

4-18

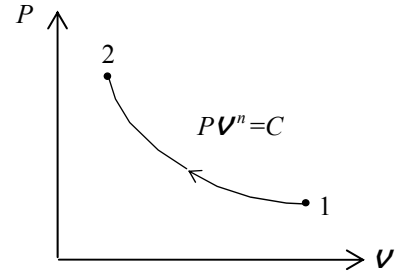

Nitrogen gas in a cylinder is compressed polytropically until the temperature rises to a specified value. The boundary work done during this process is to be determined.

Assumptions **1** The process is quasi-equilibrium. **2** Nitrogen is an ideal gas.

Properties The gas constant for nitrogen is R = 0.2968 kJ/kg.K (Table A-2a)

Analysis The boundary work for this polytropic process can be determined from

$$W_{b,\text{out}} = \int_1^2 P\,dV = \frac{P_2V_2 - P_1V_1}{1-n} = \frac{mR(T_2 - T_1)}{1-n}$$
$$= \frac{(2\text{ kg})(0.2968\text{ kJ/kg}\cdot\text{K})(360-300)\text{K}}{1-1.4}$$
$$= \mathbf{-89.0\ kJ}$$

Discussion The negative sign indicates that work is done on the system (work input).

4-19

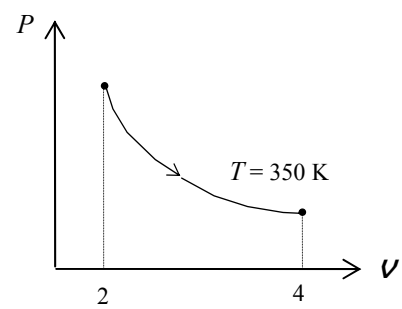

A gas whose equation of state is $\bar{v}(P + 10/\bar{v}^2) = R_uT$ expands in a cylinder isothermally to a specified volume. The unit of the quantity 10 and the boundary work done during this process are to be determined.

Assumptions The process is quasi-equilibrium.

Analysis (*a*) The term $10/\bar{v}^2$ must have pressure units since it is added to P.

Thus the quantity 10 must have the unit kPa·m^6/kmol^2.

(*b*) The boundary work for this process can be determined from

$$P = \frac{R_uT}{\bar{v}} - \frac{10}{\bar{v}^2} = \frac{R_uT}{V/N} - \frac{10}{(V/N)^2} = \frac{NR_uT}{V} - \frac{10N^2}{V^2}$$

and

$$W_{b,\text{out}} = \int_1^2 P\,dV = \int_1^2 \left(\frac{NR_uT}{V} - \frac{10N^2}{V^2}\right)dV = NR_uT\ln\frac{V_2}{V_1} + 10N^2\left(\frac{1}{V_2} - \frac{1}{V_1}\right)$$
$$= (0.2\text{ kmol})(8.314\text{ kJ/kmol}\cdot\text{K})(350\text{ K})\ln\frac{4\text{ m}^3}{2\text{ m}^3}$$
$$+ (10\text{ kPa}\cdot\text{m}^6/\text{kmol}^2)(0.5\text{kmol})^2\left(\frac{1}{4\text{ m}^3} - \frac{1}{2\text{ m}^3}\right)\left(\frac{1\text{ kJ}}{1\text{ kPa}\cdot\text{m}^3}\right)$$
$$= \mathbf{403\ kJ}$$

Discussion The positive sign indicates that work is done by the system (work output).

PROPRIETARY MATERIAL. © 2011 The McGraw-Hill Companies, Inc. Limited distribution permitted only to teachers and educators for course preparation. If you are a student using this Manual, you are using it without permission.

www.20file.org

4-20 Problem 4-19 is reconsidered. Using the integration feature, the work done is to be calculated and compared, and the process is to be plotted on a *P*-***V*** diagram.

Analysis The problem is solved using EES, and the solution is given below.

```
"Input Data"
N=0.2 [kmol]
v1_bar=2/N "[m^3/kmol]"
v2_bar=4/N "[m^3/kmol]"
T=350 [K]
R_u=8.314 [kJ/kmol-K]

"The quation of state is:"
v_bar*(P+10/v_bar^2)=R_u*T "P is in kPa"

"using the EES integral function,  the boundary work, W_bEES, is"
W_b_EES=N*integral(P,v_bar, v1_bar, v2_bar,0.01)

"We can show that W_bhand= integeral of Pdv_bar is
(one should solve for P=F(v_bar) and do the integral 'by hand' for practice)."
W_b_hand = N*(R_u*T*ln(v2_bar/v1_bar) +10*(1/v2_bar-1/v1_bar))

"To plot P vs v_bar, define P_plot =f(v_bar_plot, T) as"

{v_bar_plot*(P_plot+10/v_bar_plot^2)=R_u*T}

" P=P_plot and v_bar=v_bar_plot just to generate the parametric table for plotting purposes.  To plot P vs v_bar
for a new temperature or v_bar_plot range,  remove the '{' and '}' from the above equation, and reset the
v_bar_plot values in the Parametric Table.  Then press F3 or select Solve Table from the Calculate menu.  Next
select New Plot Window under the Plot menu to plot the new data."
```

P_{plot}	v_{plot}
290.9	10
261.8	11.11
238	12.22
218.2	13.33
201.4	14.44
187	15.56
174.6	16.67
163.7	17.78
154	18.89
145.5	20

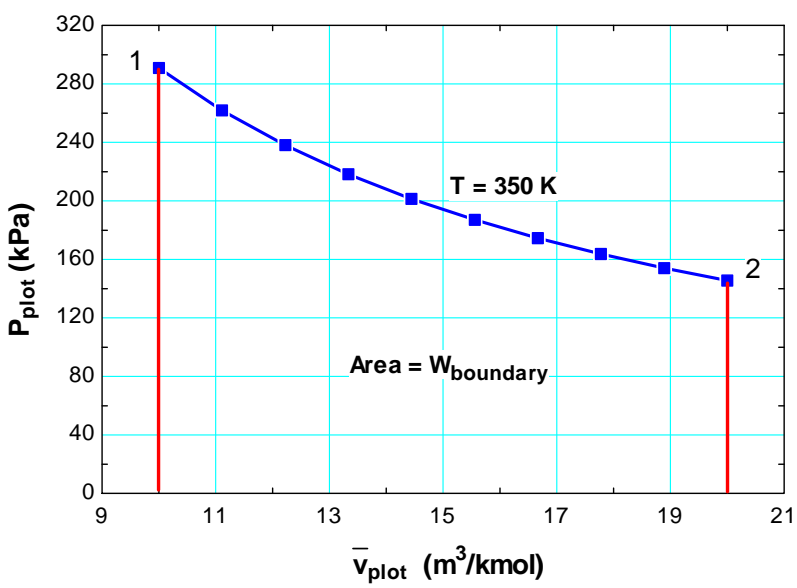

PROPRIETARY MATERIAL. © 2011 The McGraw-Hill Companies, Inc. Limited distribution permitted only to teachers and educators for course preparation. If you are a student using this Manual, you are using it without permission.

www.20file.org

4-21 CO_2 gas in a cylinder is compressed until the volume drops to a specified value. The pressure changes during the process with volume as $P = aV^{-2}$. The boundary work done during this process is to be determined.

Assumptions The process is quasi-equilibrium.

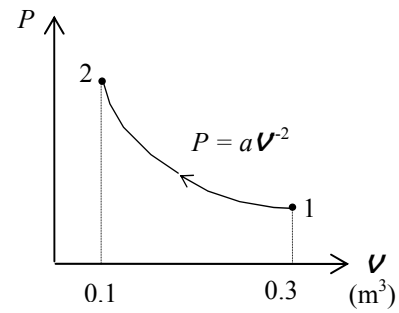

Analysis The boundary work done during this process is determined from

$$W_{b,\text{out}} = \int_1^2 P\,dV = \int_1^2 \left(\frac{a}{V^2}\right) dV = -a\left(\frac{1}{V_2} - \frac{1}{V_1}\right)$$

$$= -(8\ \text{kPa}\cdot\text{m}^6)\left(\frac{1}{0.1\ \text{m}^3} - \frac{1}{0.3\ \text{m}^3}\right)\left(\frac{1\ \text{kJ}}{1\ \text{kPa}\cdot\text{m}^3}\right)$$

$$= \mathbf{-53.3\ \ kJ}$$

Discussion The negative sign indicates that work is done on the system (work input).

4-22E A gas in a cylinder is heated and is allowed to expand to a specified pressure in a process during which the pressure changes linearly with volume. The boundary work done during this process is to be determined.

Assumptions The process is quasi-equilibrium.

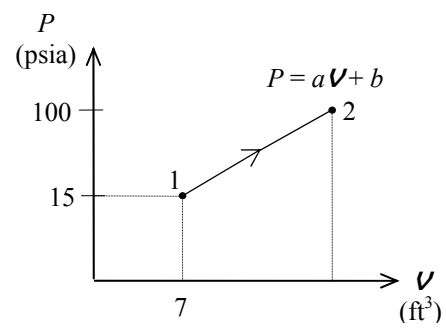

Analysis (*a*) The pressure of the gas changes linearly with volume, and thus the process curve on a P-V diagram will be a straight line. The boundary work during this process is simply the area under the process curve, which is a trapezoidal. Thus,

At state 1:

$$P_1 = aV_1 + b$$
$$15\ \text{psia} = (5\ \text{psia/ft}^3)(7\ \text{ft}^3) + b$$
$$b = -20\ \text{psia}$$

At state 2:

$$P_2 = aV_2 + b$$
$$100\ \text{psia} = (5\ \text{psia/ft}^3)V_2 + (-20\ \text{psia})$$
$$V_2 = 24\ \text{ft}^3$$

and,

$$W_{b,\text{out}} = \text{Area} = \frac{P_1 + P_2}{2}(V_2 - V_1) = \frac{(100+15)\text{psia}}{2}(24-7)\text{ft}^3\left(\frac{1\ \text{Btu}}{5.4039\ \text{psia}\cdot\text{ft}^3}\right)$$

$$= \mathbf{181\ \ Btu}$$

Discussion The positive sign indicates that work is done by the system (work output).

PROPRIETARY MATERIAL. © 2011 The McGraw-Hill Companies, Inc. Limited distribution permitted only to teachers and educators for course preparation. If you are a student using this Manual, you are using it without permission.

www.20file.org

4-23 A piston-cylinder device contains nitrogen gas at a specified state. The boundary work is to be determined for the isothermal expansion of nitrogen.

Properties The properties of nitrogen are R = 0.2968 kJ/kg.K , k = 1.4 (Table A-2a).

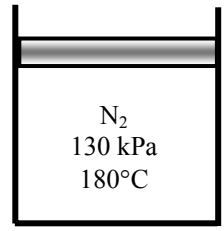

Analysis We first determine initial and final volumes from ideal gas relation, and find the boundary work using the relation for isothermal expansion of an ideal gas

$$V_1 = \frac{mRT}{P_1} = \frac{(0.25\text{ kg})(0.2968\text{ kJ/kg.K})(180+273\text{ K})}{(130\text{ kPa})} = 0.2586\text{ m}^3$$

$$V_2 = \frac{mRT}{P_2} = \frac{(0.25\text{ kg})(0.2968\text{ kJ/kg.K})(180+273\text{ K})}{80\text{ kPa}} = 0.4202\text{ m}^3$$

$$W_b = P_1V_1\ln\left(\frac{V_2}{V_1}\right) = (130\text{ kPa})(0.2586\text{ m}^3)\ln\left(\frac{0.4202\text{ m}^3}{0.2586\text{ m}^3}\right) = \mathbf{16.3\text{ kJ}}$$

4-24 A piston-cylinder device contains air gas at a specified state. The air undergoes a cycle with three processes. The boundary work for each process and the net work of the cycle are to be determined.

Properties The properties of air are R = 0.287 kJ/kg.K , k = 1.4 (Table A-2a).

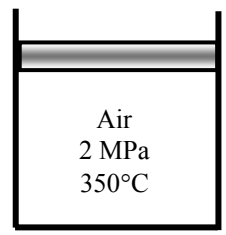

Analysis For the isothermal expansion process:

$$V_1 = \frac{mRT}{P_1} = \frac{(0.15\text{ kg})(0.287\text{ kJ/kg.K})(350+273\text{ K})}{(2000\text{ kPa})} = 0.01341\text{ m}^3$$

$$V_2 = \frac{mRT}{P_2} = \frac{(0.15\text{ kg})(0.287\text{ kJ/kg.K})(350+273\text{ K})}{(500\text{ kPa})} = 0.05364\text{ m}^3$$

$$W_{b,1-2} = P_1V_1\ln\left(\frac{V_2}{V_1}\right) = (2000\text{ kPa})(0.01341\text{ m}^3)\ln\left(\frac{0.05364\text{ m}^3}{0.01341\text{ m}^3}\right) = \mathbf{37.18\text{ kJ}}$$

For the polytropic compression process:

$$P_2V_2^n = P_3V_3^n \longrightarrow (500\text{ kPa})(0.05364\text{ m}^3)^{1.2} = (2000\text{ kPa})V_3^{1.2} \longrightarrow V_3 = 0.01690\text{ m}^3$$

$$W_{b,2-3} = \frac{P_3V_3 - P_2V_2}{1-n} = \frac{(2000\text{ kPa})(0.01690\text{ m}^3) - (500\text{ kPa})(0.05364\text{ m}^3)}{1-1.2} = \mathbf{-34.86\text{ kJ}}$$

For the constant pressure compression process:

$$W_{b,3-1} = P_3(V_1 - V_3) = (2000\text{ kPa})(0.01341 - 0.01690)\text{m}^3 = \mathbf{-6.97\text{ kJ}}$$

The net work for the cycle is the sum of the works for each process

$$W_{\text{net}} = W_{b,1-2} + W_{b,2-3} + W_{b,3-1} = 37.18 + (-34.86) + (-6.97) = \mathbf{-4.65\text{ kJ}}$$

PROPRIETARY MATERIAL. © 2011 The McGraw-Hill Companies, Inc. Limited distribution permitted only to teachers and educators for course preparation. If you are a student using this Manual, you are using it without permission.

www.20file.org

4-25 A saturated water mixture contained in a spring-loaded piston-cylinder device is heated until the pressure and temperature rises to specified values. The work done during this process is to be determined.

Assumptions The process is quasi-equilibrium.

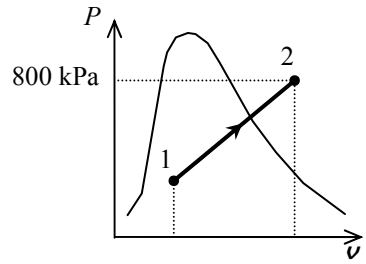

Analysis The initial state is saturated mixture at 90°C. The pressure and the specific volume at this state are (Table A-4),

$$P_1 = 70.183 \text{ kPa}$$
$$\boldsymbol{v}_1 = \boldsymbol{v}_f + x\boldsymbol{v}_{fg}$$
$$= 0.001036 + (0.10)(2.3593 - 0.001036)$$
$$= 0.23686 \text{ m}^3/\text{kg}$$

The final specific volume at 800 kPa and 250°C is (Table A-6)

$$\boldsymbol{v}_2 = 0.29321 \text{ m}^3/\text{kg}$$

Since this is a linear process, the work done is equal to the area under the process line 1-2:

$$W_{b,\text{out}} = \text{Area} = \frac{P_1 + P_2}{2} m(\boldsymbol{v}_2 - \boldsymbol{v}_1)$$
$$= \frac{(70.183 + 800)\text{kPa}}{2}(1 \text{ kg})(0.29321 - 0.23686)\text{m}^3\left(\frac{1 \text{ kJ}}{1 \text{ kPa} \cdot \text{m}^3}\right)$$
$$= \mathbf{24.52 \text{ kJ}}$$

4-26 A saturated water mixture contained in a spring-loaded piston-cylinder device is cooled until it is saturated liquid at a specified temperature. The work done during this process is to be determined.

Assumptions The process is quasi-equilibrium.

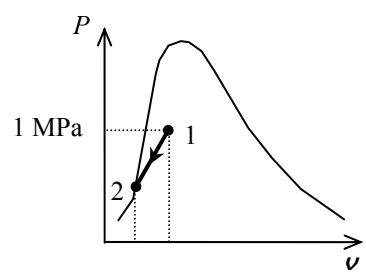

Analysis The initial state is saturated mixture at 1 MPa. The specific volume at this state is (Table A-5),

$$\boldsymbol{v}_1 = \boldsymbol{v}_f + x\boldsymbol{v}_{fg}$$
$$= 0.001127 + (0.30)(0.19436 - 0.001127)$$
$$= 0.059097 \text{ m}^3/\text{kg}$$

The final state is saturated liquid at 100°C (Table A-4)

$$P_2 = 101.42 \text{ kPa}$$
$$\boldsymbol{v}_2 = \boldsymbol{v}_f = 0.001043 \text{ m}^3/\text{kg}$$

Since this is a linear process, the work done is equal to the area under the process line 1-2:

$$W_{b,\text{out}} = \text{Area} = \frac{P_1 + P_2}{2} m(\boldsymbol{v}_2 - \boldsymbol{v}_1)$$
$$= \frac{(1000 + 101.42)\text{kPa}}{2}(1.5 \text{ kg})(0.001043 - 0.059097)\text{m}^3\left(\frac{1 \text{ kJ}}{1 \text{ kPa} \cdot \text{m}^3}\right)$$
$$= \mathbf{-48.0 \text{ kJ}}$$

The negative sign shows that the work is done on the system in the amount of 48.0 kJ.

PROPRIETARY MATERIAL. © 2011 The McGraw-Hill Companies, Inc. Limited distribution permitted only to teachers and educators for course preparation. If you are a student using this Manual, you are using it without permission.

www.20file.org

4-27 An ideal gas undergoes two processes in a piston-cylinder device. The process is to be sketched on a P-V diagram; an expression for the ratio of the compression to expansion work is to be obtained and this ratio is to be calculated for given values of n and r.

Assumptions The process is quasi-equilibrium.

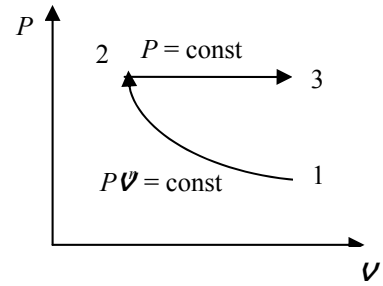

Analysis (a) The processes on a P-V diagram is as follows:

(b) The ratio of the compression-to-expansion work is called the back-work ratio BWR.

Process 1-2: $$W_{b,1-2} = \int_1^2 P\,dV$$

The process is PV = constant, , $P = \dfrac{\text{constant}}{V^n}$, and the integration results in

$$W_{b,1\text{-}2} = \frac{P_2V_2 - P_1V_1}{1-n} = \frac{mR(T_2 - T_1)}{1-n}$$

where the ideal gas law has been used. However, the compression work is

$$W_{\text{comp}} = -W_{\text{b,1-2}} = \frac{mR(T_2 - T_1)}{n-1}$$

Process 2-3: $$W_{b,2-3} = \int_2^3 P\,dV$$

The process is P = constant and the integration gives

$$W_{b,2-3} = P(V_3 - V_2)$$

where $P = P_2 = P_3$. Using the ideal gas law, the expansion work is

$$W_{\text{exp}} = W_{\text{b,2-3}} = mR(T_3 - T_2)$$

The back-work ratio is defined as

$$BWR = \frac{W_{\text{comp}}}{W_{\text{exp}}} = \frac{\dfrac{mR(T_2 - T_1)}{n-1}}{mR(T_3 - T_2)} = \frac{1}{n-1}\frac{(T_2 - T_1)}{(T_3 - T_2)} = \frac{1}{n-1}\frac{T_2}{T_2}\frac{(1 - T_1/T_2)}{(T_3/T_2 - 1)} = \frac{1}{n-1}\frac{(1 - T_1/T_2)}{(T_3/T_2 - 1)}$$

Since process 1-2 is polytropic, the temperature-volume relation for the ideal gas is

$$\frac{T_1}{T_2} = \left(\frac{V_2}{V_1}\right)^{n-1} = \left(\frac{1}{r}\right)^{n-1} = r^{1-n}$$

where r is the compression ratio V_1/V_2. Since process 2-3 is constant pressure, the combined ideal gas law gives

$$\frac{P_3V_3}{T_3} = \frac{P_2V_2}{T_2} \text{ and } P_3 = P_2, \text{ then } \frac{T_3}{T_2} = \frac{V_3}{V_2} = \frac{V_1}{V_2} = r$$

The back-work ratio becomes

$$BWR = \frac{1}{n-1}\frac{(1 - r^{1-n})}{(r-1)}$$

(c) For n = 1.4 and r = 6, the value of the BWR is

$$BWR = \frac{1}{1.4-1}\frac{(1 - 6^{1-1.4})}{(6-1)} = \mathbf{0.256}$$

PROPRIETARY MATERIAL. © 2011 The McGraw-Hill Companies, Inc. Limited distribution permitted only to teachers and educators for course preparation. If you are a student using this Manual, you are using it without permission.

www.20file.org

Closed System Energy Analysis

4-28E The table is to be completed using conservation of energy principle for a closed system.

Analysis The energy balance for a closed system can be expressed as

$$\underbrace{E_{\text{in}} - E_{\text{out}}}_{\substack{\text{Net energy transfer}\\ \text{by heat, work, and mass}}} = \underbrace{\Delta E_{\text{system}}}_{\substack{\text{Change in internal, kinetic,}\\ \text{potential, etc. energies}}}$$

$$Q_{\text{in}} - W_{\text{out}} = E_2 - E_1 = m(e_2 - e_1)$$

Application of this equation gives the following completed table:

Q_{in} (Btu)	W_{out} (Btu)	E_1 (Btu)	E_2 (Btu)	m (lbm)	$e_2 - e_1$ (Btu/lbm)
350	**510**	1020	860	3	**-53.3**
350	130	550	**770**	5	**44.0**
560	260	600	**900**	2	150
-500	**0**	1400	900	7	**-71.4**
-650	-50	1000	**400**	3	-200

4-

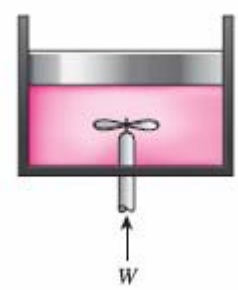

29E A piston-cylinder device involves expansion work and work input by a stirring device. The net change of internal energy is to be determined.

Assumptions **1** The system is stationary and thus the kinetic and potential energy changes are zero. **2** There are no work interactions involved **3** The thermal energy stored in the cylinder itself is negligible.

Analysis This is a closed system since no mass enters or leaves. The energy balance for this stationary closed system can be expressed as

$$\underbrace{E_{\text{in}} - E_{\text{out}}}_{\substack{\text{Net energy transfer}\\ \text{by heat, work, and mass}}} = \underbrace{\Delta E_{\text{system}}}_{\substack{\text{Change in internal, kinetic,}\\ \text{potential, etc. energies}}}$$

$$W_{\text{in}} - W_{\text{out}} = \Delta U \quad (\text{since KE} = \text{PE} = 0)$$

where

$$W_{\text{in}} = 10.28 \text{ Btu}$$

and

$$W_{\text{out}} = 15{,}000 \text{ lbf} \cdot \text{ft} = (15{,}000 \text{ lbf} \cdot \text{ft}) \frac{1 \text{ Btu}}{778.17 \text{ lbf} \cdot \text{ft}} = 19.28 \text{ Btu}$$

Substituting,

$$\Delta U = W_{\text{in}} - W_{\text{out}} = 10.28 - 19.28 = \mathbf{-9.00\ Btu}$$

PROPRIETARY MATERIAL. © 2011 The McGraw-Hill Companies, Inc. Limited distribution permitted only to teachers and educators for course preparation. If you are a student using this Manual, you are using it without permission.

www.20file.org

4-30E The heat transfer during a process that a closed system undergoes without any internal energy change is to be determined.

Assumptions **1** The system is stationary and thus the kinetic and potential energy changes are zero. **2** The compression or expansion process is quasi-equilibrium.

Analysis The energy balance for this stationary closed system can be expressed as

$$\underbrace{E_{\text{in}} - E_{\text{out}}}_{\substack{\text{Net energy transfer}\\ \text{by heat, work, and mass}}} = \underbrace{\Delta E_{\text{system}}}_{\substack{\text{Change in internal, kinetic,}\\ \text{potential, etc. energies}}}$$

$$Q_{\text{in}} - W_{\text{out}} = \Delta U = 0 \quad (\text{since KE} = \text{PE} = 0)$$

$$Q_{\text{in}} = W_{\text{out}}$$

Then,

$$Q_{\text{in}} = 1.1\times10^{6}\ \text{lbf}\cdot\text{ft}\left(\frac{1\ \text{Btu}}{778.17\ \text{lbf}\cdot\text{ft}}\right) = \mathbf{1414\ Btu}$$

4-31 Motor oil is contained in a rigid container that is equipped with a stirring device. The rate of specific energy increase is to be determined.

Analysis This is a closed system since no mass enters or leaves. The energy balance for closed system can be expressed as

$$\underbrace{E_{\text{in}} - E_{\text{out}}}_{\substack{\text{Net energy transfer}\\ \text{by heat, work, and mass}}} = \underbrace{\Delta E_{\text{system}}}_{\substack{\text{Change in internal, kinetic,}\\ \text{potential, etc. energies}}}$$

$$\dot{Q}_{\text{in}} + \dot{W}_{\text{sh,in}} = \Delta\dot{E}$$

Then,

$$\Delta\dot{E} = \dot{Q}_{\text{in}} + \dot{W}_{\text{sh,in}} = 1 + 1.5 = 2.5 = 2.5\ \text{W}$$

Dividing this by the mass in the system gives

$$\Delta\dot{e} = \frac{\Delta\dot{E}}{m} = \frac{2.5\ \text{J/s}}{1.5\ \text{kg}} = \mathbf{1.67\ J/kg\cdot s}$$

PROPRIETARY MATERIAL. © 2011 The McGraw-Hill Companies, Inc. Limited distribution permitted only to teachers and educators for course preparation. If you are a student using this Manual, you are using it without permission.

www.20file.org

4-32

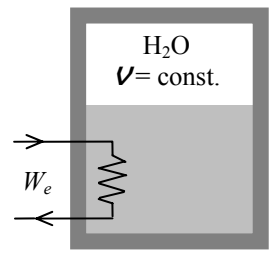

An insulated rigid tank is initially filled with a saturated liquid-vapor mixture of water. An electric heater in the tank is turned on, and the entire liquid in the tank is vaporized. The length of time the heater was kept on is to be determined, and the process is to be shown on a P-v diagram.

Assumptions **1** The tank is stationary and thus the kinetic and potential energy changes are zero. **2** The device is well-insulated and thus heat transfer is negligible. **3** The energy stored in the resistance wires, and the heat transferred to the tank itself is negligible.

Analysis We take the contents of the tank as the system. This is a closed system since no mass enters or leaves. Noting that the volume of the system is constant and thus there is no boundary work, the energy balance for this stationary closed system can be expressed as

$$\underbrace{E_{\text{in}} - E_{\text{out}}}_{\substack{\text{Net energy transfer}\\ \text{by heat, work, and mass}}} = \underbrace{\Delta E_{\text{system}}}_{\substack{\text{Change in internal, kinetic,}\\ \text{potential, etc. energies}}}$$

$$W_{e,\text{in}} = \Delta U = m(u_2 - u_1) \quad (\text{since } Q = \text{KE} = \text{PE} = 0)$$

$$\text{V}I\Delta t = m(u_2 - u_1)$$

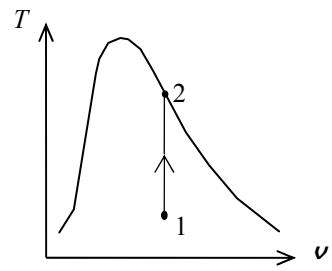

The properties of water are (Tables A-4 through A-6)

$$\left.\begin{array}{l} P_1 = 150 \text{ kPa} \\ x_1 = 0.25 \end{array}\right\} \begin{array}{ll} v_f = 0.001053, & v_g = 1.1594 \text{ m}^3/\text{kg} \\ u_f = 466.97, & u_{fg} = 2052.3 \text{ kJ/kg} \end{array}$$

$$v_1 = v_f + x_1 v_{fg} = 0.001053 + [0.25 \times (1.1594 - 0.001053)] = 0.29065 \text{ m}^3/\text{kg}$$

$$u_1 = u_f + x_1 u_{fg} = 466.97 + (0.25 \times 2052.3) = 980.03 \text{ kJ/kg}$$

$$\left.\begin{array}{l} v_2 = v_1 = 0.29065 \text{ m}^3/\text{kg} \\ \text{sat.vapor} \end{array}\right\} u_2 = u_{g@0.29065 \text{ m}^3/\text{kg}} = 2569.7 \text{ kJ/kg}$$

Substituting,

$$(110 \text{ V})(8 \text{ A})\Delta t = (2 \text{ kg})(2569.7 - 980.03)\text{kJ/kg}\left(\frac{1000 \text{ VA}}{1 \text{ kJ/s}}\right)$$

$$\Delta t = 33613 \text{ s} = \mathbf{60.2\ min}$$

PROPRIETARY MATERIAL. © 2011 The McGraw-Hill Companies, Inc. Limited distribution permitted only to teachers and educators for course preparation. If you are a student using this Manual, you are using it without permission.

www.20file.org

4-33 Problem 4-32 is reconsidered. The effect of the initial mass of water on the length of time required to completely vaporize the liquid as the initial mass varies from 1 kg to 10 kg is to be investigated. The vaporization time is to be plotted against the initial mass.

Analysis The problem is solved using EES, and the solution is given below.

```
PROCEDURE P2X2(v[1]:P[2],x[2])
Fluid$='Steam_IAPWS'
If v[1] > V_CRIT(Fluid$) then
P[2]=pressure(Fluid$,v=v[1],x=1)
x[2]=1
else
P[2]=pressure(Fluid$,v=v[1],x=0)
x[2]=0
EndIf
End

"Knowns"
{m=2 [kg]}
P[1]=150 [kPa]
y=0.75 "moisture"
Volts=110 [V]
I=8 [amp]

"Solution"
"Conservation of Energy for the closed tank:"
E_dot_in-E_dot_out=DELTAE_dot
E_dot_in=W_dot_ele  "[kW]"
W_dot_ele=Volts*I*CONVERT(J/s,kW) "[kW]"
E_dot_out=0 "[kW]"
DELTAE_dot=m*(u[2]-u[1])/DELTAt_s "[kW]"
DELTAt_min=DELTAt_s*convert(s,min) "[min]"
"The quality at state 1 is:"
Fluid$='Steam_IAPWS'
x[1]=1-y
u[1]=INTENERGY(Fluid$,P=P[1], x=x[1]) "[kJ/kg]"
v[1]=volume(Fluid$,P=P[1], x=x[1]) "[m^3/kg]"
T[1]=temperature(Fluid$,P=P[1], x=x[1]) "[C]"
"Check to see if state 2 is on the saturated liquid line or saturated vapor line:"
Call P2X2(v[1]:P[2],x[2])
u[2]=INTENERGY(Fluid$,P=P[2], x=x[2]) "[kJ/kg]"
v[2]=volume(Fluid$,P=P[2], x=x[2]) "[m^3/kg]"
T[2]=temperature(Fluid$,P=P[2], x=x[2]) "[C]"
```

PROPRIETARY MATERIAL. © 2011 The McGraw-Hill Companies, Inc. Limited distribution permitted only to teachers and educators for course preparation. If you are a student using this Manual, you are using it without permission.

www.20file.org

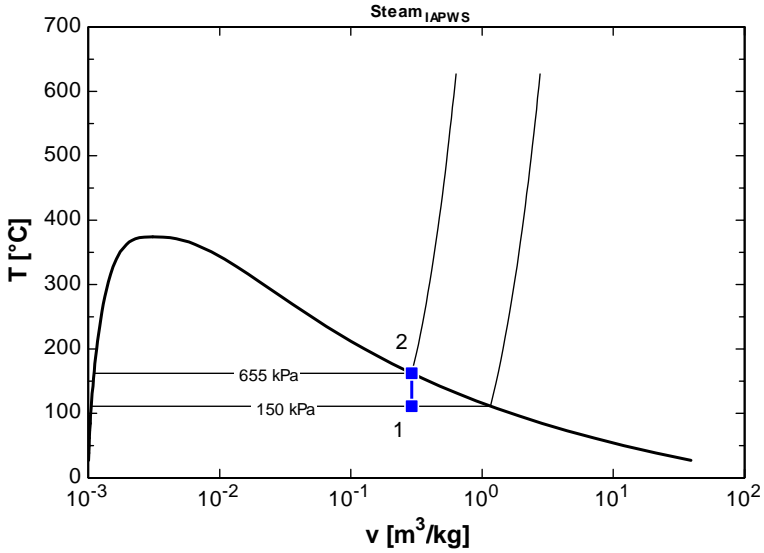

Δt_{min} [min]	m [kg]
30.11	1
60.21	2
90.32	3
120.4	4
150.5	5
180.6	6
210.7	7
240.9	8
271	9
301.1	10

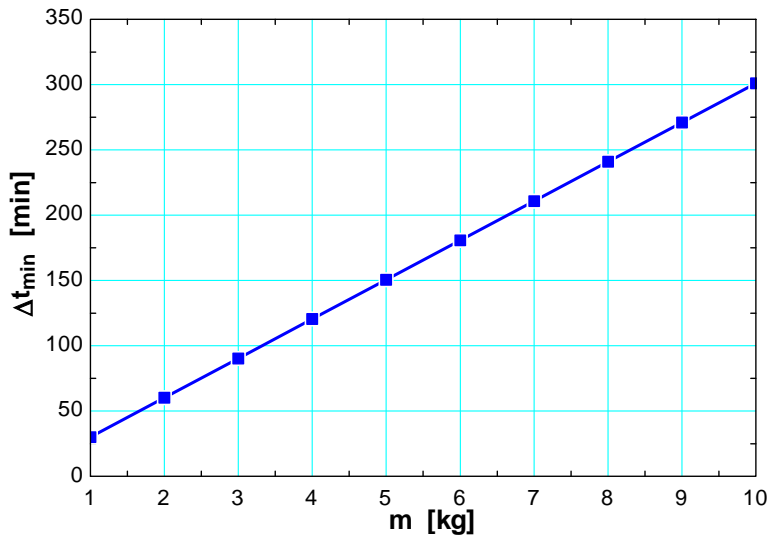

PROPRIETARY MATERIAL. © 2011 The McGraw-Hill Companies, Inc. Limited distribution permitted only to teachers and educators for course preparation. If you are a student using this Manual, you are using it without permission.

www.20file.org

4-34

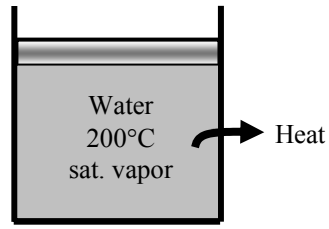

Saturated water vapor is isothermally condensed to a saturated liquid in a piston-cylinder device. The heat transfer and the work done are to be determined.

Assumptions **1** The cylinder is stationary and thus the kinetic and potential energy changes are zero. **2** There are no work interactions involved other than the boundary work. **3** The thermal energy stored in the cylinder itself is negligible. **4** The compression or expansion process is quasi-equilibrium.

Analysis We take the contents of the cylinder as the system. This is a closed system since no mass enters or leaves. The energy balance for this stationary closed system can be expressed as

$$\underbrace{E_{\text{in}} - E_{\text{out}}}_{\substack{\text{Net energy transfer}\\ \text{by heat, work, and mass}}} = \underbrace{\Delta E_{\text{system}}}_{\substack{\text{Change in internal, kinetic,}\\ \text{potential, etc. energies}}}$$

$$W_{b,\text{in}} - Q_{\text{out}} = \Delta U = m(u_2 - u_1) \quad \text{(since KE = PE = 0)}$$

$$Q_{\text{out}} = W_{b,\text{in}} - m(u_2 - u_1)$$

The properties at the initial and final states are (Table A-4)

$$\left.\begin{array}{l} T_1 = 200°\text{C} \\ x_1 = 1 \end{array}\right\} \begin{array}{l} v_1 = v_g = 0.12721\ \text{m}^3/\text{kg} \\ u_1 = u_g = 2594.2\ \text{kJ/kg} \end{array}$$

$$P_1 = P_2 = 1554.9\ \text{kPa}$$

$$\left.\begin{array}{l} T_2 = 200°\text{C} \\ x_2 = 0 \end{array}\right\} \begin{array}{l} v_2 = v_f = 0.001157\ \text{m}^3/\text{kg} \\ u_2 = u_f = 850.46\ \text{kJ/kg} \end{array}$$

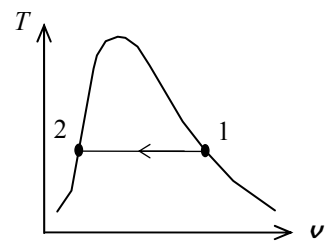

The work done during this process is

$$w_{b,\text{out}} = \int_1^2 P\,dv = P(v_2 - v_1) = (1554.9\ \text{kPa})(0.001157 - 0.12721)\ \text{m}^3/\text{kg}\left(\frac{1\ \text{kJ}}{1\ \text{kPa}\cdot\text{m}^3}\right) = -196.0\ \text{kJ/kg}$$

That is,

$$w_{b,\text{in}} = \mathbf{196.0\ kJ/kg}$$

Substituting the energy balance equation, we get

$$q_{\text{out}} = w_{b,\text{in}} - (u_2 - u_1) = w_{b,\text{in}} + u_{fg} = 196.0 + 1743.7 = \mathbf{1940\ kJ/kg}$$

PROPRIETARY MATERIAL. © 2011 The McGraw-Hill Companies, Inc. Limited distribution permitted only to teachers and educators for course preparation. If you are a student using this Manual, you are using it without permission.

www.20file.org

4-35

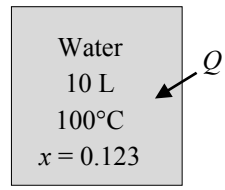

Water contained in a rigid vessel is heated. The heat transfer is to be determined.

Assumptions **1** The system is stationary and thus the kinetic and potential energy changes are zero. **2** There are no work interactions involved **3** The thermal energy stored in the vessel itself is negligible.

Analysis We take water as the system. This is a closed system since no mass enters or leaves. The energy balance for this stationary closed system can be expressed as

$$\underbrace{E_{\text{in}} - E_{\text{out}}}_{\substack{\text{Net energy transfer}\\ \text{by heat, work, and mass}}} = \underbrace{\Delta E_{\text{system}}}_{\substack{\text{Change in internal, kinetic,}\\ \text{potential, etc. energies}}}$$

$$Q_{\text{in}} = \Delta U = m(u_2 - u_1) \quad \text{(since KE = PE = 0)}$$

The properties at the initial and final states are (Table A-4)

$$\left.\begin{array}{l} T_1 = 100°\text{C} \\ x_1 = 0.123 \end{array}\right\} \begin{array}{l} v_1 = v_f + x v_{fg} = 0.001043 + (0.123)(1.6720 - 0.001043) = 0.2066 \text{ m}^3/\text{kg} \\ u_1 = u_f + x u_{fg} = 419.06 + (0.123)(2087.0) = 675.76 \text{ kJ/kg} \end{array}$$

$$\left.\begin{array}{l} T_2 = 150°\text{C} \\ v_2 = v_1 = 0.2066 \text{ m}^3/\text{kg} \end{array}\right\} \begin{array}{l} x_2 = \dfrac{v_2 - v_f}{v_{fg}} = \dfrac{0.2066\text{-}0.001091}{0.39248\text{-}0.001091} = 0.5250 \\ u_2 = u_f + x_2 u_{fg} \\ \quad = 631.66 + (0.5250)(1927.4) = 1643.5 \text{ kJ/kg} \end{array}$$

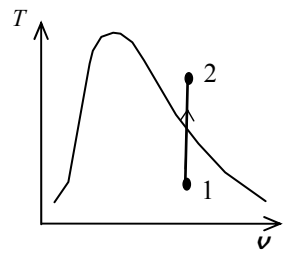

The mass in the system is

$$m = \frac{V_1}{v_1} = \frac{0.100 \text{ m}^3}{0.2066 \text{ m}^3/\text{kg}} = 0.04841 \text{ kg}$$

Substituting,

$$Q_{\text{in}} = m(u_2 - u_1) = (0.04841 \text{ kg})(1643.5 - 675.76) \text{ kJ/kg} = \mathbf{46.9\ kJ}$$

PROPRIETARY MATERIAL. © 2011 The McGraw-Hill Companies, Inc. Limited distribution permitted only to teachers and educators for course preparation. If you are a student using this Manual, you are using it without permission.

www.20file.org

4-36

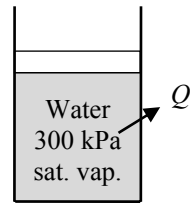

Saturated vapor water is cooled at constant temperature (and pressure) to a saturated liquid. The heat rejected is to be determined.

Assumptions **1** The cylinder is stationary and thus the kinetic and potential energy changes are zero. **2** There are no work interactions involved other than the boundary work. **3** The thermal energy stored in the cylinder itself is negligible. **4** The compression or expansion process is quasi-equilibrium.

Analysis We take the contents of the cylinder as the system. This is a closed system since no mass enters or leaves. The energy balance for this stationary closed system can be expressed as

$$\underbrace{E_{\text{in}} - E_{\text{out}}}_{\substack{\text{Net energy transfer}\\ \text{by heat, work, and mass}}} = \underbrace{\Delta E_{\text{system}}}_{\substack{\text{Change in internal, kinetic,}\\ \text{potential, etc. energies}}}$$

$$-Q_{\text{out}} - W_{b,\text{out}} = \Delta U = m(u_2 - u_1) \quad \text{(since KE = PE = 0)}$$

$$-Q_{\text{out}} = W_{b,\text{out}} + m(u_2 - u_1)$$

$$-Q_{\text{out}} = m(h_2 - h_1)$$

$$Q_{\text{out}} = m(h_1 - h_2)$$

$$q_{\text{out}} = h_1 - h_2$$

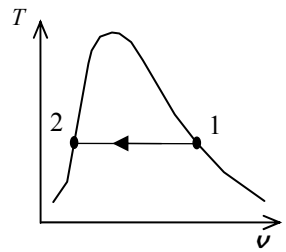

since $\Delta U + W_b = \Delta H$ during a constant pressure quasi-equilibrium process. Since water changes from saturated liquid to saturated vapor, we have

$$q_{\text{out}} = h_g - h_f = h_{fg\,@\,300\text{ kPa}} = \mathbf{2163.5\ kJ/kg} \quad \text{(Table A-5)}$$

Note that the temperature also remains constant during the process and it is the saturation temperature at 300 kPa, which is 133.5°C.

PROPRIETARY MATERIAL. © 2011 The McGraw-Hill Companies, Inc. Limited distribution permitted only to teachers and educators for course preparation. If you are a student using this Manual, you are using it without permission.

www.20file.org

4-37 Saturated vapor water is cooled at constant pressure to a saturated liquid. The heat transferred and the work done are to be determined.

Assumptions **1** The cylinder is stationary and thus the kinetic and potential energy changes are zero. **2** There are no work interactions involved other than the boundary work. **3** The thermal energy stored in the cylinder itself is negligible. **4** The compression or expansion process is quasi-equilibrium.

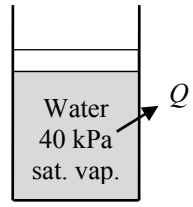

Analysis We take the contents of the cylinder as the system. This is a closed system since no mass enters or leaves. The energy balance for this stationary closed system can be expressed as

$$\underbrace{E_{\text{in}} - E_{\text{out}}}_{\substack{\text{Net energy transfer}\\ \text{by heat, work, and mass}}} = \underbrace{\Delta E_{\text{system}}}_{\substack{\text{Change in internal, kinetic,}\\ \text{potential, etc. energies}}}$$

$$-q_{\text{out}} - w_{b,\text{out}} = \Delta u = u_2 - u_1 \quad \text{(since KE = PE = 0)}$$

$$-q_{\text{out}} = w_{b,\text{out}} + (u_2 - u_1)$$

$$-q_{\text{out}} = h_2 - h_1$$

$$q_{\text{out}} = h_1 - h_2$$

since $\Delta u + w_b = \Delta h$ during a constant pressure quasi-equilibrium process. Since water changes from saturated liquid to saturated vapor, we have

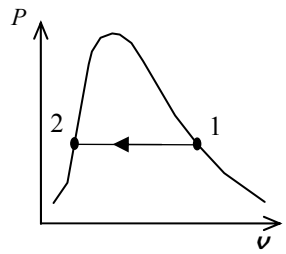

$$q_{\text{out}} = h_g - h_f = h_{fg\,@\,40\text{ kPa}} = \mathbf{2318.4\ kJ/kg} \quad \text{(Table A-5)}$$

The specific volumes at the initial and final states are

$$v_1 = v_{g\,@\,40\text{ kPa}} = 3.993\ \text{m}^3/\text{kg}$$

$$v_2 = v_{f\,@\,40\text{ kPa}} = 0.001026\ \text{m}^3/\text{kg}$$

Then the work done is determined from

$$w_{b,\text{out}} = \int_1^2 P\,dV = P(v_2 - v_1) = (40\text{ kPa})(0.001026 - 3.9933)\text{m}^3\left(\frac{1\text{ kJ}}{1\text{ kPa}\cdot\text{m}^3}\right) = \mathbf{159.7\ kJ/kg}$$

PROPRIETARY MATERIAL. © 2011 The McGraw-Hill Companies, Inc. Limited distribution permitted only to teachers and educators for course preparation. If you are a student using this Manual, you are using it without permission.

www.20file.org

4-38 A cylinder is initially filled with saturated liquid water at a specified pressure. The water is heated electrically as it is stirred by a paddle-wheel at constant pressure. The voltage of the current source is to be determined, and the process is to be shown on a P-v diagram.

Assumptions **1** The cylinder is stationary and thus the kinetic and potential energy changes are zero. **2** The cylinder is well-insulated and thus heat transfer is negligible. **3** The thermal energy stored in the cylinder itself is negligible. **4** The compression or expansion process is quasi-equilibrium.

Analysis We take the contents of the cylinder as the system. This is a closed system since no mass enters or leaves. The energy balance for this stationary closed system can be expressed as

$$\underbrace{E_{\text{in}} - E_{\text{out}}}_{\substack{\text{Net energy transfer}\\ \text{by heat, work, and mass}}} = \underbrace{\Delta E_{\text{system}}}_{\substack{\text{Change in internal, kinetic,}\\ \text{potential, etc. energies}}}$$

$$W_{\text{e,in}} + W_{\text{pw,in}} - W_{\text{b,out}} = \Delta U \quad (\text{since } Q = \text{KE} = \text{PE} = 0)$$

$$W_{\text{e,in}} + W_{\text{pw,in}} = m(h_2 - h_1)$$

$$(\mathbf{V}I\Delta t) + W_{\text{pw,in}} = m(h_2 - h_1)$$

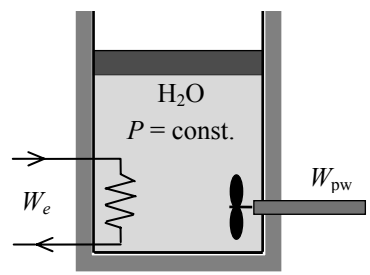

since $\Delta U + W_b = \Delta H$ during a constant pressure quasi-equilibrium process. The properties of water are (Tables A-4 through A-6)

$$\left.\begin{array}{l} P_1 = 175 \text{ kPa} \\ \text{sat.liquid} \end{array}\right\} \begin{array}{l} h_1 = h_{f@175\text{ kPa}} = 487.01 \text{ kJ/kg} \\ v_1 = v_{f@175\text{ kPa}} = 0.001057 \text{ m}^3\text{/kg} \end{array}$$

$$\left.\begin{array}{l} P_2 = 175 \text{ kPa} \\ x_2 = 0.5 \end{array}\right\} h_2 = h_f + x_2 h_{fg} = 487.01 + (0.5 \times 2213.1) = 1593.6 \text{ kJ/kg}$$

$$m = \frac{V_1}{v_1} = \frac{0.005 \text{ m}^3}{0.001057 \text{ m}^3\text{/kg}} = 4.731 \text{ kg}$$

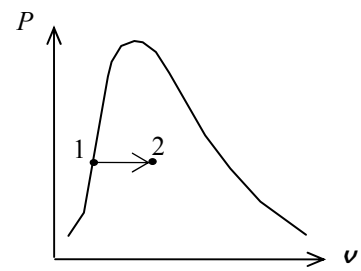

Substituting,

$$\mathbf{V}I\Delta t + (400\text{kJ}) = (4.731 \text{ kg})(1593.6 - 487.01)\text{kJ/kg}$$

$$\mathbf{V}I\Delta t = 4835 \text{ kJ}$$

$$\mathbf{V} = \frac{4835 \text{ kJ}}{(8 \text{ A})(45 \times 60 \text{ s})}\left(\frac{1000 \text{ VA}}{1 \text{ kJ/s}}\right) = \mathbf{223.9\ V}$$

PROPRIETARY MATERIAL. © 2011 The McGraw-Hill Companies, Inc. Limited distribution permitted only to teachers and educators for course preparation. If you are a student using this Manual, you are using it without permission.

www.20file.org

4-39 A cylinder equipped with an external spring is initially filled with steam at a specified state. Heat is transferred to the steam, and both the temperature and pressure rise. The final temperature, the boundary work done by the steam, and the amount of heat transfer are to be determined, and the process is to be shown on a P-v diagram.

Assumptions **1** The cylinder is stationary and thus the kinetic and potential energy changes are zero. **2** The thermal energy stored in the cylinder itself is negligible. **3** The compression or expansion process is quasi-equilibrium. **4** The spring is a linear spring.

Analysis We take the contents of the cylinder as the system. This is a closed system since no mass enters or leaves. Noting that the spring is not part of the system (it is external), the energy balance for this stationary closed system can be expressed as

$$\underbrace{E_{\text{in}} - E_{\text{out}}}_{\substack{\text{Net energy transfer}\\ \text{by heat, work, and mass}}} = \underbrace{\Delta E_{\text{system}}}_{\substack{\text{Change in internal, kinetic,}\\ \text{potential, etc. energies}}}$$

$$Q_{in} - W_{b,\text{out}} = \Delta U = m(u_2 - u_1) \quad (\text{since KE} = \text{PE} = 0)$$

$$Q_{\text{in}} = m(u_2 - u_1) + W_{b,\text{out}}$$

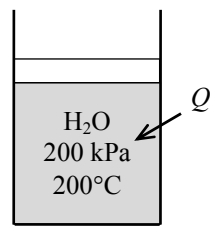

The properties of steam are (Tables A-4 through A-6)

$$\left.\begin{array}{l} P_1 = 200 \text{ kPa} \\ T_1 = 200°\text{C} \end{array}\right\} \begin{array}{l} v_1 = 1.08049 \text{ m}^3/\text{kg} \\ u_1 = 2654.6 \text{ kJ/kg} \end{array}$$

$$m = \frac{V_1}{v_1} = \frac{0.4 \text{ m}^3}{1.08049 \text{ m}^3/\text{kg}} = 0.3702 \text{ kg}$$

$$v_2 = \frac{V_2}{m} = \frac{0.6 \text{ m}^3}{0.3702 \text{ kg}} = 1.6207 \text{ m}^3/\text{kg}$$

$$\left.\begin{array}{l} P_2 = 250 \text{ kPa} \\ v_2 = 1.6207 \text{ m}^3/\text{kg} \end{array}\right\} \begin{array}{l} T_2 = \mathbf{606°C} \\ u_2 = 3312.0 \text{ kJ/kg} \end{array}$$

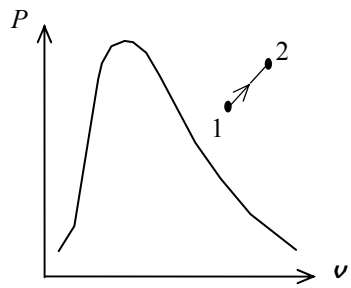

(*b*) The pressure of the gas changes linearly with volume, and thus the process curve on a P-V diagram will be a straight line. The boundary work during this process is simply the area under the process curve, which is a trapezoidal. Thus,

$$W_b = Area = \frac{P_1 + P_2}{2}(V_2 - V_1) = \frac{(200 + 250)\text{kPa}}{2}(0.6 - 0.4)\text{m}^3\left(\frac{1 \text{ kJ}}{1 \text{ kPa} \cdot \text{m}^3}\right) = \mathbf{45\ kJ}$$

(*c*) From the energy balance we have

Q_{in} = (0.3702 kg)(3312.0 - 2654.6)kJ/kg + 45 kJ = **288 kJ**

PROPRIETARY MATERIAL. © 2011 The McGraw-Hill Companies, Inc. Limited distribution permitted only to teachers and educators for course preparation. If you are a student using this Manual, you are using it without permission.

www.20file.org

4-40 Problem 4-39 is reconsidered. The effect of the initial temperature of steam on the final temperature, the work done, and the total heat transfer as the initial temperature varies from 150°C to 250°C is to be investigated. The final results are to be plotted against the initial temperature.

Analysis The problem is solved using EES, and the solution is given below.

```
"The process is given by:"
"P[2]=P[1]+k*x*A/A, and as the spring moves 'x' amount, the volume changes by V[2]-V[1]."
P[2]=P[1]+(Spring_const)*(V[2] - V[1]) "P[2] is a linear function of V[2]"
"where Spring_const = k/A, the actual spring constant divided by the piston face area"

"Conservation of mass for the closed system is:"
m[2]=m[1]

"The conservation of energy for the closed system is"
"E_in - E_out = DeltaE,  neglect DeltaKE and DeltaPE for the system"
Q_in - W_out = m[1]*(u[2]-u[1])
DELTAU=m[1]*(u[2]-u[1])

"Input Data"
P[1]=200 [kPa]
V[1]=0.4 [m^3]
T[1]=200 [C]
P[2]=250 [kPa]
V[2]=0.6 [m^3]

Fluid$='Steam_IAPWS'

m[1]=V[1]/spvol[1]
spvol[1]=volume(Fluid$,T=T[1], P=P[1])
u[1]=intenergy(Fluid$, T=T[1], P=P[1])
spvol[2]=V[2]/m[2]

"The final temperature is:"
T[2]=temperature(Fluid$,P=P[2],v=spvol[2])

u[2]=intenergy(Fluid$, P=P[2], T=T[2])
Wnet_other = 0
W_out=Wnet_other + W_b
"W_b = integral of P[2]*dV[2] for 0.5<V[2]<0.6 and is given by:"
 W_b=P[1]*(V[2]-V[1])+Spring_const/2*(V[2]-V[1])^2
```

PROPRIETARY MATERIAL. © 2011 The McGraw-Hill Companies, Inc. Limited distribution permitted only to teachers and educators for course preparation. If you are a student using this Manual, you are using it without permission.

www.20file.org

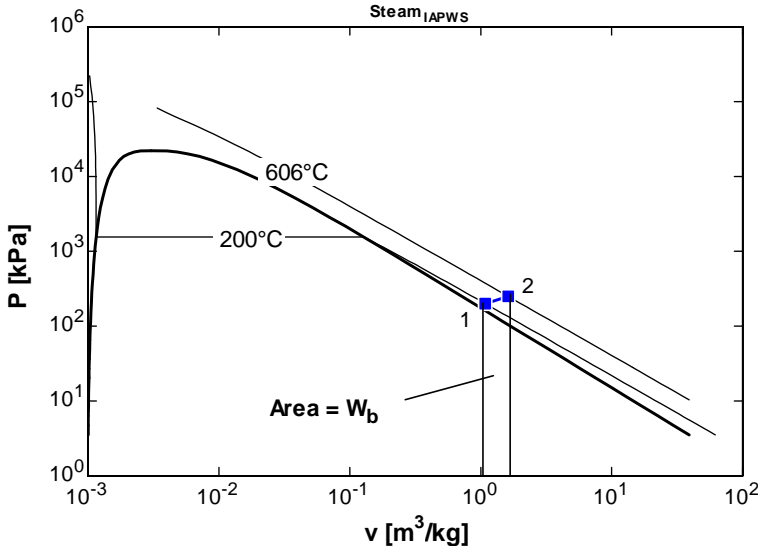

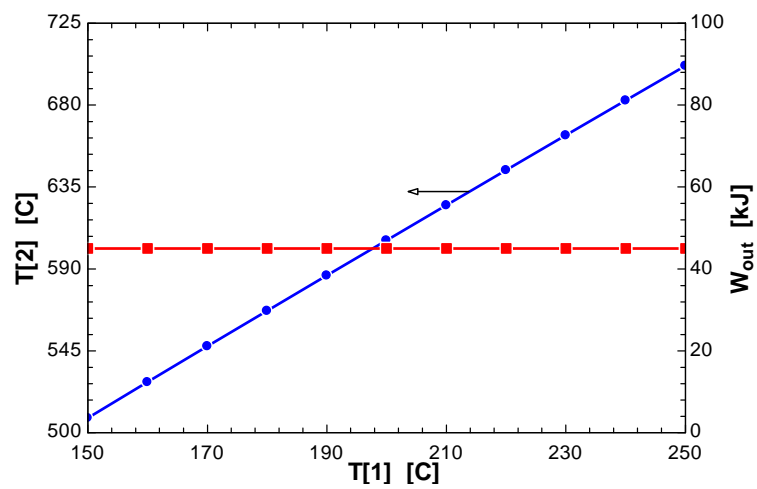

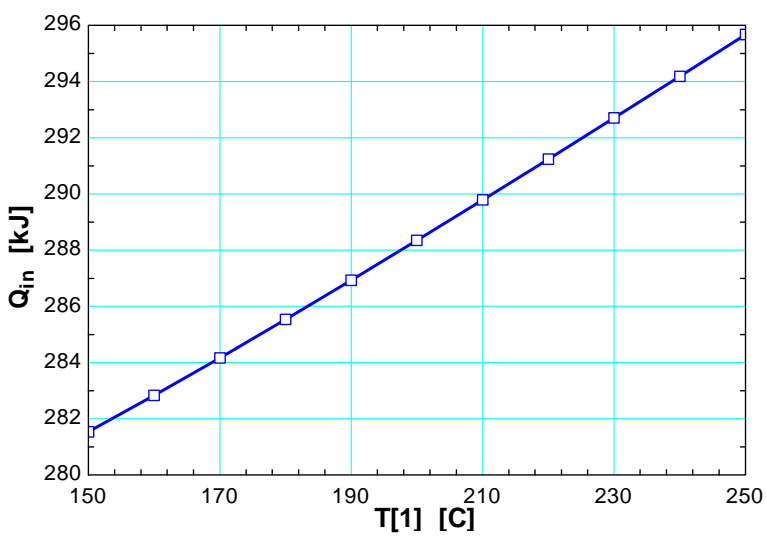

T_1 [C]	Q_{in} [kJ]	T_2 [C]	W_{out} [kJ]
150	281.5	508.2	45
160	282.8	527.9	45
170	284.2	547.5	45
180	285.5	567	45
190	286.9	586.4	45
200	288.3	605.8	45
210	289.8	625	45
220	291.2	644.3	45
230	292.7	663.4	45
240	294.2	682.6	45
250	295.7	701.7	45

PROPRIETARY MATERIAL. © 2011 The McGraw-Hill Companies, Inc. Limited distribution permitted only to teachers and educators for course preparation. If you are a student using this Manual, you are using it without permission.

www.20file.org

4-41 A room is heated by an electrical radiator containing heating oil. Heat is lost from the room. The time period during which the heater is on is to be determined.

Assumptions **1** Air is an ideal gas since it is at a high temperature and low pressure relative to its critical point values of -141°C and 3.77 MPa. **2** The kinetic and potential energy changes are negligible, $\Delta ke \cong \Delta pe \cong 0$. **3** Constant specific heats at room temperature can be used for air. This assumption results in negligible error in heating and air-conditioning applications. **4** The local atmospheric pressure is 100 kPa. **5** The room is air-tight so that no air leaks in and out during the process.

Properties The gas constant of air is R = 0.287 kPa.m^3/kg.K (Table A-1). Also, c_v= 0.718 kJ/kg.K for air at room temperature (Table A-2). Oil properties are given to be ρ = 950 kg/m^3 and c_p = 2.2 kJ/kg.°C.

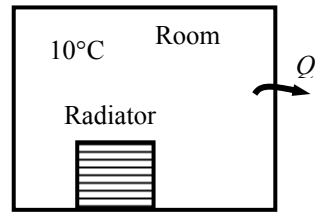

Analysis We take the air in the room and the oil in the radiator to be the system. This is a closed system since no mass crosses the system boundary. The energy balance for this stationary constant-volume closed system can be expressed as

$$\underbrace{E_{in} - E_{out}}_{\substack{\text{Net energy transfer}\\ \text{by heat, work, and mass}}} = \underbrace{\Delta E_{system}}_{\substack{\text{Change in internal, kinetic,}\\ \text{potential, etc. energies}}}$$

$$(\dot{W}_{in} - \dot{Q}_{out})\Delta t = \Delta U_{air} + \Delta U_{oil}$$

$$\cong [mc_v(T_2 - T_1)]_{air} + [mc_p(T_2 - T_1)]_{oil} \quad \text{(since KE = PE = 0)}$$

The mass of air and oil are

$$m_{air} = \frac{P\mathcal{V}_{air}}{RT_1} = \frac{(100\text{ kPa})(50\text{ m}^3)}{(0.287\text{kPa}\cdot\text{m}^3/\text{kg}\cdot\text{K})(10+273\text{ K})} = 62.32\text{ kg}$$

$$m_{oil} = \rho_{oil}\mathcal{V}_{oil} = (950\text{ kg/m}^3)(0.030\text{ m}^3) = 28.50\text{ kg}$$

Substituting,

$$(1.8 - 0.35\text{ kJ/s})\Delta t = (62.32\text{ kg})(0.718\text{ kJ/kg}\cdot°\text{C})(20-10)°\text{C} + (28.50\text{ kg})(2.2\text{ kJ/kg}\cdot°\text{C})(50-10)°\text{C}$$

$$\longrightarrow \Delta t = \mathbf{2038\ s = 34.0\ min}$$

Discussion In practice, the pressure in the room will remain constant during this process rather than the volume, and some air will leak out as the air expands. As a result, the air in the room will undergo a constant pressure expansion process. Therefore, it is more proper to be conservative and to using ΔH instead of use ΔU in heating and air-conditioning applications.

PROPRIETARY MATERIAL. © 2011 The McGraw-Hill Companies, Inc. Limited distribution permitted only to teachers and educators for course preparation. If you are a student using this Manual, you are using it without permission.

www.20file.org

4-42 A saturated water mixture contained in a spring-loaded piston-cylinder device is heated until the pressure and volume rise to specified values. The heat transfer and the work done are to be determined.

Assumptions **1** The cylinder is stationary and thus the kinetic and potential energy changes are zero. **2** There are no work interactions involved other than the boundary work. **3** The thermal energy stored in the cylinder itself is negligible. **4** The compression or expansion process is quasi-equilibrium.

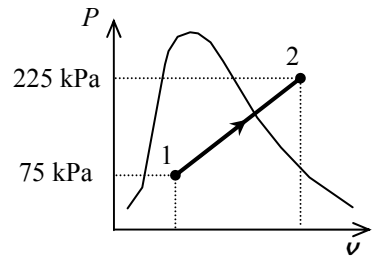

Analysis We take the contents of the cylinder as the system. This is a closed system since no mass enters or leaves. The energy balance for this stationary closed system can be expressed as

$$\underbrace{E_{\text{in}} - E_{\text{out}}}_{\substack{\text{Net energy transfer}\\ \text{by heat, work, and mass}}} = \underbrace{\Delta E_{\text{system}}}_{\substack{\text{Change in internal, kinetic,}\\ \text{potential, etc. energies}}}$$

$$Q_{\text{in}} - W_{b,\text{out}} = \Delta U = m(u_2 - u_1) \quad \text{(since KE = PE = 0)}$$

$$Q_{\text{in}} = W_{b,\text{out}} + m(u_2 - u_1)$$

The initial state is saturated mixture at 75 kPa. The specific volume and internal energy at this state are (Table A-5),

$$v_1 = v_f + x v_{fg} = 0.001037 + (0.08)(2.2172 - 0.001037) = 0.1783 \text{ m}^3/\text{kg}$$

$$u_1 = u_f + x u_{fg} = 384.36 + (0.08)(2111.8) = 553.30 \text{ kJ/kg}$$

The mass of water is

$$m = \frac{V_1}{v_1} = \frac{2 \text{ m}^3}{0.1783 \text{ m}^3/\text{kg}} = 11.22 \text{ kg}$$

The final specific volume is

$$v_2 = \frac{V_2}{m} = \frac{5 \text{ m}^3}{11.22 \text{ kg}} = 0.4458 \text{ m}^3/\text{kg}$$

The final state is now fixed. The internal energy at this specific volume and 225 kPa pressure is (Table A-6)

$$u_2 = 1650.4 \text{ kJ/kg}$$

Since this is a linear process, the work done is equal to the area under the process line 1-2:

$$W_{b,\text{out}} = \text{Area} = \frac{P_1 + P_2}{2}(V_2 - V_1) = \frac{(75 + 225)\text{kPa}}{2}(5 - 2)\text{m}^3\left(\frac{1 \text{ kJ}}{1 \text{ kPa} \cdot \text{m}^3}\right) = \mathbf{450\ kJ}$$

Substituting into energy balance equation gives

$$Q_{\text{in}} = W_{b,\text{out}} + m(u_2 - u_1) = 450 \text{ kJ} + (11.22 \text{ kg})(1650.4 - 553.30) \text{ kJ/kg} = \mathbf{12{,}750\ kJ}$$

PROPRIETARY MATERIAL. © 2011 The McGraw-Hill Companies, Inc. Limited distribution permitted only to teachers and educators for course preparation. If you are a student using this Manual, you are using it without permission.

www.20file.org

4-43 R-134a contained in a spring-loaded piston-cylinder device is cooled until the temperature and volume drop to specified values. The heat transfer and the work done are to be determined.

Assumptions **1** The cylinder is stationary and thus the kinetic and potential energy changes are zero. **2** There are no work interactions involved other than the boundary work. **3** The thermal energy stored in the cylinder itself is negligible. **4** The compression or expansion process is quasi-equilibrium.

Analysis We take the contents of the cylinder as the system. This is a closed system since no mass enters or leaves. The energy balance for this stationary closed system can be expressed as

$$\underbrace{E_{\text{in}} - E_{\text{out}}}_{\substack{\text{Net energy transfer}\\ \text{by heat, work, and mass}}} = \underbrace{\Delta E_{\text{system}}}_{\substack{\text{Change in internal, kinetic,}\\ \text{potential, etc. energies}}}$$

$$W_{b,\text{in}} - Q_{\text{out}} = \Delta U = m(u_2 - u_1) \quad \text{(since KE = PE = 0)}$$

$$Q_{\text{out}} = W_{b,\text{in}} - m(u_2 - u_1)$$

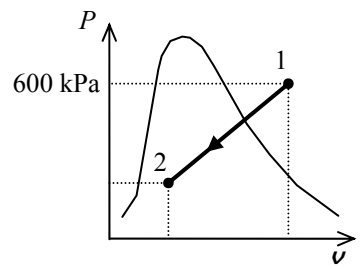

The initial state properties are (Table A-13)

$$\left.\begin{aligned} P_1 &= 600 \text{ kPa} \\ T_1 &= 15°\text{C} \end{aligned}\right\} \begin{aligned} v_1 &= 0.055522 \text{ m}^3/\text{kg} \\ u_1 &= 357.96 \text{ kJ/kg} \end{aligned}$$

The mass of refrigerant is

$$m = \frac{V_1}{v_1} = \frac{0.3 \text{ m}^3}{0.055522 \text{ m}^3/\text{kg}} = 5.4033 \text{ kg}$$

The final specific volume is

$$v_2 = \frac{V_2}{m} = \frac{0.1 \text{ m}^3}{5.4033 \text{ kg}} = 0.018507 \text{ m}^3/\text{kg}$$

The final state at this specific volume and at -30°C is a saturated mixture. The properties at this state are (Table A-11)

$$x_2 = \frac{v_2 - v_f}{v_g - v_f} = \frac{0.018507 - 0.0007203}{0.22580 - 0.0007203} = 0.079024$$

$$u_2 = u_f + x_2 u_{fg} = 12.59 + (0.079024)(200.52) = 28.44 \text{ kJ/kg}$$

$$P_2 = 84.43 \text{ kPa}$$

Since this is a linear process, the work done is equal to the area under the process line 1-2:

$$W_{b,\text{in}} = \text{Area} = \frac{P_1 + P_2}{2}(V_1 - V_2) = \frac{(600 + 84.43)\text{kPa}}{2}(0.3 - 0.1)\text{m}^3\left(\frac{1 \text{ kJ}}{1 \text{ kPa} \cdot \text{m}^3}\right) = \mathbf{68.44\ kJ}$$

Substituting into energy balance equation gives

$$Q_{\text{out}} = W_{b,\text{in}} - m(u_2 - u_1) = 68.44 \text{ kJ} - (5.4033 \text{ kg})(28.44 - 357.96) \text{ kJ/kg} = \mathbf{1849\ kJ}$$

PROPRIETARY MATERIAL. © 2011 The McGraw-Hill Companies, Inc. Limited distribution permitted only to teachers and educators for course preparation. If you are a student using this Manual, you are using it without permission.

www.20file.org

4-44E Saturated R-134a vapor is condensed at constant pressure to a saturated liquid in a piston-cylinder device. The heat transfer and the work done are to be determined.

Assumptions **1** The cylinder is stationary and thus the kinetic and potential energy changes are zero. **2** There are no work interactions involved other than the boundary work. **3** The thermal energy stored in the cylinder itself is negligible. **4** The compression or expansion process is quasi-equilibrium.

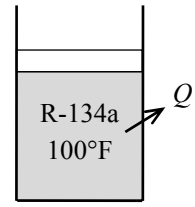

Analysis We take the contents of the cylinder as the system. This is a closed system since no mass enters or leaves. The energy balance for this stationary closed system can be expressed as

$$\underbrace{E_{\text{in}} - E_{\text{out}}}_{\substack{\text{Net energy transfer}\\ \text{by heat, work, and mass}}} = \underbrace{\Delta E_{\text{system}}}_{\substack{\text{Change in internal, kinetic,}\\ \text{potential, etc. energies}}}$$

$$W_{b,\text{in}} - Q_{\text{out}} = \Delta U = m(u_2 - u_1) \quad (\text{since KE} = \text{PE} = 0)$$

$$Q_{\text{out}} = W_{b,\text{in}} - m(u_2 - u_1)$$

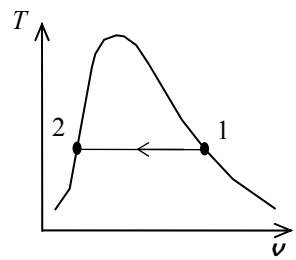

The properties at the initial and final states are (Table A-11E)

$$\left.\begin{array}{l} T_1 = 100°\text{F} \\ x_1 = 1 \end{array}\right\} \begin{array}{l} v_1 = v_g = 0.34045 \text{ ft}^3/\text{lbm} \\ u_1 = u_g = 107.45 \text{ Btu/lbm} \end{array}$$

$$\left.\begin{array}{l} T_2 = 100°\text{F} \\ x_2 = 0 \end{array}\right\} \begin{array}{l} v_2 = v_f = 0.01386 \text{ ft}^3/\text{lbm} \\ u_2 = u_f = 44.768 \text{ Btu/lbm} \end{array}$$

Also from Table A-11E,

$$P_1 = P_2 = 138.93 \text{ psia}$$
$$u_{fg} = 62.683 \text{ Btu/lbm}$$
$$h_{fg} = 71.080 \text{ Btu/lbm}$$

The work done during this process is

$$w_{b,\text{out}} = \int_1^2 P\,dv = P(v_2 - v_1) = (138.93\text{psia})(0.01386 - 0.34045)\text{ft}^3/\text{lbm}\left(\frac{1\text{ Btu}}{5.404\text{ psia}\cdot\text{ft}^3}\right) = -8.396\text{ Btu/lbm}$$

That is,

$$w_{b,\text{in}} = \mathbf{8.396\ Btu/lbm}$$

Substituting into energy balance equation gives

$$q_{\text{out}} = w_{b,\text{in}} - (u_2 - u_1) = w_{b,\text{in}} + u_{fg} = 8.396 + 62.683 = \mathbf{71.080\ Btu/lbm}$$

Discussion The heat transfer may also be determined from

$$-q_{\text{out}} = h_2 - h_1$$
$$q_{\text{out}} = h_{fg} = 71.080 \text{ Btu/lbm}$$

since $\Delta U + W_b = \Delta H$ during a constant pressure quasi-equilibrium process.

PROPRIETARY MATERIAL. © 2011 The McGraw-Hill Companies, Inc. Limited distribution permitted only to teachers and educators for course preparation. If you are a student using this Manual, you are using it without permission.

www.20file.org

4-45 Saturated R-134a liquid is contained in an insulated piston-cylinder device. Electrical work is supplied to R-134a. The time required for the refrigerant to turn into saturated vapor and the final temperature are to be determined.

Assumptions **1** The cylinder is stationary and thus the kinetic and potential energy changes are zero. **2** There are no work interactions involved other than the boundary work. **3** The thermal energy stored in the cylinder itself is negligible. **4** The compression or expansion process is quasi-equilibrium.

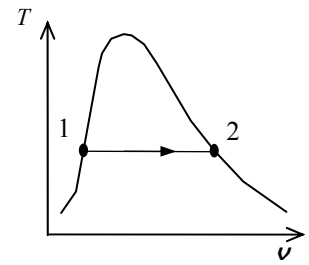

Analysis We take the contents of the cylinder as the system. This is a closed system since no mass enters or leaves. The energy balance for this stationary closed system can be expressed as

$$\underbrace{E_{\text{in}} - E_{\text{out}}}_{\substack{\text{Net energy transfer}\\ \text{by heat, work, and mass}}} = \underbrace{\Delta E_{\text{system}}}_{\substack{\text{Change in internal, kinetic,}\\ \text{potential, etc. energies}}}$$

$$W_{e,\text{in}} - W_{b,\text{out}} = \Delta U = m(u_2 - u_1) \quad \text{(since KE = PE = 0)}$$

$$W_{e,\text{in}} = W_{b,\text{out}} + m(u_2 - u_1)$$

$$W_{e,\text{in}} = H_2 - H_1 = m(h_2 - h_1) = mh_{fg}$$

$$\dot{W}_{e,\text{in}}\Delta t = mh_{fg}$$

since $\Delta U + W_b = \Delta H$ during a constant pressure quasi-equilibrium process. The electrical power and the enthalpy of vaporization of R-134a are

$$\dot{W}_{e,\text{in}} = \mathbf{V}I = (10\text{ V})(2\text{ A}) = 20\text{ W}$$

$$h_{fg\,@-5°\text{C}} = 202.34\text{ kJ/kg} \quad \text{(Table A-11)}$$

Substituting,

$$(0.020\text{ kJ/s})\Delta t = (2\text{ kg})(202.34\text{ kJ/kg}) \longrightarrow \Delta t = 8093\text{ s} = \mathbf{2.25\ h}$$

The temperature remains constant during this phase change process:

$$T_2 = T_1 = \mathbf{-5°C}$$

PROPRIETARY MATERIAL. © 2011 The McGraw-Hill Companies, Inc. Limited distribution permitted only to teachers and educators for course preparation. If you are a student using this Manual, you are using it without permission.

www.20file.org

4-46

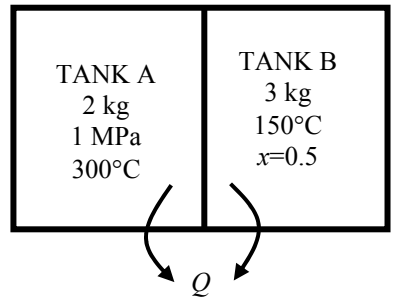

Two tanks initially separated by a partition contain steam at different states. Now the partition is removed and they are allowed to mix until equilibrium is established. The temperature and quality of the steam at the final state and the amount of heat lost from the tanks are to be determined.

Assumptions **1** The tank is stationary and thus the kinetic and potential energy changes are zero. **2** There are no work interactions.

Analysis (*a*) We take the contents of both tanks as the system. This is a closed system since no mass enters or leaves. Noting that the volume of the system is constant and thus there is no boundary work, the energy balance for this stationary closed system can be expressed as

$$\underbrace{E_{\text{in}} - E_{\text{out}}}_{\substack{\text{Net energy transfer}\\ \text{by heat, work, and mass}}} = \underbrace{\Delta E_{\text{system}}}_{\substack{\text{Change in internal, kinetic,}\\ \text{potential, etc. energies}}}$$

$$-Q_{\text{out}} = \Delta U_A + \Delta U_B = [m(u_2 - u_1)]_A + [m(u_2 - u_1)]_B \quad (\text{since } W = \text{KE} = \text{PE} = 0)$$

The properties of steam in both tanks at the initial state are (Tables A-4 through A-6)

$$\left.\begin{array}{l} P_{1,A} = 1000 \text{ kPa} \\ T_{1,A} = 300°\text{C} \end{array}\right\} \begin{array}{l} v_{1,A} = 0.25799 \text{ m}^3/\text{kg} \\ u_{1,A} = 2793.7 \text{ kJ/kg} \end{array}$$

$$\left.\begin{array}{l} T_{1,B} = 150°\text{C} \\ x_1 = 0.50 \end{array}\right\} \begin{array}{ll} v_f = 0.001091, & v_g = 0.39248 \text{ m}^3/\text{kg} \\ u_f = 631.66, & u_{fg} = 1927.4 \text{ kJ/kg} \end{array}$$

$$v_{1,B} = v_f + x_1 v_{fg} = 0.001091 + [0.50 \times (0.39248 - 0.001091)] = 0.19679 \text{ m}^3/\text{kg}$$

$$u_{1,B} = u_f + x_1 u_{fg} = 631.66 + (0.50 \times 1927.4) = 1595.4 \text{ kJ/kg}$$

The total volume and total mass of the system are

$$V = V_A + V_B = m_A v_{1,A} + m_B v_{1,B} = (2 \text{ kg})(0.25799 \text{ m}^3/\text{kg}) + (3 \text{ kg})(0.19679 \text{ m}^3/\text{kg}) = 1.106 \text{ m}^3$$

$$m = m_A + m_B = 3 + 2 = 5 \text{ kg}$$

Now, the specific volume at the final state may be determined

$$v_2 = \frac{V}{m} = \frac{1.106 \text{ m}^3}{5 \text{ kg}} = 0.22127 \text{ m}^3/\text{kg}$$

which fixes the final state and we can determine other properties

$$\left.\begin{array}{l} P_2 = 300 \text{ kPa} \\ v_2 = 0.22127 \text{ m}^3/\text{kg} \end{array}\right\} \begin{array}{l} T_2 = T_{\text{sat @ 300 kPa}} = \mathbf{133.5°C} \\ x_2 = \dfrac{v_2 - v_f}{v_g - v_f} = \dfrac{0.22127 - 0.001073}{0.60582 - 0.001073} = \mathbf{0.3641} \\ u_2 = u_f + x_2 u_{fg} = 561.11 + (0.3641 \times 1982.1) = 1282.8 \text{ kJ/kg} \end{array}$$

(*b*) Substituting,

$$\begin{aligned} -Q_{\text{out}} &= \Delta U_A + \Delta U_B = [m(u_2 - u_1)]_A + [m(u_2 - u_1)]_B \\ &= (2 \text{ kg})(1282.8 - 2793.7)\text{kJ/kg} + (3 \text{ kg})(1282.8 - 1595.4)\text{kJ/kg} = -3959 \text{ kJ} \end{aligned}$$

or

$$Q_{\text{out}} = \mathbf{3959 \text{ kJ}}$$

PROPRIETARY MATERIAL. © 2011 The McGraw-Hill Companies, Inc. Limited distribution permitted only to teachers and educators for course preparation. If you are a student using this Manual, you are using it without permission.

www.20file.org

Specific Heats, Δu and Δh of Ideal Gases

4-47C It can be either. The difference in temperature in both the K and °C scales is the same.

4-48C It can be used for any kind of process of an ideal gas.

4-49C It can be used for any kind of process of an ideal gas.

4-50C Very close, but no. Because the heat transfer during this process is $Q = mc_p\Delta T$, and c_p varies with temperature.

4-51C The energy required is $mc_p\Delta T$, which will be the same in both cases. This is because the c_p of an ideal gas does not vary with pressure.

4-52C The energy required is $mc_p\Delta T$, which will be the same in both cases. This is because the c_p of an ideal gas does not vary with volume.

4-53C Modeling both gases as ideal gases with constant specific heats, we have

$$\Delta u = c_v \Delta T$$
$$\Delta h = c_p \Delta T$$

Since both gases undergo the same temperature change, the gas with the greatest c_v will experience the largest change in internal energy. Similarly, the gas with the largest c_p will have the greatest enthalpy change. Inspection of Table A-2*a* indicates that air will experience the greatest change in both cases.

4-54 The desired result is obtained by multiplying the first relation by the molar mass M,

$$Mc_p = Mc_v + MR$$

or $$\bar{c}_p = \bar{c}_v + R_u$$

PROPRIETARY MATERIAL. © 2011 The McGraw-Hill Companies, Inc. Limited distribution permitted only to teachers and educators for course preparation. If you are a student using this Manual, you are using it without permission.

www.20file.org

4-55 The enthalpy change of oxygen is to be determined for two cases of specified temperature changes.

Assumptions At specified conditions, oxygen behaves as an ideal gas.

Properties The constant-pressure specific heat of oxygen at room temperature is c_p = 0.918 kJ/kg·K (Table A-2a).

Analysis Using the specific heat at constant pressure,

$$\Delta h = c_p \Delta T = (0.918\ \text{kJ/kg}\cdot\text{K})(200-150)\text{K} = \mathbf{45.9\ kJ/kg}$$

If we use the same room temperature specific heat value, the enthalpy change will be the same for the second case. However, if we consider the variation of specific heat with temperature and use the specific heat values from Table A-2b, we have c_p = 0.956 kJ/kg·K at 175°C (≅ 450 K) and c_p = 0.918 kJ/kg·K at 25°C (≅ 300 K). Then,

$$\Delta h_1 = c_p \Delta T_1 = (0.956\ \text{kJ/kg}\cdot\text{K})(200-150)\text{K} = \mathbf{47.8\ kJ/kg}$$

$$\Delta h_2 = c_p \Delta T_1 = (0.918\ \text{kJ/kg}\cdot\text{K})(50-0)\text{K} = \mathbf{45.9\ kJ/kg}$$

The two results differ from each other by about 4%. The pressure has no influence on the enthalpy of an ideal gas.

4-56E Air is compressed isothermally in a compressor. The change in the specific volume of air is to be determined.

Assumptions At specified conditions, air behaves as an ideal gas.

Properties The gas constant of air is R = 0.3704 psia·ft^3/lbm·R (Table A-1E).

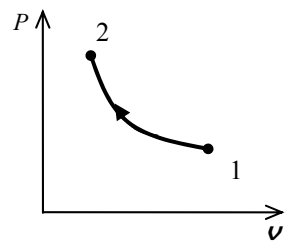

Analysis At the compressor inlet, the specific volume is

$$v_1 = \frac{RT}{P_1} = \frac{(0.3704\ \text{psia}\cdot\text{ft}^3/\text{lbm}\cdot\text{R})(70+460\ \text{R})}{20\ \text{psia}} = 9.816\ \text{ft}^3/\text{lbm}$$

Similarly, at the compressor exit,

$$v_2 = \frac{RT}{P_2} = \frac{(0.3704\ \text{psia}\cdot\text{ft}^3/\text{lbm}\cdot\text{R})(70+460\ \text{R})}{150\ \text{psia}} = 1.309\ \text{ft}^3/\text{lbm}$$

The change in the specific volume caused by the compressor is

$$\Delta v = v_2 - v_1 = 1.309 - 9.816 = \mathbf{-8.51\ ft^3/lbm}$$

4-57 The total internal energy changes for neon and argon are to be determined for a given temperature change.

Assumptions At specified conditions, neon and argon behave as an ideal gas.

Properties The constant-volume specific heats of neon and argon are 0.6179 kJ/kg·K and 0.3122 kJ/kg·K, respectively (Table A-2*a*).

Analysis The total internal energy changes are

$$\Delta U_{\text{neon}} = mc_v \Delta T = (2\ \text{kg})(0.6179\ \text{kJ/kg}\cdot\text{K})(180-20)\text{K} = \mathbf{197.7\ kJ}$$

$$\Delta U_{\text{argon}} = mc_v \Delta T = (2\ \text{kg})(0.3122\ \text{kJ/kg}\cdot\text{K})(180-20)\text{K} = \mathbf{99.9\ kJ}$$

PROPRIETARY MATERIAL. © 2011 The McGraw-Hill Companies, Inc. Limited distribution permitted only to teachers and educators for course preparation. If you are a student using this Manual, you are using it without permission.

www.20file.org

4-58 The enthalpy changes for neon and argon are to be determined for a given temperature change.

Assumptions At specified conditions, neon and argon behave as an ideal gas.

Properties The constant-pressure specific heats of argon and neon are 0.5203 kJ/kg·K and 1.0299 kJ/kg·K, respectively (Table A-2*a*).

Analysis The enthalpy changes are

$$\Delta h_{\text{argon}} = c_p \Delta T = (0.5203 \text{ kJ/kg}\cdot\text{K})(25-100)\text{K} = \mathbf{-39.0\ kJ/kg}$$
$$\Delta h_{\text{neon}} = c_p \Delta T = (1.0299 \text{ kJ/kg}\cdot\text{K})(25-100)\text{K} = \mathbf{-77.2\ kJ/kg}$$

4-59E The enthalpy change of oxygen gas during a heating process is to be determined using an empirical specific heat relation, constant specific heat at average temperature, and constant specific heat at room temperature.

Analysis (*a*) Using the empirical relation for $\bar{c}_p(T)$ from Table A-2Ec,

$$\bar{c}_p = a + bT + cT^2 + dT^3$$

where a = 6.085, b = 0.2017×10^{-2}, c = -0.05275×10^{-5}, and d = 0.05372×10^{-9}. Then,

$$\begin{aligned}
\Delta\bar{h} &= \int_1^2 \bar{c}_p(T)dT = \int_1^2 \left[a + bT + cT^2 + dT^3\right]dT \\
&= a(T_2 - T_1) + \tfrac{1}{2}b(T_2^2 + T_1^2) + \tfrac{1}{3}c(T_2^3 - T_1^3) + \tfrac{1}{4}d(T_2^4 - T_1^4) \\
&= 6.085(1500-800) + \tfrac{1}{2}(0.2017\times10^{-2})(1500^2 - 800^2) \\
&\quad - \tfrac{1}{3}(0.05275\times10^{-5})(1500^3 - 800^3) + \tfrac{1}{4}(0.05372\times10^{-9})(1500^4 - 800^4) \\
&= 5442.3 \text{ Btu/lbmol}
\end{aligned}$$

$$\Delta h = \frac{\Delta\bar{h}}{M} = \frac{5442.3 \text{ Btu/lbmol}}{31.999 \text{ lbm/lbmol}} = \mathbf{170\ Btu/lbm}$$

(*b*) Using the constant c_p value from Table A-2Eb at the average temperature of 1150 R,

$$c_{p,\text{avg}} = c_{p@1150\text{ R}} = 0.242 \text{ Btu/lbm}\cdot\text{R}$$
$$\Delta h = c_{p,\text{avg}}(T_2 - T_1) = (0.242 \text{ Btu/lbm}\cdot\text{R})(1500-800)\text{ R} = \mathbf{169\ \ Btu/lbm}$$

(*c*) Using the constant c_p value from Table A-2Ea at room temperature,

$$c_{p,\text{avg}} = c_{p@537\text{ R}} = 0.219 \text{ Btu/lbm}\cdot\text{R}$$
$$\Delta h = c_{p,\text{avg}}(T_2 - T_1) = (0.219 \text{ Btu/lbm}\cdot\text{R})(1500-800)\text{R} = \mathbf{153\ Btu/lbm}$$

PROPRIETARY MATERIAL. © 2011 The McGraw-Hill Companies, Inc. Limited distribution permitted only to teachers and educators for course preparation. If you are a student using this Manual, you are using it without permission.

www.20file.org

4-60 The internal energy change of hydrogen gas during a heating process is to be determined using an empirical specific heat relation, constant specific heat at average temperature, and constant specific heat at room temperature.

Analysis (*a*) Using the empirical relation for $\bar{c}_p(T)$ from Table A-2c and relating it to $\bar{c}_v(T)$,

$$\bar{c}_v(T) = \bar{c}_p - R_u = (a - R_u) + bT + cT^2 + dT^3$$

where a = 29.11, b = -0.1916×10^{-2}, c = 0.4003×10^{-5}, and d = -0.8704×10^{-9}. Then,

$$\begin{aligned}
\Delta\bar{u} &= \int_1^2 \bar{c}_v(T)dT = \int_1^2 \left[(a - R_u) + bT + cT^2 + dT^3\right]dT \\
&= (a - R_u)(T_2 - T_1) + \tfrac{1}{2}b(T_2^2 + T_1^2) + \tfrac{1}{3}c(T_2^3 - T_1^3) + \tfrac{1}{4}d(T_2^4 - T_1^4) \\
&= (29.11 - 8.314)(800 - 200) - \tfrac{1}{2}(0.1961\times10^{-2})(800^2 - 200^2) \\
&\quad + \tfrac{1}{3}(0.4003\times10^{-5})(800^3 - 200^3) - \tfrac{1}{4}(0.8704\times10^{-9})(800^4 - 200^4) \\
&= 12{,}487 \text{ kJ/kmol} \\
\Delta u &= \frac{\Delta\bar{u}}{M} = \frac{12{,}487 \text{ kJ/kmol}}{2.016 \text{ kg/kmol}} = \mathbf{6194\ kJ/kg}
\end{aligned}$$

(*b*) Using a constant c_p value from Table A-2b at the average temperature of 500 K,

$$\begin{aligned}
c_{v,\text{avg}} &= c_{v@500\text{ K}} = 10.389 \text{ kJ/kg}\cdot\text{K} \\
\Delta u &= c_{v,\text{avg}}(T_2 - T_1) = (10.389 \text{ kJ/kg}\cdot\text{K})(800 - 200)\text{K} = \mathbf{6233\ kJ/kg}
\end{aligned}$$

(*c*) Using a constant c_p value from Table A-2a at room temperature,

$$\begin{aligned}
c_{v,\text{avg}} &= c_{v@300\text{ K}} = 10.183 \text{ kJ/kg}\cdot\text{K} \\
\Delta u &= c_{v,\text{avg}}(T_2 - T_1) = (10.183 \text{ kJ/kg}\cdot\text{K})(800 - 200)\text{K} = \mathbf{6110\ kJ/kg}
\end{aligned}$$

PROPRIETARY MATERIAL. © 2011 The McGraw-Hill Companies, Inc. Limited distribution permitted only to teachers and educators for course preparation. If you are a student using this Manual, you are using it without permission.

www.20file.org

4-

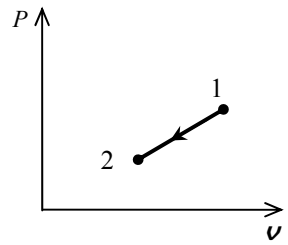

61E A spring-loaded piston-cylinder device is filled with air. The air is now cooled until its volume decreases by 50%. The changes in the internal energy and enthalpy of the air are to be determined.

Assumptions At specified conditions, air behaves as an ideal gas.

Properties The gas constant of air is R = 0.3704 psia·ft^3/lbm·R (Table A-1E). The specific heats of air at room temperature are c_v = 0.171 Btu/lbm·R and c_p = 0.240 Btu/lbm·R (Table A-2Ea).

Analysis The mass of the air in this system is

$$m = \frac{P_1 V_1}{RT_1} = \frac{(250\text{ psia})(1\text{ ft}^3)}{(0.3704\text{ psia}\cdot\text{ft}^3/\text{lbm}\cdot\text{R})(460+460\text{ R})} = 0.7336\text{ lbm}$$

The final specific volume is then

$$v_2 = \frac{V_2}{m} = \frac{0.5(1\text{ ft}^3)}{0.7336\text{ lbm}} = 0.6816\text{ ft}^3/\text{lbm}$$

As the volume of the air decreased, the length of the spring will increase by

$$\Delta x = \frac{\Delta V}{A_p} = \frac{\Delta V}{\pi D^2/4} = \frac{4(0.5\text{ ft}^3)}{\pi(10/12\text{ ft})^2} = 0.9167\text{ ft} = 11.00\text{ in}$$

The final pressure is then

$$P_2 = P_1 - \Delta P = P_1 - \frac{\Delta F}{A_p} = P_1 - \frac{k\Delta x}{A_p} = P_1 - \frac{k\Delta x}{\pi D^2/4}$$
$$= 250\text{ psia} - \frac{4(5\text{ lbf/in})(11.00\text{ in})}{\pi(10\text{ in})^2} = 249.3\text{ lbf/in}^2$$
$$= 249.3\text{ psia}$$

Employing the ideal gas equation of state, the final temperature will be

$$T_2 = \frac{P_2 V_2}{mR} = \frac{(249.3\text{ psia})(0.5\text{ ft}^3)}{(0.7336\text{ lbm})(0.3704\text{ psia}\cdot\text{ft}^3/\text{lbm}\cdot\text{R})} = 458.7\text{ R}$$

Using the specific heats,

$$\Delta u = c_v \Delta T = (0.171\text{ Btu/lbm}\cdot\text{R})(458.7-920)\text{R} = \mathbf{-78.9\ Btu/lbm}$$
$$\Delta h = c_p \Delta T = (0.240\text{ Btu/lbm}\cdot\text{R})(458.7-920)\text{R} = \mathbf{-110.7\ Btu/lbm}$$

PROPRIETARY MATERIAL. © 2011 The McGraw-Hill Companies, Inc. Limited distribution permitted only to teachers and educators for course preparation. If you are a student using this Manual, you are using it without permission.

www.20file.org

Closed System Energy Analysis: Ideal Gases

4-62C No, it isn't. This is because the first law relation $Q - W = \Delta U$ reduces to $W = 0$ in this case since the system is adiabatic ($Q = 0$) and $\Delta U = 0$ for the isothermal processes of ideal gases. Therefore, this adiabatic system cannot receive any net work at constant temperature.

4-63

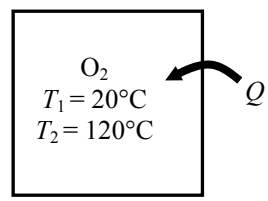

Oxygen is heated to experience a specified temperature change. The heat transfer is to be determined for two cases.

Assumptions **1** Oxygen is an ideal gas since it is at a high temperature and low pressure relative to its critical point values of 154.8 K and 5.08 MPa. **2** The kinetic and potential energy changes are negligible, $\Delta ke \cong \Delta pe \cong 0$. **3** Constant specific heats can be used for oxygen.

Properties The specific heats of oxygen at the average temperature of (20+120)/2=70°C=343 K are $c_p = 0.927$ kJ/kg·K and $c_v = 0.667$ kJ/kg·K (Table A-2*b*).

Analysis We take the oxygen as the system. This is a *closed system* since no mass crosses the boundaries of the system. The energy balance for a constant-volume process can be expressed as

$$\underbrace{E_{in} - E_{out}}_{\substack{\text{Net energy transfer}\\ \text{by heat, work, and mass}}} = \underbrace{\Delta E_{system}}_{\substack{\text{Change in internal, kinetic,}\\ \text{potential, etc. energies}}}$$

$$Q_{in} = \Delta U = mc_v(T_2 - T_1)$$

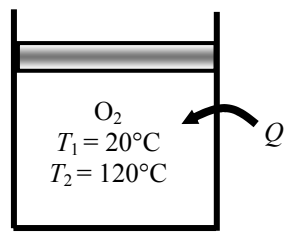

The energy balance during a constant-pressure process (such as in a piston-cylinder device) can be expressed as

$$\underbrace{E_{in} - E_{out}}_{\substack{\text{Net energy transfer}\\ \text{by heat, work, and mass}}} = \underbrace{\Delta E_{system}}_{\substack{\text{Change in internal, kinetic,}\\ \text{potential, etc. energies}}}$$

$$Q_{in} - W_{b,out} = \Delta U$$

$$Q_{in} = W_{b,out} + \Delta U$$

$$Q_{in} = \Delta H = mc_p(T_2 - T_1)$$

since $\Delta U + W_b = \Delta H$ during a constant pressure quasi-equilibrium process. Substituting for both cases,

$$Q_{in,\,v=const} = mc_v(T_2 - T_1) = (1\text{ kg})(0.667\text{ kJ/kg}\cdot\text{K})(120 - 20)\text{K} = \mathbf{66.7\ kJ}$$

$$Q_{in,\,P=const} = mc_p(T_2 - T_1) = (1\text{ kg})(0.927\text{ kJ/kg}\cdot\text{K})(120 - 20)\text{K} = \mathbf{92.7\ kJ}$$

PROPRIETARY MATERIAL. © 2011 The McGraw-Hill Companies, Inc. Limited distribution permitted only to teachers and educators for course preparation. If you are a student using this Manual, you are using it without permission.

www.20file.org

4-

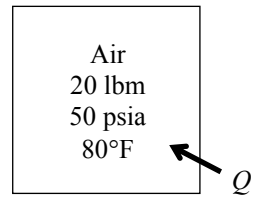

64E The air in a rigid tank is heated until its pressure doubles. The volume of the tank and the amount of heat transfer are to be determined.

Assumptions **1** Air is an ideal gas since it is at a high temperature and low pressure relative to its critical point values of -221°F and 547 psia. **2** The kinetic and potential energy changes are negligible, $\Delta pe \cong \Delta ke \cong 0$. **3** Constant specific heats at room temperature can be used for air. This assumption results in negligible error in heating and air-conditioning applications.

Properties The gas constant of air is R = 0.3704 psia.ft^3/lbm.R (Table A-1E).

Analysis (*a*) The volume of the tank can be determined from the ideal gas relation,

$$V = \frac{mRT_1}{P_1} = \frac{(20\text{ lbm})(0.3704\text{ psia}\cdot\text{ft}^3/\text{lbm}\cdot\text{R})(540\text{ R})}{50\text{ psia}} = \mathbf{80.0\ \ ft^3}$$

(b) We take the air in the tank as our system. The energy balance for this stationary closed system can be expressed as

$$\underbrace{E_{\text{in}} - E_{\text{out}}}_{\substack{\text{Net energy transfer}\\ \text{by heat, work, and mass}}} = \underbrace{\Delta E_{\text{system}}}_{\substack{\text{Change in internal, kinetic,}\\ \text{potential, etc. energies}}}$$

$$Q_{\text{in}} = \Delta U$$

$$Q_{\text{in}} = m(u_2 - u_1) \cong mc_v(T_2 - T_1)$$

The final temperature of air is

$$\frac{P_1V}{T_1} = \frac{P_2V}{T_2} \longrightarrow T_2 = \frac{P_2}{P_1}T_1 = 2\times(540\text{ R}) = 1080\text{ R}$$

The internal energies are (Table A-17E)

$$u_1 = u_{@\,540\text{ R}} = 92.04\text{ Btu / lbm}$$

$$u_2 = u_{@\,1080\text{ R}} = 186.93\text{ Btu / lbm}$$

Substituting,

Q_{in} = (20 lbm)(186.93 - 92.04)Btu/lbm = **1898 Btu**

Alternative solutions The specific heat of air at the average temperature of T_{avg} = (540+1080)/2= 810 R = 350°F is, from Table A-2Eb, $c_{v,\text{avg}}$ = 0.175 Btu/lbm.R. Substituting,

Q_{in} = (20 lbm)(0.175 Btu/lbm.R)(1080 - 540) R = **1890 Btu**

Discussion Both approaches resulted in almost the same solution in this case.

PROPRIETARY MATERIAL. © 2011 The McGraw-Hill Companies, Inc. Limited distribution permitted only to teachers and educators for course preparation. If you are a student using this Manual, you are using it without permission.

www.20file.org

4-

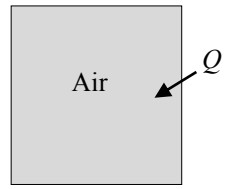

65E Heat is transferred to air contained in a rifid container. The internal energy change is to be determined.

Assumptions **1** Air is an ideal gas since it is probably at a high temperature and low pressure relative to its critical point values of 238.5 R and 547 psia. **2** The kinetic and potential energy changes are negligible, $\Delta ke \cong \Delta pe \cong 0$. **3** Constant specific heats at room temperature can be used for air.

Analysis We take air as the system. This is a *closed system* since no mass crosses the boundaries of the system. The energy balance for this system can be expressed as

$$\underbrace{E_{in} - E_{out}}_{\substack{\text{Net energy transfer}\\ \text{by heat, work, and mass}}} = \underbrace{\Delta E_{system}}_{\substack{\text{Change in internal, kinetic,}\\ \text{potential, etc. energies}}}$$

$$q_{in} = \Delta u \quad (\text{since KE} = \text{PE} = 0)$$

Substituting,

$$\Delta u = q_{in} = \mathbf{50\ Btu/lbm}$$

4-

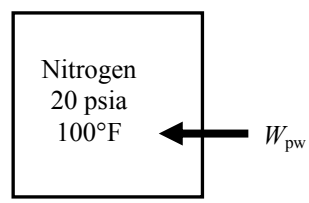

66E Paddle Wheel work is applied to nitrogen in a rigid container. The final temperature is to be determined.

Assumptions **1** Nitrogen is an ideal gas since it is at a high temperature and low pressure relative to its critical point values of 126.2 K (227.1 R) and 3.39 MPa (492 psia). **2** The kinetic and potential energy changes are negligible, $\Delta ke \cong \Delta pe \cong 0$. **3** Constant specific heats at room temperature can be used for nitrogen.

Properties For nitrogen, c_v = 0.177 Btu/lbm·R at room temperature and $R = 0.3830\ \text{psia}\cdot\text{ft}^3/\text{lbm}\cdot\text{R}$ (Table A-1E and A-2E*a*).

Analysis We take the nitrogen as the system. This is a *closed system* since no mass crosses the boundaries of the system. The energy balance for this system can be expressed as

$$\underbrace{E_{in} - E_{out}}_{\substack{\text{Net energy transfer}\\ \text{by heat, work, and mass}}} = \underbrace{\Delta E_{system}}_{\substack{\text{Change in internal, kinetic,}\\ \text{potential, etc. energies}}}$$

$$W_{pw,in} = \Delta U = mc_v(T_2 - T_1) \quad (\text{since KE} = \text{PE} = 0)$$

The mass of nitrogen is

$$m = \frac{P_1 V}{RT_1} = \frac{(20\ \text{psia})(1\ \text{ft}^3)}{(0.3830\ \text{psia}\cdot\text{ft}^3/\text{lbm}\cdot\text{R})(560\ \text{R})} = 0.09325\ \text{lbm}$$

Substituting,

$$W_{pw,in} = mc_v(T_2 - T_1)$$

$$(5000\ \text{lbf}\cdot\text{ft})\frac{1\ \text{Btu}}{778.17\ \text{lbf}\cdot\text{ft}} = (0.09325\ \text{lbm})(0.177\ \text{Btu/lbm}\cdot\text{R})(T_2 - 560)\text{R}$$

$$T_2 = \mathbf{949\ R = 489°F}$$

PROPRIETARY MATERIAL. © 2011 The McGraw-Hill Companies, Inc. Limited distribution permitted only to teachers and educators for course preparation. If you are a student using this Manual, you are using it without permission.

www.20file.org

4-67

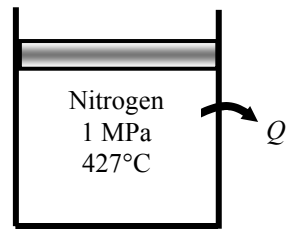

Nitrogen in a piston-cylinder device undergoes an isobaric process. The final pressure and the heat transfer are to be determined.

Assumptions **1** Nitrogen is an ideal gas since it is at a high temperature and low pressure relative to its critical point values of 126.2 K (227.1 R) and 3.39 MPa (492 psia). **2** The kinetic and potential energy changes are negligible, $\Delta ke \cong \Delta pe \cong 0$. **3** Constant specific heats at room temperature can be used for nitrogen.

Properties For nitrogen, c_p = 1.039 kJ/kg·K at room temperature (Table A-2*a*).

Analysis Since this is an isobaric pressure, the pressure remains constant during the process and thus,

$$P_2 = P_1 = \mathbf{1\,MPa}$$

We take the nitrogen as the system. This is a *closed system* since no mass crosses the boundaries of the system. The energy balance for this system can be expressed as

$$\underbrace{E_{\text{in}} - E_{\text{out}}}_{\substack{\text{Net energy transfer}\\ \text{by heat, work, and mass}}} = \underbrace{\Delta E_{\text{system}}}_{\substack{\text{Change in internal, kinetic,}\\ \text{potential, etc. energies}}}$$

$$-q_{\text{out}} - w_{b,\text{out}} = \Delta u = (u_2 - u_1) \quad (\text{since KE} = \text{PE} = 0)$$

$$-q_{\text{out}} = w_{b,\text{out}} + (u_2 - u_1)$$

$$-q_{\text{out}} = h_2 - h_1$$

$$q_{\text{out}} = mc_p(T_1 - T_2)$$

since $\Delta u + w_b = \Delta h$ during a constant pressure (isobaric) quasi-equilibrium process. Substituting,

$$q_{\text{out}} = c_p(T_1 - T_2) = (1.039\ \text{kJ/kg}\cdot°\text{F})(427 - 27)°\text{F} = \mathbf{416\ kJ/kg}$$

PROPRIETARY MATERIAL. © 2011 The McGraw-Hill Companies, Inc. Limited distribution permitted only to teachers and educators for course preparation. If you are a student using this Manual, you are using it without permission.

www.20file.org

4-68

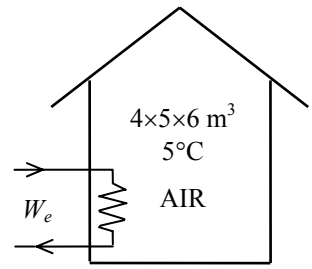

A resistance heater is to raise the air temperature in the room from 5 to 25°C within 11 min. The required power rating of the resistance heater is to be determined.

Assumptions **1** Air is an ideal gas since it is at a high temperature and low pressure relative to its critical point values of -141°C and 3.77 MPa. **2** The kinetic and potential energy changes are negligible, $\Delta ke \cong \Delta pe \cong 0$. **3** Constant specific heats at room temperature can be used for air. This assumption results in negligible error in heating and air-conditioning applications. **4** Heat losses from the room are negligible. **5** The room is air-tight so that no air leaks in and out during the process.

Properties The gas constant of air is R = 0.287 kPa.m^3/kg.K (Table A-1). Also, c_v= 0.718 kJ/kg.K for air at room temperature (Table A-2).

Analysis We take the air in the room to be the system. This is a closed system since no mass crosses the system boundary. The energy balance for this stationary constant-volume closed system can be expressed as

$$\underbrace{E_{\text{in}} - E_{\text{out}}}_{\substack{\text{Net energy transfer}\\ \text{by heat, work, and mass}}} = \underbrace{\Delta E_{\text{system}}}_{\substack{\text{Change in internal, kinetic,}\\ \text{potential, etc. energies}}}$$

$$W_{\text{e,in}} = \Delta U \cong mc_{v,\text{avg}}(T_2 - T_1) \ \ (\text{since } Q = \text{KE} = \text{PE} = 0)$$

or,

$$\dot{W}_{e,\text{in}}\Delta t = mc_{v,\text{avg}}(T_2 - T_1)$$

The mass of air is

$$V = 4 \times 5 \times 6 = 120 \text{ m}^3$$

$$m = \frac{P_1 V}{RT_1} = \frac{(100 \text{ kPa})(120 \text{ m}^3)}{(0.287 \text{ kPa} \cdot \text{m}^3/\text{kg} \cdot \text{K})(278 \text{ K})} = 150.6 \text{ kg}$$

Substituting, the power rating of the heater becomes

$$\dot{W}_{e,\text{in}} = \frac{(150.6 \text{ kg})(0.718 \text{ kJ/kg} \cdot °\text{C})(25-5)^\circ\text{C}}{11 \times 60 \text{ s}} = \mathbf{3.28\ kW}$$

Discussion In practice, the pressure in the room will remain constant during this process rather than the volume, and some air will leak out as the air expands. As a result, the air in the room will undergo a constant pressure expansion process. Therefore, it is more proper to be conservative and to use ΔH instead of using ΔU in heating and air-conditioning applications.

PROPRIETARY MATERIAL. © 2011 The McGraw-Hill Companies, Inc. Limited distribution permitted only to teachers and educators for course preparation. If you are a student using this Manual, you are using it without permission.

www.20file.org

4-69

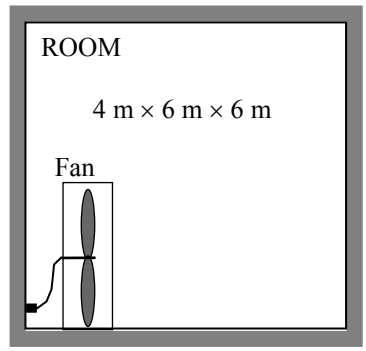

A student living in a room turns her 150-W fan on in the morning. The temperature in the room when she comes back 10 h later is to be determined.

Assumptions **1** Air is an ideal gas since it is at a high temperature and low pressure relative to its critical point values of -141°C and 3.77 MPa. **2** The kinetic and potential energy changes are negligible, $\Delta ke \cong \Delta pe \cong 0$. **3** Constant specific heats at room temperature can be used for air. This assumption results in negligible error in heating and air-conditioning applications. **4** All the doors and windows are tightly closed, and heat transfer through the walls and the windows is disregarded.

Properties The gas constant of air is R = 0.287 kPa.m^3/kg.K (Table A-1). Also, c_v= 0.718 kJ/kg.K for air at room temperature (Table A-2).

Analysis We take the room as the system. This is a *closed system* since the doors and the windows are said to be tightly closed, and thus no mass crosses the system boundary during the process. The energy balance for this system can be expressed as

$$\underbrace{E_{in} - E_{out}}_{\substack{\text{Net energy transfer}\\ \text{by heat, work, and mass}}} = \underbrace{\Delta E_{\text{system}}}_{\substack{\text{Change in internal, kinetic,}\\ \text{potential, etc. energies}}}$$

$$W_{e,in} = \Delta U$$

$$W_{e,in} = m(u_2 - u_1) \cong mc_v(T_2 - T_1)$$

The mass of air is

$$V = 4 \times 6 \times 6 = 144 \text{ m}^3$$

$$m = \frac{P_1 V}{RT_1} = \frac{(100 \text{ kPa})(144 \text{ m}^3)}{(0.287 \text{ kPa} \cdot \text{m}^3/\text{kg} \cdot \text{K})(288 \text{ K})} = 174.2 \text{ kg}$$

The electrical work done by the fan is

$$W_e = \dot{W}_e \Delta t = (0.15 \text{ kJ/s})(10 \times 3600 \text{ s}) = 5400 \text{ kJ}$$

Substituting and using the c_v value at room temperature,

$$5400 \text{ kJ} = (174.2 \text{ kg})(0.718 \text{ kJ/kg·°C})(T_2 - 15)\text{°C}$$

$$T_2 = \mathbf{58.2°C}$$

Discussion Note that a fan actually causes the internal temperature of a confined space to rise. In fact, a 100-W fan supplies a room with as much energy as a 100-W resistance heater.

PROPRIETARY MATERIAL. © 2011 The McGraw-Hill Companies, Inc. Limited distribution permitted only to teachers and educators for course preparation. If you are a student using this Manual, you are using it without permission.

www.20file.org

4-

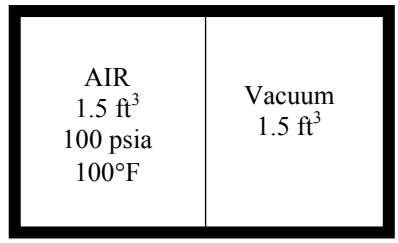

70E One part of an insulated rigid tank contains air while the other side is evacuated. The internal energy change of the air and the final air pressure are to be determined when the partition is removed.

Assumptions **1** Air is an ideal gas since it is at a high temperature and low pressure relative to its critical point values of –221.5°F and 547 psia. **2** The kinetic and potential energy changes are negligible, $\Delta ke \cong \Delta pe \cong 0$. **3** Constant specific heats at room temperature can be used for air. This assumption results in negligible error in heating and air-conditioning applications. **3** The tank is insulated and thus heat transfer is negligible.

Analysis We take the entire tank as the system. This is a *closed system* since no mass crosses the boundaries of the system. The energy balance for this system can be expressed as

$$\underbrace{E_{in} - E_{out}}_{\substack{\text{Net energy transfer}\\ \text{by heat, work, and mass}}} = \underbrace{\Delta E_{\text{system}}}_{\substack{\text{Change in internal, kinetic,}\\ \text{potential, etc. energies}}}$$

$$\mathbf{0} = \Delta U = mc_v(T_2 - T_1)$$

Since the internal energy does not change, the temperature of the air will also not change. Applying the ideal gas equation gives

$$P_1 V_1 = P_2 V_2 \longrightarrow P_2 = P_1 \frac{V_1}{V_2} = P_1 \frac{V_2/2}{V_2} = \frac{P_1}{2} = \frac{100\text{ psia}}{2} = \mathbf{50\ psia}$$

PROPRIETARY MATERIAL. © 2011 The McGraw-Hill Companies, Inc. Limited distribution permitted only to teachers and educators for course preparation. If you are a student using this Manual, you are using it without permission.

www.20file.org

4-71

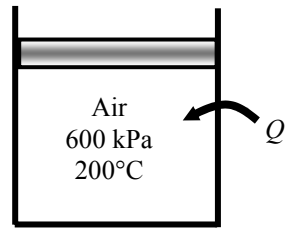

Air in a closed system undergoes an isothermal process. The initial volume, the work done, and the heat transfer are to be determined.

Assumptions **1** Air is an ideal gas since it is at a high temperature and low pressure relative to its critical point values of 132.5 K and 3.77 MPa. **2** The kinetic and potential energy changes are negligible, $\Delta ke \cong \Delta pe \cong 0$. **3** Constant specific heats can be used for air.

Properties The gas constant of air is $R = 0.287$ kJ/kg·K (Table A-1).

Analysis We take the air as the system. This is a *closed system* since no mass crosses the boundaries of the system. The energy balance for this system can be expressed as

$$\underbrace{E_{in} - E_{out}}_{\substack{\text{Net energy transfer}\\ \text{by heat, work, and mass}}} = \underbrace{\Delta E_{system}}_{\substack{\text{Change in internal, kinetic,}\\ \text{potential, etc. energies}}}$$

$$Q_{in} - W_{b,out} = \Delta U = mc_v(T_2 - T_1)$$

$$Q_{in} - W_{b,out} = 0 \quad (\text{since } T_1 = T_2)$$

$$Q_{in} = W_{b,out}$$

The initial volume is

$$V_1 = \frac{mRT_1}{P_1} = \frac{(2\text{ kg})(0.287\text{ kPa}\cdot\text{m}^3/\text{kg}\cdot\text{K})(473\text{ K})}{600\text{ kPa}} = \mathbf{0.4525\ m^3}$$

Using the boundary work relation for the isothermal process of an ideal gas gives

$$W_{b,out} = m\int_1^2 P\,dv = mRT\int_1^2 \frac{dv}{v} = mRT\ln\frac{v_2}{v_1} = mRT\ln\frac{P_1}{P_2}$$

$$= (2\text{ kg})(0.287\text{ kPa}\cdot\text{m}^3/\text{kg}\cdot\text{K})(473\text{ K})\ln\frac{600\text{ kPa}}{80\text{ kPa}} = \mathbf{547.1\ kJ}$$

From energy balance equation,

$$Q_{in} = W_{b,out} = \mathbf{547.1\ kJ}$$

PROPRIETARY MATERIAL. © 2011 The McGraw-Hill Companies, Inc. Limited distribution permitted only to teachers and educators for course preparation. If you are a student using this Manual, you are using it without permission.

www.20file.org

4-72

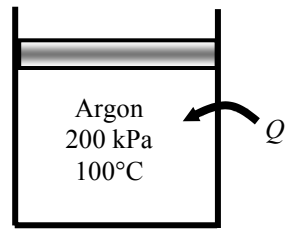

Argon in a piston-cylinder device undergoes an isothermal process. The mass of argon and the work done are to be determined.

Assumptions **1** Argon is an ideal gas since it is at a high temperature and low pressure relative to its critical point values of 151 K and 4.86 MPa. **2** The kinetic and potential energy changes are negligible, $\Delta ke \cong \Delta pe \cong 0$.

Properties The gas constant of argon is $R = 0.2081$ kJ/kg·K (Table A-1).

Analysis We take argon as the system. This is a *closed system* since no mass crosses the boundaries of the system. The energy balance for this system can be expressed as

$$\underbrace{E_{in} - E_{out}}_{\substack{\text{Net energy transfer}\\ \text{by heat, work, and mass}}} = \underbrace{\Delta E_{system}}_{\substack{\text{Change in internal, kinetic,}\\ \text{potential, etc. energies}}}$$

$$Q_{in} - W_{b,out} = \Delta U = mc_v(T_2 - T_1)$$

$$Q_{in} - W_{b,out} = 0 \quad (\text{since } T_1 = T_2)$$

$$Q_{in} = W_{b,out}$$

Thus,

$$W_{b,out} = Q_{in} = \mathbf{1500\ kJ}$$

Using the boundary work relation for the isothermal process of an ideal gas gives

$$W_{b,out} = m\int_1^2 P\,dv = mRT\int_1^2 \frac{dv}{v} = mRT\ln\frac{v_2}{v_1} = mRT\ln\frac{P_1}{P_2}$$

Solving for the mass of the system,

$$m = \frac{W_{b,out}}{RT\ln\frac{P_1}{P_2}} = \frac{1500\text{ kJ}}{(0.2081\text{ kPa}\cdot\text{m}^3/\text{kg}\cdot\text{K})(373\text{ K})\ln\frac{200\text{ kPa}}{50\text{ kPa}}} = \mathbf{13.94\ kg}$$

PROPRIETARY MATERIAL. © 2011 The McGraw-Hill Companies, Inc. Limited distribution permitted only to teachers and educators for course preparation. If you are a student using this Manual, you are using it without permission.

www.20file.org

4-73

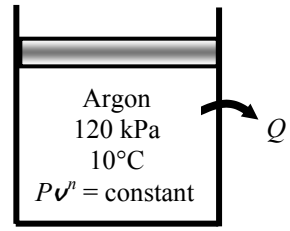

Argon is compressed in a polytropic process. The work done and the heat transfer are to be determined.

Assumptions **1** Argon is an ideal gas since it is at a high temperature and low pressure relative to its critical point values of 151 K and 4.86 MPa. **2** The kinetic and potential energy changes are negligible, $\Delta ke \cong \Delta pe \cong 0$.

Properties The properties of argon are $R = 0.2081$ kJ/kg·K and $c_v = 0.3122$ kJ/kg·K (Table A-2*a*).

Analysis We take argon as the system. This is a *closed system* since no mass crosses the boundaries of the system. The energy balance for this system can be expressed as

$$\underbrace{E_{in} - E_{out}}_{\substack{\text{Net energy transfer}\\ \text{by heat, work, and mass}}} = \underbrace{\Delta E_{system}}_{\substack{\text{Change in internal, kinetic,}\\ \text{potential, etc. energies}}}$$

$$Q_{in} - W_{b,out} = \Delta U = mc_v(T_2 - T_1)$$

Using the boundary work relation for the polytropic process of an ideal gas gives

$$w_{b,out} = \frac{RT_1}{1-n}\left[\left(\frac{P_2}{P_1}\right)^{(n-1)/n} - 1\right] = \frac{(0.2081\,\text{kJ/kg}\cdot\text{K})(283\,\text{K})}{1\text{-}1.2}\left[\left(\frac{800}{120}\right)^{0.2/1.2} - 1\right] = -109.5\,\text{kJ/kg}$$

Thus,

$$w_{b,in} = \mathbf{109.5\ kJ/kg}$$

The temperature at the final state is

$$T_2 = T_1\left(\frac{P_2}{P_1}\right)^{(n\text{-}1)/n} = (283\,\text{K})\left(\frac{800\,\text{kPa}}{120\,\text{kPa}}\right)^{0.2/1.2} = 388.2\,\text{K}$$

From the energy balance equation,

$$q_{in} = w_{b,out} + c_v(T_2 - T_1) = -109.5\,\text{kJ/kg} + (0.3122\,\text{kJ/kg}\cdot\text{K})(388.2 - 283)\text{K} = -76.6\,\text{kJ/kg}$$

Thus,

$$q_{out} = \mathbf{76.6\ kJ/kg}$$

PROPRIETARY MATERIAL. © 2011 The McGraw-Hill Companies, Inc. Limited distribution permitted only to teachers and educators for course preparation. If you are a student using this Manual, you are using it without permission.

www.20file.org

4-74

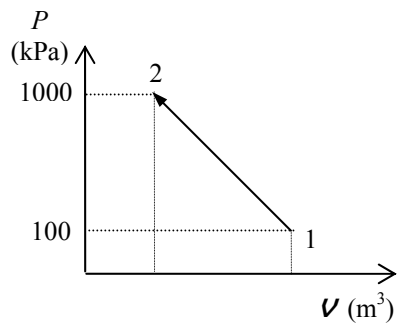

Carbon dioxide contained in a spring-loaded piston-cylinder device is heated. The work done and the heat transfer are to be determined.

Assumptions **1** CO_2 is an ideal gas since it is at a high temperature relative to its critical temperature of 304.2 K. **2** The kinetic and potential energy changes are negligible, $\Delta ke \cong \Delta pe \cong 0$.

Properties The properties of CO_2 are $R = 0.1889$ kJ/kg·K and $c_v = 0.657$ kJ/kg·K (Table A-2*a*).

Analysis We take CO_2 as the system. This is a *closed system* since no mass crosses the boundaries of the system. The energy balance for this system can be expressed as

$$\underbrace{E_{in} - E_{out}}_{\substack{\text{Net energy transfer}\\ \text{by heat, work, and mass}}} = \underbrace{\Delta E_{system}}_{\substack{\text{Change in internal, kinetic,}\\ \text{potential, etc. energies}}}$$

$$Q_{in} - W_{b,out} = \Delta U = mc_v(T_2 - T_1)$$

The initial and final specific volumes are

$$v_1 = \frac{mRT_1}{P_1} = \frac{(1\text{ kg})(0.1889\text{ kPa}\cdot\text{m}^3/\text{kg}\cdot\text{K})(298\text{ K})}{100\text{ kPa}} = 0.5629\text{ m}^3$$

$$v_2 = \frac{mRT_2}{P_2} = \frac{(1\text{ kg})(0.1889\text{ kPa}\cdot\text{m}^3/\text{kg}\cdot\text{K})(573\text{ K})}{1000\text{ kPa}} = 0.1082\text{ m}^3$$

Pressure changes linearly with volume and the work done is equal to the area under the process line 1-2:

$$\begin{aligned} W_{b,out} &= \text{Area} = \frac{P_1 + P_2}{2}(v_2 - v_1) \\ &= \frac{(100+1000)\text{kPa}}{2}(0.1082 - 0.5629)\text{m}^3\left(\frac{1\text{ kJ}}{1\text{ kPa}\cdot\text{m}^3}\right) \\ &= -250.1\text{ kJ} \end{aligned}$$

Thus,

$$W_{b,in} = \mathbf{250.1\ kJ}$$

Using the energy balance equation,

$$Q_{in} = W_{b,out} + mc_v(T_2 - T_1) = -250.1\text{ kJ} + (1\text{ kg})(0.657\text{ kJ/kg}\cdot\text{K})(300 - 25)\text{K} = -69.4\text{ kJ}$$

Thus,

$$Q_{out} = \mathbf{69.4\ kJ}$$

PROPRIETARY MATERIAL. © 2011 The McGraw-Hill Companies, Inc. Limited distribution permitted only to teachers and educators for course preparation. If you are a student using this Manual, you are using it without permission.

www.20file.org

4-75

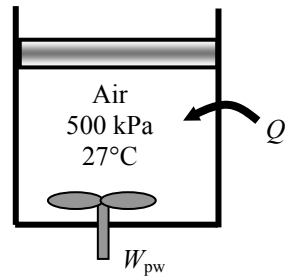

A piston-cylinder device contains air. A paddle wheel supplies a given amount of work to the air. The heat transfer is to be determined.

Assumptions **1** Air is an ideal gas since it is at a high temperature and low pressure relative to its critical point values of 132.5 K and 3.77 MPa. **2** The kinetic and potential energy changes are negligible, $\Delta ke \cong \Delta pe \cong 0$. **3** Constant specific heats can be used for air.

Analysis We take the air as the system. This is a *closed system* since no mass crosses the boundaries of the system. The energy balance for this system can be expressed as

$$\underbrace{E_{in} - E_{out}}_{\substack{\text{Net energy transfer}\\ \text{by heat, work, and mass}}} = \underbrace{\Delta E_{system}}_{\substack{\text{Change in internal, kinetic,}\\ \text{potential, etc. energies}}}$$

$$W_{pw,in} - W_{b,out} + Q_{in} = \Delta U = mc_v(T_2 - T_1)$$

$$W_{pw,in} - W_{b,out} + Q_{in} = 0 \quad (\text{since } T_1 = T_2)$$

$$Q_{in} = W_{b,out} - W_{pw,in}$$

Using the boundary work relation on a unit mass basis for the isothermal process of an ideal gas gives

$$w_{b,out} = RT \ln \frac{v_2}{v_1} = RT \ln 3 = (0.287 \text{ kJ/kg} \cdot \text{K})(300 \text{ K}) \ln 3 = 94.6 \text{ kJ/kg}$$

Substituting into the energy balance equation (expressed on a unit mass basis) gives

$$q_{in} = w_{b,out} - w_{pw,in} = 94.6 - 50 = \mathbf{44.6 \ kJ/kg}$$

Discussion Note that the energy content of the system remains constant in this case, and thus the total energy transfer output via boundary work must equal the total energy input via shaft work and heat transfer.

PROPRIETARY MATERIAL. © 2011 The McGraw-Hill Companies, Inc. Limited distribution permitted only to teachers and educators for course preparation. If you are a student using this Manual, you are using it without permission.

www.20file.org

4-76

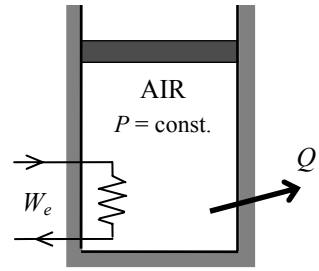

A cylinder is initially filled with air at a specified state. Air is heated electrically at constant pressure, and some heat is lost in the process. The amount of electrical energy supplied is to be determined.

Assumptions **1** The cylinder is stationary and thus the kinetic and potential energy changes are zero. **2** Air is an ideal gas with variable specific heats. **3** The thermal energy stored in the cylinder itself and the resistance wires is negligible. **4** The compression or expansion process is quasi-equilibrium.

Properties The initial and final enthalpies of air are (Table A-17)

$$h_1 = h_{@\,298\text{ K}} = 298.18 \text{ kJ/kg}$$
$$h_2 = h_{@\,350\text{ K}} = 350.49 \text{ kJ/kg}$$

Analysis We take the contents of the cylinder as the system. This is a closed system since no mass enters or leaves. The energy balance for this closed system can be expressed as

$$\underbrace{E_{in} - E_{out}}_{\substack{\text{Net energy transfer}\\ \text{by heat, work, and mass}}} = \underbrace{\Delta E_{\text{system}}}_{\substack{\text{Change in internal, kinetic,}\\ \text{potential, etc. energies}}}$$

$$W_{\text{e,in}} - Q_{\text{out}} - W_{\text{b,out}} = \Delta U \longrightarrow W_{\text{e,in}} = m(h_2 - h_1) + Q_{\text{out}}$$

since $\Delta U + W_b = \Delta H$ during a constant pressure quasi-equilibrium process. Substituting,

$$W_{\text{e,in}} = (15 \text{ kg})(350.49 - 298.18)\text{kJ/kg} + (60 \text{ kJ}) = 845 \text{ kJ}$$

or,

$$W_{e,in} = (845\text{kJ})\left(\frac{1 \text{ kWh}}{3600 \text{ kJ}}\right) = \mathbf{0.235\ kWh}$$

Alternative solution The specific heat of air at the average temperature of T_{avg} = (25+ 77)/2 = 51°C = 324 K is, from Table A-2b, $c_{p,\text{avg}}$ = 1.0065 kJ/kg.°C. Substituting,

$$W_{\text{e,in}} = mc_p(T_2 - T_1) + Q_{\text{out}} = (15 \text{ kg})(1.0065 \text{ kJ/kg.°C})(77 - 25)\text{°C} + 60 \text{ kJ} = 845 \text{ kJ}$$

or,

$$W_{\text{e,in}} = (845 \text{ kJ})\left(\frac{1 \text{ kWh}}{3600 \text{ kJ}}\right) = \mathbf{0.235\ kWh}$$

Discussion Note that for small temperature differences, both approaches give the same result.

PROPRIETARY MATERIAL. © 2011 The McGraw-Hill Companies, Inc. Limited distribution permitted only to teachers and educators for course preparation. If you are a student using this Manual, you are using it without permission.

www.20file.org

4-77

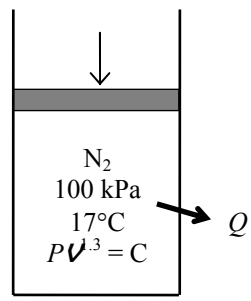

A cylinder initially contains nitrogen gas at a specified state. The gas is compressed polytropically until the volume is reduced by one-half. The work done and the heat transfer are to be determined.

Assumptions **1** The cylinder is stationary and thus the kinetic and potential energy changes are zero. **2** The N_2 is an ideal gas with constant specific heats. **3** The thermal energy stored in the cylinder itself is negligible. **4** The compression or expansion process is quasi-equilibrium.

Properties The gas constant of N_2 is $R = 0.2968$ kPa.m^3/kg.K (Table A-1). The c_v value of N_2 at the anticipated average temperature of 350 K is 0.744 kJ/kg.K (Table A-2b).

Analysis We take the contents of the cylinder as the system. This is a closed system since no mass crosses the system boundary. The energy balance for this closed system can be expressed as

$$\underbrace{E_{\text{in}} - E_{\text{out}}}_{\substack{\text{Net energy transfer}\\ \text{by heat, work, and mass}}} = \underbrace{\Delta E_{\text{system}}}_{\substack{\text{Change in internal, kinetic,}\\ \text{potential, etc. energies}}}$$

$$W_{\text{b,in}} - Q_{\text{out}} = \Delta U = m(u_2 - u_1)$$

$$W_{\text{b,in}} - Q_{\text{out}} = mc_v(T_2 - T_1)$$

The final pressure and temperature of nitrogen are

$$P_2V_2^{1.3} = P_1V_1^{1.3} \longrightarrow P_2 = \left(\frac{V_1}{V_2}\right)^{1.3} P_1 = 2^{1.3}(100\text{ kPa}) = 246.2\text{ kPa}$$

$$\frac{P_1V_1}{T_1} = \frac{P_2V_2}{T_2} \longrightarrow T_2 = \frac{P_2}{P_1}\frac{V_2}{V_1}T_1 = \frac{246.2\text{ kPa}}{100\text{ kPa}} \times 0.5 \times (290\text{ K}) = 357.0\text{ K}$$

Then the boundary work for this polytropic process can be determined from

$$W_{\text{b,in}} = -\int_1^2 P\,dV = -\frac{P_2V_2 - P_1V_1}{1-n} = -\frac{mR(T_2 - T_1)}{1-n}$$

$$= -\frac{(1.5\text{ kg})(0.2968\text{ kJ/kg}\cdot\text{K})(357.0 - 290)\text{K}}{1 - 1.3} = \mathbf{99.5\ kJ}$$

Substituting into the energy balance gives

$$Q_{\text{out}} = W_{\text{b,in}} - mc_v(T_2 - T_1)$$

$$= 99.5\text{ kJ} - (1.5\text{ kg})(0.744\text{ kJ/kg.K})(357.0 - 290)\text{K}$$

$$= \mathbf{24.7\ kJ}$$

PROPRIETARY MATERIAL. © 2011 The McGraw-Hill Companies, Inc. Limited distribution permitted only to teachers and educators for course preparation. If you are a student using this Manual, you are using it without permission.

www.20file.org

4-78 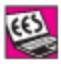 Problem 4-77 is reconsidered. The process is to be plotted on a *P-V* diagram, and the effect of the polytropic exponent n on the boundary work and heat transfer as the polytropic exponent varies from 1.1 to 1.6 is to be investigated. The boundary work and the heat transfer are to be plotted versus the polytropic exponent.

Analysis The problem is solved using EES, and the solution is given below.

```
Procedure      Work(P[2],V[2],P[1],V[1],n:W_in)
If n=1 then
W_in=-P[1]*V[1]*ln(V[2]/V[1])
Else
W_in=-(P[2]*V[2]-P[1]*V[1])/(1-n)
endif
End

"Input Data"

Vratio=0.5 "V[2]/V[1] = Vratio"
"n=1.3" "Polytropic exponent"
P[1] = 100 [kPa]
T[1] = (17+273) [K]
m=1.5 [kg]
MM=molarmass(nitrogen)
R_u=8.314 [kJ/kmol-K]
R=R_u/MM

V[1]=m*R*T[1]/P[1]

"Process equations"
V[2]=Vratio*V[1]
P[2]*V[2]/T[2]=P[1]*V[1]/T[1]"The combined ideal gas law for
states 1 and 2 plus the polytropic process relation give P[2] and T[2]"
P[2]*V[2]^n=P[1]*V[1]^n

"Conservation of Energy for the closed system:"
"E_in - E_out = DeltaE,  we neglect Delta KE and Delta PE for the system, the nitrogen."

Q_out= W_in-m*(u[2]-u[1])
u[1]=intenergy(N2, T=T[1])  "internal energy for nitrogen as an ideal gas, kJ/kg"
u[2]=intenergy(N2, T=T[2])
Call Work(P[2],V[2],P[1],V[1],n:W_in)

"The following is required for the P-v plots"
{P_plot*spv_plot/T_plot=P[1]*V[1]/m/T[1]
"The combined ideal gas law for states 1 and 2 plus the polytropic process relation give P[2] and T[2]"
P_plot*spv_plot^n=P[1]*(V[1]/m)^n}
{spV_plot=R*T_plot/P_plot"[m^3]"}
```

PROPRIETARY MATERIAL. © 2011 The McGraw-Hill Companies, Inc. Limited distribution permitted only to teachers and educators for course preparation. If you are a student using this Manual, you are using it without permission.

www.20file.org

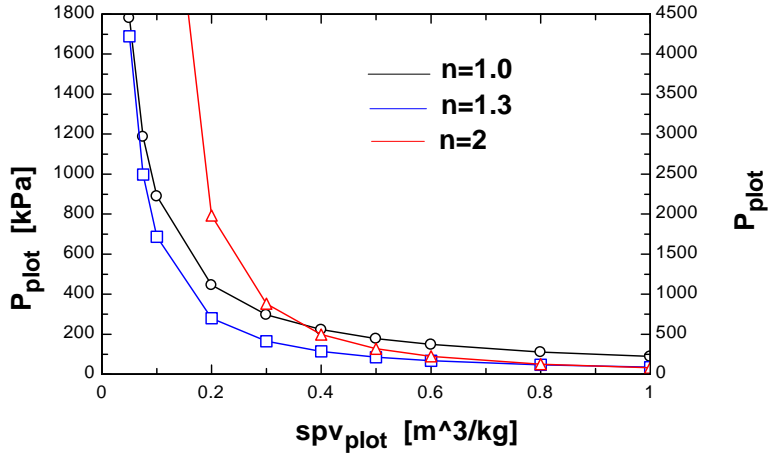

Pressure vs. specific volume as function of polytropic exponent

n	Q_{out} kJ]	W_{in} [kJ]
1.1	69.41	92.66
1.156	57.59	94.49
1.211	45.29	96.37
1.267	32.49	98.29
1.322	19.17	100.3
1.378	5.299	102.3
1.433	-9.141	104.4
1.489	-24.18	106.5
1.544	-39.87	108.7
1.6	-56.23	111

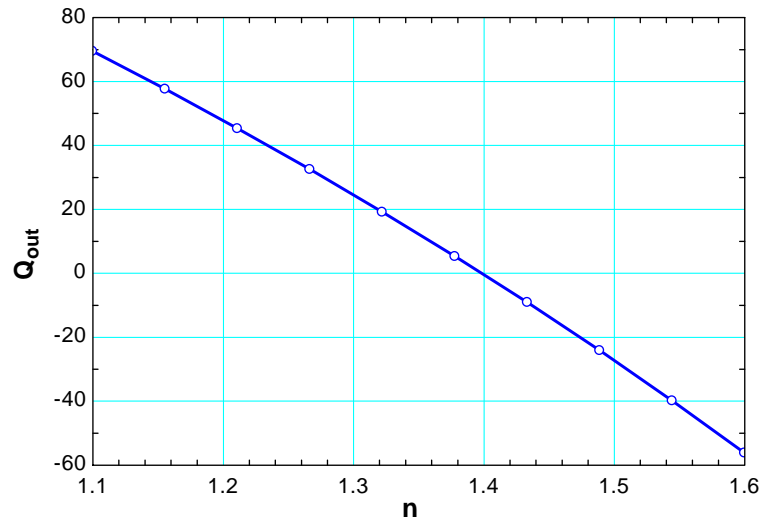

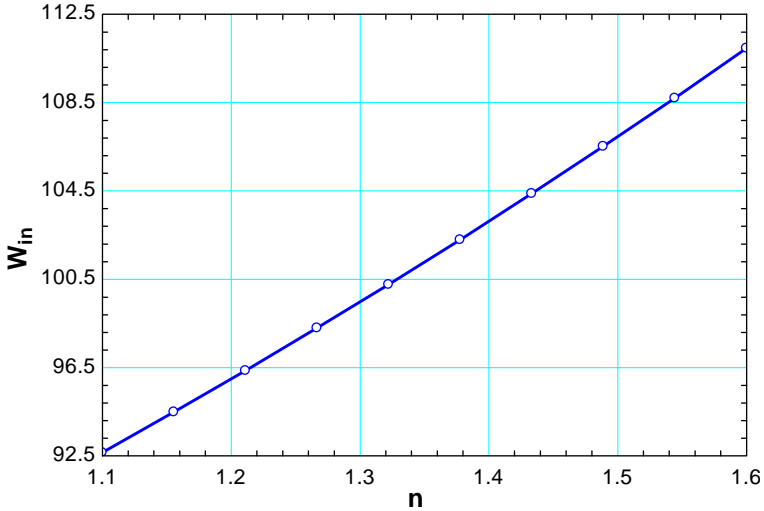

PROPRIETARY MATERIAL. © 2011 The McGraw-Hill Companies, Inc. Limited distribution permitted only to teachers and educators for course preparation. If you are a student using this Manual, you are using it without permission.

www.20file.org

4-79 It is observed that the air temperature in a room heated by electric baseboard heaters remains constant even though the heater operates continuously when the heat losses from the room amount to 6500 kJ/h. The power rating of the heater is to be determined.

Assumptions **1** Air is an ideal gas since it is at a high temperature and low pressure relative to its critical point values of -141°C and 3.77 MPa. **2** The kinetic and potential energy changes are negligible, $\Delta ke \cong \Delta pe \cong 0$. **3** The temperature of the room is said to remain constant during this process.

Analysis We take the room as the system. This is a closed system since no mass crosses the boundary of the system. The energy balance for this system reduces to

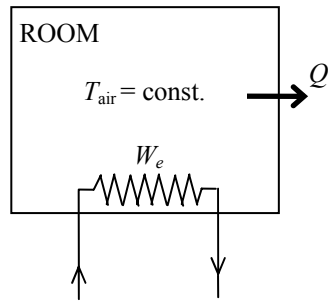

$$\underbrace{E_{in} - E_{out}}_{\substack{\text{Net energy transfer}\\ \text{by heat, work, and mass}}} = \underbrace{\Delta E_{system}}_{\substack{\text{Change in internal, kinetic,}\\ \text{potential, etc. energies}}}$$

$$W_{e,in} - Q_{out} = \Delta U = 0 \longrightarrow W_{e,in} = Q_{out}$$

since $\Delta U = mc_v\Delta T = 0$ for isothermal processes of ideal gases. Thus,

$$\dot{W}_{e,in} = \dot{Q}_{out} = (6500 \text{ kJ/h})\left(\frac{1 \text{ kW}}{3600 \text{ kJ/h}}\right) = \mathbf{1.81\ kW}$$

PROPRIETARY MATERIAL. © 2011 The McGraw-Hill Companies, Inc. Limited distribution permitted only to teachers and educators for course preparation. If you are a student using this Manual, you are using it without permission.

www.20file.org

4-80

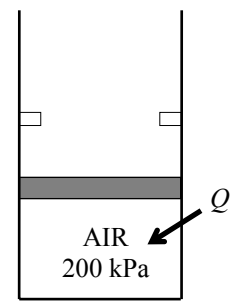

A cylinder equipped with a set of stops on the top is initially filled with air at a specified state. Heat is transferred to the air until the piston hits the stops, and then the pressure doubles. The work done by the air and the amount of heat transfer are to be determined, and the process is to be shown on a *P-v* diagram.

Assumptions **1** Air is an ideal gas with variable specific heats. **2** The kinetic and potential energy changes are negligible, $\Delta ke \cong \Delta pe \cong 0$. **3** The thermal energy stored in the cylinder itself is negligible.

Properties The gas constant of air is $R = 0.287$ kPa.m^3/kg.K (Table A-1).

Analysis We take the air in the cylinder to be the system. This is a closed system since no mass crosses the boundary of the system. The energy balance for this closed system can be expressed as

$$\underbrace{E_{\text{in}} - E_{\text{out}}}_{\substack{\text{Net energy transfer}\\ \text{by heat, work, and mass}}} = \underbrace{\Delta E_{\text{system}}}_{\substack{\text{Change in internal, kinetic,}\\ \text{potential, etc. energies}}}$$

$$Q_{\text{in}} - W_{\text{b,out}} = \Delta U = m(u_3 - u_1)$$

$$Q_{\text{in}} = m(u_3 - u_1) + W_{\text{b,out}}$$

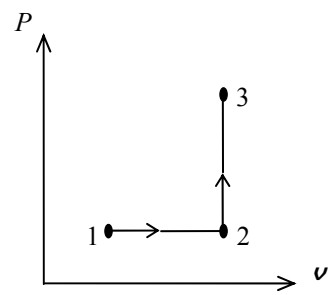

The initial and the final volumes and the final temperature of air are determined from

$$V_1 = \frac{mRT_1}{P_1} = \frac{(3\text{ kg})(0.287\text{ kPa}\cdot\text{m}^3/\text{kg}\cdot\text{K})(300\text{ K})}{200\text{ kPa}} = 1.29\text{ m}^3$$

$$V_3 = 2V_1 = 2\times 1.29 = 2.58\text{ m}^3$$

$$\frac{P_1V_1}{T_1} = \frac{P_3V_3}{T_3} \longrightarrow T_3 = \frac{P_3}{P_1}\frac{V_3}{V_1}T_1 = \frac{400\text{ kPa}}{200\text{ kPa}}\times 2\times(300\text{ K}) = 1200\text{ K}$$

No work is done during process 2-3 since $V_2 = V_3$. The pressure remains constant during process 1-2 and the work done during this process is

$$W_b = \int_1^2 P\,dV = P_2(V_2 - V_1)$$

$$= (200\text{ kPa})(2.58 - 1.29)\text{ m}^3\left(\frac{1\text{ kJ}}{1\text{ kPa}\cdot\text{m}^3}\right) = \mathbf{258\ kJ}$$

The initial and final internal energies of air are (Table A-17)

$$u_1 = u_{@300\text{ K}} = 214.07\text{ kJ/kg}$$

$$u_3 = u_{@1200\text{ K}} = 933.33\text{ kJ/kg}$$

Substituting,

$$Q_{\text{in}} = (3\text{ kg})(933.33 - 214.07)\text{kJ/kg} + 258\text{ kJ} = \mathbf{2416\ kJ}$$

Alternative solution The specific heat of air at the average temperature of $T_{\text{avg}} = (300 + 1200)/2 = 750$ K is, from Table A-2b, $c_{v\text{avg}} = 0.800$ kJ/kg.K. Substituting

$$Q_{\text{in}} = m(u_3 - u_1) + W_{\text{b,out}} \cong mc_v(T_3 - T_1) + W_{\text{b,out}}$$

$$= (3\text{ kg})(0.800\text{ kJ/kg.K})(1200 - 300)\text{ K} + 258\text{ kJ} = \mathbf{2418\ kJ}$$

PROPRIETARY MATERIAL. © 2011 The McGraw-Hill Companies, Inc. Limited distribution permitted only to teachers and educators for course preparation. If you are a student using this Manual, you are using it without permission.

www.20file.org

4-81 Air at a specified state contained in a piston-cylinder device with a set of stops is heated until a final temperature. The amount of heat transfer is to be determined.

Assumptions **1** Air is an ideal gas since it is at a high temperature relative to its critical temperature of 304.2 K. **2** The kinetic and potential energy changes are negligible, $\Delta ke \cong \Delta pe \cong 0$.

Properties The properties of air are $R = 0.287$ kJ/kg·K and $c_v = 0.718$ kJ/kg·K (Table A-2*a*).

Analysis We take air as the system. This is a *closed system* since no mass crosses the boundaries of the system. The energy balance for this system can be expressed as

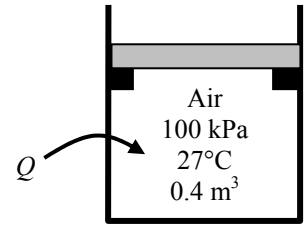

$$\underbrace{E_{in} - E_{out}}_{\substack{\text{Net energy transfer}\\ \text{by heat, work, and mass}}} = \underbrace{\Delta E_{system}}_{\substack{\text{Change in internal, kinetic,}\\ \text{potential, etc. energies}}}$$

$$Q_{in} - W_{b,out} = \Delta U = mc_v(T_2 - T_1)$$

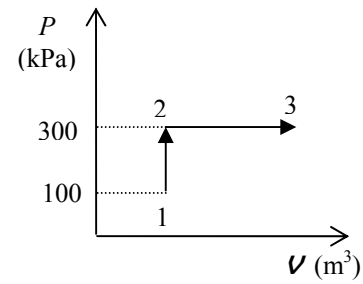

The volume will be constant until the pressure is 300 kPa:

$$T_2 = T_1 \frac{P_2}{P_1} = (300\text{ K})\frac{300\text{ kPa}}{100\text{ kPa}} = 900\text{ K}$$

The mass of the air is

$$m = \frac{P_1 V_1}{RT_1} = \frac{(100\text{ kPa})(0.4\text{ m}^3)}{(0.287\text{ kPa}\cdot\text{m}^3/\text{kg}\cdot\text{K})(300\text{ K})} = 0.4646\text{ kg}$$

The boundary work done during process 2-3 is

$$\begin{aligned} W_{b,out} &= P_2(V_3 - V_2) = mR(T_3 - T_2) \\ &= (0.4646\text{ kg})(0.287\text{ kPa}\cdot\text{m}^3/\text{kg}\cdot\text{K})(1200 - 900)\text{K} \\ &= 40\text{ kJ} \end{aligned}$$

Substituting these values into energy balance equation,

$$Q_{in} = W_{b,out} + mc_v(T_3 - T_1) = 40\text{ kJ} + (0.4646\text{ kg})(0.718\text{ kJ/kg}\cdot\text{K})(1200 - 300)\text{K} = \mathbf{340\ kJ}$$

PROPRIETARY MATERIAL. © 2011 The McGraw-Hill Companies, Inc. Limited distribution permitted only to teachers and educators for course preparation. If you are a student using this Manual, you are using it without permission.

www.20file.org

4-82 Air at a specified state contained in a piston-cylinder device undergoes an isothermal and constant volume process until a final temperature. The process is to be sketched on the P-V diagram and the amount of heat transfer is to be determined.

Assumptions **1** Air is an ideal gas since it is at a high temperature relative to its critical temperature of 304.2 K. **2** The kinetic and potential energy changes are negligible, $\Delta ke \cong \Delta pe \cong 0$.

Properties The properties of air are $R = 0.287$ kJ/kg·K and $c_v = 0.718$ kJ/kg·K (Table A-2*a*).

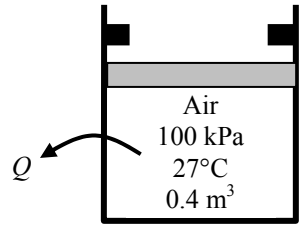

Analysis (a) The processes 1-2 (isothermal) and 2-3 (constant-volume) are sketched on the P-V diagram as shown.

(b)

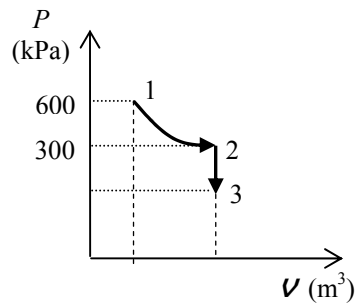

We take air as the system. This is a *closed system* since no mass crosses the boundaries of the system. The energy balance for this system fort he process 1-3 can be expressed as

$$\underbrace{E_{in} - E_{out}}_{\substack{\text{Net energy transfer}\\ \text{by heat, work, and mass}}} = \underbrace{\Delta E_{system}}_{\substack{\text{Change in internal, kinetic,}\\ \text{potential, etc. energies}}}$$

$$-W_{b,out,1-2} + Q_{in} = \Delta U = mc_v(T_3 - T_1)$$

The mass of the air is

$$m = \frac{P_1 V_1}{RT_1} = \frac{(600\text{ kPa})(0.8\text{ m}^3)}{(0.287\text{ kPa}\cdot\text{m}^3/\text{kg}\cdot\text{K})(1200\text{ K})} = 1.394\text{ kg}$$

The work during process 1-2 is determined from boundary work relation for an isothermal process to be

$$W_{b,out,1-2} = mRT_1 \ln\frac{V_2}{V_1} = mRT_1 \ln\frac{P_1}{P_2}$$

$$= (1.394\text{ kg})(0.287\text{ kPa}\cdot\text{m}^3/\text{kg}\cdot\text{K})(1200\text{ K})\ln\frac{600\text{ kPa}}{300\text{ kPa}}$$

$$= 332.8\text{ kJ}$$

since $\frac{V_2}{V_1} = \frac{P_1}{P_2}$ for an isothermal process.

Substituting these values into energy balance equation,

$$Q_{in} = W_{b,out,1\text{-}2} + mc_v(T_3 - T_1)$$

$$= 332.8\text{ kJ} + (1.394\text{ kg})(0.718\text{ kJ/kg}\cdot\text{K})(300 - 1200)\text{K}$$

$$= \mathbf{-568\text{ kJ}}$$

Thus,

$$Q_{out} = \mathbf{568\text{ kJ}}$$

PROPRIETARY MATERIAL. © 2011 The McGraw-Hill Companies, Inc. Limited distribution permitted only to teachers and educators for course preparation. If you are a student using this Manual, you are using it without permission.

www.20file.org

4-83

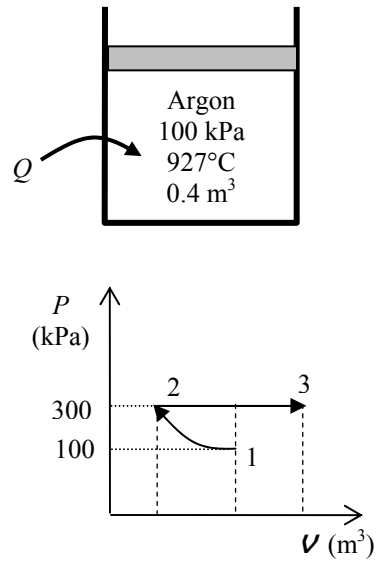

Argon at a specified state contained in a piston-cylinder device with a set of stops is compressed at constant temperature until a final volume. The process is to be sketched on the *P*-*V* diagram and the amount of heat transfer is to be determined.

Assumptions **1** Argon is an ideal gas **2** The kinetic and potential energy changes are negligible, $\Delta ke \cong \Delta pe \cong 0$.

Properties The properties of argon are $R = 0.2081$ kJ/kg·K and $c_v = 0.3122$ kJ/kg·K (Table A-2*a*).

Analysis (a) The processes 1-2 (isothermal) and 2-3 (isobaric) are sketched on the P-*V* diagram as shown.

(b) We take argon as the system. This is a *closed system* since no mass crosses the boundaries of the system. The energy balance for this system fort he process 1-3 can be expressed as

$$\underbrace{E_{in} - E_{out}}_{\substack{\text{Net energy transfer}\\ \text{by heat, work, and mass}}} = \underbrace{\Delta E_{system}}_{\substack{\text{Change in internal, kinetic,}\\ \text{potential, etc. energies}}}$$

$$W_{b,in,1-2} + Q_{in} - W_{b,out,2-3} = \Delta U = mc_v(T_3 - T_1)$$

The mass of the air is

$$m = \frac{P_1 V_1}{RT_1} = \frac{(100\text{ kPa})(0.4\text{ m}^3)}{(0.2081\text{ kPa}\cdot\text{m}^3/\text{kg}\cdot\text{K})(300\text{ K})} = 0.6407\text{ kg}$$

The pressure at state 2 is (1-2, isothermal process)

$$P_2 = P_1\frac{V_1}{V_2} = (100\text{ kPa})\frac{0.4\text{ m}^3}{0.2\text{ m}^3} = 200\text{ kPa}$$

The temperature at state 3 is (2-3, isobaric process)

$$T_3 = T_2\frac{V_3}{V_2} = (300\text{ K})\frac{0.6\text{ m}^3}{0.2\text{ m}^3} = 900\text{ K}$$

The compression work during process 1-2 is determined from boundary work relation for an isothermal process to be

$$W_{b,out,1-2} = mRT_1\ln\frac{V_2}{V_1} = (0.6407\text{ kg})(0.2081\text{ kPa}\cdot\text{m}^3/\text{kg}\cdot\text{K})(300\text{ K})\ln\frac{0.2\text{ m}^3}{0.4\text{ m}^3} = -27.7\text{ kJ}$$

Thus, $W_{b,in,1-2} = 27.7$ kJ

The expansion work during process 2-3 is determined from boundary work relation for a constant-pressure process to be

$$W_{b,out,2-3} = P_2(V_3 - V_2) = mR(T_3 - T_2) = (0.6407\text{ kg})(0.2081\text{ kPa}\cdot\text{m}^3/\text{kg}\cdot\text{K})(900-300)\text{K} = 80.0\text{ kJ}$$

Substituting these values into energy balance equation,

$$\begin{aligned} Q_{in} &= W_{b,out,2-3} - W_{b,in,1-2} + mc_v(T_3 - T_1) \\ &= 80\text{ kJ} - 27.7\text{ kJ} + (0.6407\text{ kg})(0.3122\text{ kJ/kg}\cdot\text{K})(900-300)\text{K} \\ &= \mathbf{172.2\ kJ} \end{aligned}$$

PROPRIETARY MATERIAL. © 2011 The McGraw-Hill Companies, Inc. Limited distribution permitted only to teachers and educators for course preparation. If you are a student using this Manual, you are using it without permission.

www.20file.org

4-84

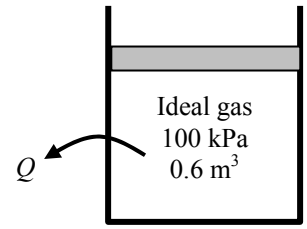

An ideal gas at a specified state contained in a piston-cylinder device undergoes an isothermal process during which heat is lost from the gas. The final pressure and volume are to be determined.

Assumptions **1** The kinetic and potential energy changes are negligible, $\Delta ke \cong \Delta pe \cong 0$.

Properties The properties of air are $R = 0.287$ kJ/kg·K and $c_v = 0.718$ kJ/kg·K (Table A-2*a*).

Analysis We take the ideal gas as the system. This is a *closed system* since no mass crosses the boundaries of the system. The energy balance for this system fort he process 1-3 can be expressed as

$$\underbrace{E_{in} - E_{out}}_{\substack{\text{Net energy transfer}\\ \text{by heat, work, and mass}}} = \underbrace{\Delta E_{system}}_{\substack{\text{Change in internal, kinetic,}\\ \text{potential, etc. energies}}}$$

$$-Q_{out} - W_{b,out} = \Delta U = mc_v(T_3 - T_1) = 0 \text{ since } T_2 = T_1$$

$$-Q_{out} = W_{b,out}$$

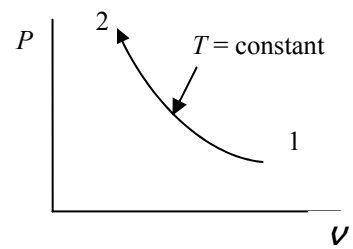

The boundary work for an isothermal process is determined from

$$W_{b,out} = \int_1^2 P\,dV = \int_1^2 \frac{mRT}{V}\,dV = mRT \ln\frac{V_2}{V_1} = P_1V_1 \ln\frac{V_2}{V_1}$$

Thus,

$$\frac{V_2}{V_1} = \exp\left(\frac{W_{b,out}}{P_1V_1}\right) = \exp\left(\frac{-Q_{out}}{P_1V_1}\right) = \exp\left(\frac{-60\text{ kJ}}{(100\text{ kPa})(0.6\text{ m}^3)}\right) = \exp(-1) = 0.3679$$

and

$$V_2 = 0.3679V_1 = 0.3679(0.6\text{ m}^3) = \mathbf{0.221\ m^3}$$

The final pressure is found from the combined ideal gas law:

$$\frac{P_1V_1}{T_1} = \frac{P_2V_2}{T_2} \longrightarrow P_2 = P_1\frac{V_1}{V_2} = (100\text{ kPa})\frac{1}{0.3679} = \mathbf{272\ kPa}$$

PROPRIETARY MATERIAL. © 2011 The McGraw-Hill Companies, Inc. Limited distribution permitted only to teachers and educators for course preparation. If you are a student using this Manual, you are using it without permission.

www.20file.org

Closed System Energy Analysis: Solids and Liquids

4-85 An iron block is heated. The internal energy and enthalpy changes are to be determined for a given temperature change.

Assumptions Iron is an incompressible substance with a constant specific heat.

Properties The specific heat of iron is 0.45 kJ/kg·K (Table A-3*b*).

Analysis The internal energy and enthalpy changes are equal for a solid. Then,

$$\Delta H = \Delta U = mc\Delta T = (1\,\text{kg})(0.45\,\text{kJ/kg}\cdot\text{K})(75-25)\text{K} = \mathbf{22.5\ kJ}$$

4-86E Liquid water experiences a process from one state to another. The internal energy and enthalpy changes are to be determined under different assumptions.

Analysis (a) Using the properties from compressed liquid tables

$$u_1 \cong u_{f@50°\text{F}} = 18.07\ \text{Btu/lbm} \quad \text{(Table A - 4E)}$$

$$h_1 = h_{f@50°\text{F}} + v_f(P - P_{\text{sat}@T})$$
$$= 18.07\ \text{Btu/lbm} + (0.01602\ \text{ft}^3/\text{lbm})(50-0.17812)\ \text{psia}\left(\frac{1\ \text{Btu}}{5.404\ \text{psia}\cdot\text{ft}^3}\right) = 18.21\ \text{Btu/lbm}$$

$$\left.\begin{array}{l} P_2 = 2000\ \text{psia} \\ T_2 = 100°\text{F} \end{array}\right\} \begin{array}{l} u_2 = 67.36\ \text{Btu/lbm} \\ h_2 = 73.30\ \text{Btu/lbm} \end{array} \quad \text{(Table A - 7E)}$$

$$\Delta u = u_2 - u_1 = 67.36 - 18.07 = \mathbf{49.29\ Btu/lbm}$$
$$\Delta h = h_2 - h_1 = 73.30 - 18.21 = \mathbf{55.08\ Btu/lbm}$$

(b) Using incompressible substance approximation and property tables (Table A-4E),

$$u_1 \cong u_{f@50°\text{F}} = 18.07\ \text{Btu/lbm}$$
$$h_1 \cong h_{f@50°\text{F}} = 18.07\ \text{Btu/lbm}$$
$$u_2 \cong u_{f@100°\text{F}} = 68.03\ \text{Btu/lbm}$$
$$h_2 \cong h_{f@100°\text{F}} = 68.03\ \text{Btu/lbm}$$

$$\Delta u = u_2 - u_1 = 68.03 - 18.07 = \mathbf{49.96\ Btu/lbm}$$
$$\Delta h = h_2 - h_1 = 68.03 - 18.07 = \mathbf{49.96\ Btu/lbm}$$

(c) Using specific heats and taking the specific heat of water to be 1.00 Btu/lbm·R (Table A-3E*a*),

$$\Delta h = \Delta u = c\Delta T = (1.00\ \text{Btu/lbm}\cdot\text{R})(100-50)\text{R} = \mathbf{50\ Btu/lbm}$$

PROPRIETARY MATERIAL. © 2011 The McGraw-Hill Companies, Inc. Limited distribution permitted only to teachers and educators for course preparation. If you are a student using this Manual, you are using it without permission.

www.20file.org

4-

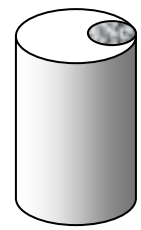

87E A person shakes a canned of drink in a iced water to cool it. The mass of the ice that will melt by the time the canned drink is cooled to a specified temperature is to be determined.

Assumptions **1** The thermal properties of the drink are constant, and are taken to be the same as those of water. **2** The effect of agitation on the amount of ice melting is negligible. **3** The thermal energy capacity of the can itself is negligible, and thus it does not need to be considered in the analysis.

Properties The density and specific heat of water at the average temperature of (75+45)/2 = 60°F are ρ = 62.3 lbm/ft^3, and c_p = 1.0 Btu/lbm.°F (Table A-3E). The heat of fusion of water is 143.5 Btu/lbm.

Analysis We take a canned drink as the system. The energy balance for this closed system can be expressed as

$$\underbrace{E_{\text{in}} - E_{\text{out}}}_{\substack{\text{Net energy transfer}\\ \text{by heat, work, and mass}}} = \underbrace{\Delta E_{\text{system}}}_{\substack{\text{Change in internal, kinetic,}\\ \text{potential, etc. energies}}}$$

$$-Q_{\text{out}} = \Delta U_{\text{canned drink}} = m(u_2 - u_1) \longrightarrow Q_{\text{out}} = mc(T_1 - T_2)$$

Cola
75°F

Noting that 1 gal = 128 oz and 1 ft^3 = 7.48 gal = 957.5 oz, the total amount of heat transfer from a ball is

$$m = \rho V = (62.3\ \text{lbm/ft}^3)(12\ \text{oz/can})\left(\frac{1\ \text{ft}^3}{7.48\ \text{gal}}\right)\left(\frac{1\ \text{gal}}{128\ \text{fluid oz}}\right) = 0.781\ \text{lbm/can}$$

$$Q_{\text{out}} = mc(T_1 - T_2) = (0.781\ \text{lbm/can})(1.0\ \text{Btu/lbm.°F})(75-45)\text{°F} = 23.4\ \text{Btu/can}$$

Noting that the heat of fusion of water is 143.5 Btu/lbm, the amount of ice that will melt to cool the drink is

$$m_{\text{ice}} = \frac{Q_{\text{out}}}{h_{if}} = \frac{23.4\ \text{Btu/can}}{143.5\ \text{Btu/lbm}} = \mathbf{0.163\ lbm} \quad \text{(per can of drink)}$$

since heat transfer to the ice must be equal to heat transfer from the can.

Discussion The actual amount of ice melted will be greater since agitation will also cause some ice to melt.

PROPRIETARY MATERIAL. © 2011 The McGraw-Hill Companies, Inc. Limited distribution permitted only to teachers and educators for course preparation. If you are a student using this Manual, you are using it without permission.

www.20file.org

4-88

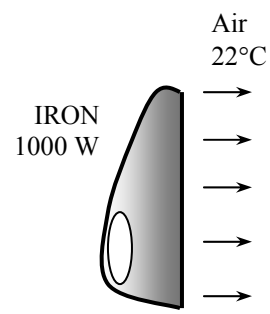

An iron whose base plate is made of an aluminum alloy is turned on. The minimum time for the plate to reach a specified temperature is to be determined.

Assumptions **1** It is given that 85 percent of the heat generated in the resistance wires is transferred to the plate. **2** The thermal properties of the plate are constant. **3** Heat loss from the plate during heating is disregarded since the minimum heating time is to be determined. **4** There are no changes in kinetic and potential energies. **5** The plate is at a uniform temperature at the end of the process.

Properties The density and specific heat of the aluminum alloy plate are given to be ρ = 2770 kg/m^3 and c_p = 875 kJ/kg.°C.

Analysis The mass of the iron's base plate is

$$m = \rho V = \rho LA = (2770\ \text{kg/m}^3)(0.005\ \text{m})(0.03\ \text{m}^2) = 0.4155\ \text{kg}$$

Noting that only 85 percent of the heat generated is transferred to the plate, the rate of heat transfer to the iron's base plate is

$$\dot{Q}_{\text{in}} = 0.90 \times 1000\ \text{W} = 900\ \text{W}$$

We take plate to be the system. The energy balance for this closed system can be expressed as

$$\underbrace{E_{\text{in}} - E_{\text{out}}}_{\substack{\text{Net energy transfer}\\ \text{by heat, work, and mass}}} = \underbrace{\Delta E_{\text{system}}}_{\substack{\text{Change in internal, kinetic,}\\ \text{potential, etc. energies}}}$$

$$Q_{\text{in}} = \Delta U_{\text{plate}} = m(u_2 - u_1) \longrightarrow \dot{Q}_{\text{in}} \Delta t = mc(T_2 - T_1)$$

Solving for Δt and substituting,

$$\Delta t = \frac{mc\Delta T_{\text{plate}}}{\dot{Q}_{\text{in}}} = \frac{(0.4155\ \text{kg})(875\ \text{J/kg.°C})(200 - 22)\text{°C}}{900\ \text{J/s}} = \mathbf{71.9\ s}$$

which is the time required for the plate temperature to reach the specified temperature.

PROPRIETARY MATERIAL. © 2011 The McGraw-Hill Companies, Inc. Limited distribution permitted only to teachers and educators for course preparation. If you are a student using this Manual, you are using it without permission.

www.20file.org

4-89

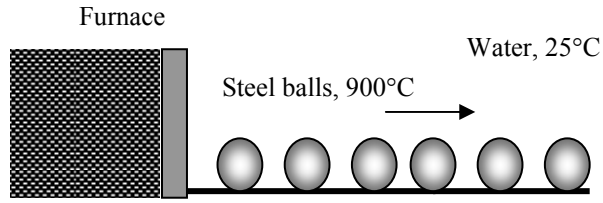

Stainless steel ball bearings leaving the oven at a specified uniform temperature at a specified rate are exposed to air and are cooled before they are dropped into the water for quenching. The rate of heat transfer from the ball bearing to the air is to be determined.

Assumptions **1** The thermal properties of the bearing balls are constant. **2** The kinetic and potential energy changes of the balls are negligible. **3** The balls are at a uniform temperature at the end of the process

Properties The density and specific heat of the ball bearings are given to be ρ = 8085 kg/m^3 and c_p = 0.480 kJ/kg.°C.

Analysis We take a single bearing ball as the system. The energy balance for this closed system can be expressed as

$$\underbrace{E_{\text{in}} - E_{\text{out}}}_{\substack{\text{Net energy transfer}\\ \text{by heat, work, and mass}}} = \underbrace{\Delta E_{\text{system}}}_{\substack{\text{Change in internal, kinetic,}\\ \text{potential, etc. energies}}}$$

$$-Q_{\text{out}} = \Delta U_{\text{ball}} = m(u_2 - u_1)$$

$$Q_{\text{out}} = mc(T_1 - T_2)$$

The total amount of heat transfer from a ball is

$$m = \rho V = \rho \frac{\pi D^3}{6} = (8085\ \text{kg/m}^3)\frac{\pi(0.012\ \text{m})^3}{6} = 0.007315\ \text{kg}$$

$$Q_{\text{out}} = mc(T_1 - T_2) = (0.007315\ \text{kg})(0.480\ \text{kJ/kg.°C})(900 - 850)\text{°C} = 0.1756\ \text{kJ/ball}$$

Then the rate of heat transfer from the balls to the air becomes

$$\dot{Q}_{\text{total}} = \dot{n}_{\text{ball}} Q_{\text{out (per ball)}} = (800\ \text{balls/min}) \times (0.1756\ \text{kJ/ball}) = \mathbf{140.5\ kJ/min} = \mathbf{2.34\ kW}$$

Therefore, heat is lost to the air at a rate of 2.34 kW.

4-90

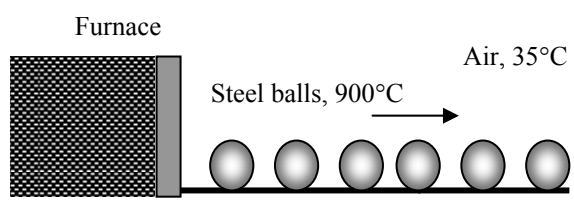

Carbon steel balls are to be annealed at a rate of 2500/h by heating them first and then allowing them to cool slowly in ambient air at a specified rate. The total rate of heat transfer from the balls to the ambient air is to be determined.

Assumptions **1** The thermal properties of the balls are constant. **2** There are no changes in kinetic and potential energies. **3** The balls are at a uniform temperature at the end of the process

Properties The density and specific heat of the balls are given to be ρ = 7833 kg/m^3 and c_p = 0.465 kJ/kg.°C.

Analysis We take a single ball as the system. The energy balance for this closed system can be expressed as

$$\underbrace{E_{\text{in}} - E_{\text{out}}}_{\substack{\text{Net energy transfer}\\ \text{by heat, work, and mass}}} = \underbrace{\Delta E_{\text{system}}}_{\substack{\text{Change in internal, kinetic,}\\ \text{potential, etc. energies}}}$$

$$-Q_{\text{out}} = \Delta U_{\text{ball}} = m(u_2 - u_1)$$

$$Q_{\text{out}} = mc(T_1 - T_2)$$

(*b*) The amount of heat transfer from a single ball is

$$m = \rho V = \rho \frac{\pi D^3}{6} = (7833\ \text{kg/m}^3)\frac{\pi(0.008\ \text{m})^3}{6} = 0.00210\ \text{kg}$$

$$Q_{\text{out}} = mc_p(T_1 - T_2) = (0.0021\ \text{kg})(0.465\ \text{kJ/kg.°C})(900 - 100)\text{°C} = 0.781\ \text{kJ (per ball)}$$

Then the total rate of heat transfer from the balls to the ambient air becomes

$$\dot{Q}_{\text{out}} = \dot{n}_{\text{ball}} Q_{\text{out}} = (2500\ \text{balls/h}) \times (0.781\ \text{kJ/ball}) = 1{,}953\ \text{kJ/h} = \mathbf{542\ W}$$

PROPRIETARY MATERIAL. © 2011 The McGraw-Hill Companies, Inc. Limited distribution permitted only to teachers and educators for course preparation. If you are a student using this Manual, you are using it without permission.

www.20file.org

4-91

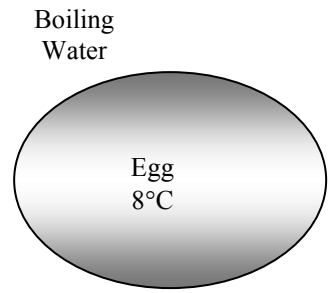

An egg is dropped into boiling water. The amount of heat transfer to the egg by the time it is cooked is to be determined.

Assumptions **1** The egg is spherical in shape with a radius of r_0 = 2.75 cm. **2** The thermal properties of the egg are constant. **3** Energy absorption or release associated with any chemical and/or phase changes within the egg is negligible. **4** There are no changes in kinetic and potential energies.

Properties The density and specific heat of the egg are given to be ρ = 1020 kg/m^3 and c_p = 3.32 kJ/kg.°C.

Analysis We take the egg as the system. This is a closes system since no mass enters or leaves the egg. The energy balance for this closed system can be expressed as

$$\underbrace{E_{\text{in}} - E_{\text{out}}}_{\substack{\text{Net energy transfer}\\ \text{by heat, work, and mass}}} = \underbrace{\Delta E_{\text{system}}}_{\substack{\text{Change in internal, kinetic,}\\ \text{potential, etc. energies}}}$$

$$Q_{\text{in}} = \Delta U_{\text{egg}} = m(u_2 - u_1) = mc(T_2 - T_1)$$

Then the mass of the egg and the amount of heat transfer become

$$m = \rho V = \rho \frac{\pi D^3}{6} = (1020\ \text{kg/m}^3)\frac{\pi(0.055\ \text{m})^3}{6} = 0.0889\ \text{kg}$$

$$Q_{\text{in}} = mc_p(T_2 - T_1) = (0.0889\ \text{kg})(3.32\ \text{kJ/kg.°C})(80 - 8)\text{°C} = \mathbf{21.2\ kJ}$$

4-

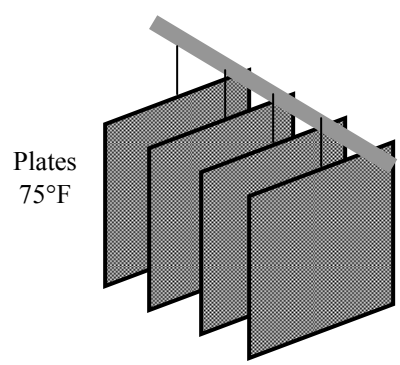

92E Large brass plates are heated in an oven at a rate of 300/min. The rate of heat transfer to the plates in the oven is to be determined.

Assumptions **1** The thermal properties of the plates are constant. **2** The changes in kinetic and potential energies are negligible.

Properties The density and specific heat of the brass are given to be ρ = 532.5 lbm/ft^3 and c_p = 0.091 Btu/lbm.°F.

Analysis We take the plate to be the system. The energy balance for this closed system can be expressed as

$$\underbrace{E_{\text{in}} - E_{\text{out}}}_{\substack{\text{Net energy transfer}\\ \text{by heat, work, and mass}}} = \underbrace{\Delta E_{\text{system}}}_{\substack{\text{Change in internal, kinetic,}\\ \text{potential, etc. energies}}}$$

$$Q_{\text{in}} = \Delta U_{\text{plate}} = m(u_2 - u_1) = mc(T_2 - T_1)$$

The mass of each plate and the amount of heat transfer to each plate is

$$m = \rho V = \rho LA = (532.5\ \text{lbm/ft}^3)[(1.2/12\ \text{ft})(2\ \text{ft})(2\ \text{ft})] = 213\ \text{lbm}$$

$$Q_{\text{in}} = mc(T_2 - T_1) = (213\ \text{lbm/plate})(0.091\ \text{Btu/lbm.°F})(1000 - 75)\text{°F} = 17{,}930\ \text{Btu/plate}$$

Then the total rate of heat transfer to the plates becomes

$$\dot{Q}_{\text{total}} = \dot{n}_{\text{plate}} Q_{\text{in, per plate}} = (300\ \text{plates/min}) \times (17{,}930\ \text{Btu/plate}) = \mathbf{5{,}379{,}000\ Btu/min = 89{,}650\ Btu/s}$$

PROPRIETARY MATERIAL. © 2011 The McGraw-Hill Companies, Inc. Limited distribution permitted only to teachers and educators for course preparation. If you are a student using this Manual, you are using it without permission.

www.20file.org

4-93

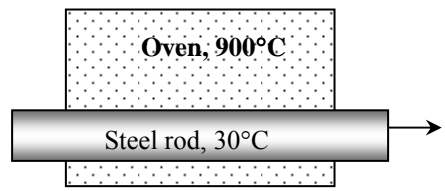

Long cylindrical steel rods are heat-treated in an oven. The rate of heat transfer to the rods in the oven is to be determined.

Assumptions **1** The thermal properties of the rods are constant. **2** The changes in kinetic and potential energies are negligible.

Properties The density and specific heat of the steel rods are given to be ρ = 7833 kg/m^3 and c_p = 0.465 kJ/kg.°C.

Analysis Noting that the rods enter the oven at a velocity of 2 m/min and exit at the same velocity, we can say that a 3-m long section of the rod is heated in the oven in 1 min. Then the mass of the rod heated in 1 minute is

$$m = \rho \boldsymbol{V} = \rho LA = \rho L(\pi D^2/4) = (7833\ \text{kg/m}^3)(2\ \text{m})[\pi(0.08\ \text{m})^2/4] = 78.75\ \text{kg}$$

We take the 2-m section of the rod in the oven as the system. The energy balance for this closed system can be expressed as

$$\underbrace{E_{\text{in}} - E_{\text{out}}}_{\substack{\text{Net energy transfer}\\ \text{by heat, work, and mass}}} = \underbrace{\Delta E_{\text{system}}}_{\substack{\text{Change in internal, kinetic,}\\ \text{potential, etc. energies}}}$$

$$Q_{\text{in}} = \Delta U_{\text{rod}} = m(u_2 - u_1) = mc(T_2 - T_1)$$

Substituting,

$$Q_{\text{in}} = mc(T_2 - T_1) = (78.75\ \text{kg})(0.465\ \text{kJ/kg.°C})(700 - 30)\text{°C} = 24{,}530\ \text{kJ}$$

Noting that this much heat is transferred in 1 min, the rate of heat transfer to the rod becomes

$$\dot{Q}_{\text{in}} = Q_{\text{in}}/\Delta t = (24{,}530\ \text{kJ})/(1\ \text{min}) = 24{,}530\ \text{kJ/min} = \mathbf{409\ kW}$$

PROPRIETARY MATERIAL. © 2011 The McGraw-Hill Companies, Inc. Limited distribution permitted only to teachers and educators for course preparation. If you are a student using this Manual, you are using it without permission.

www.20file.org

4-94

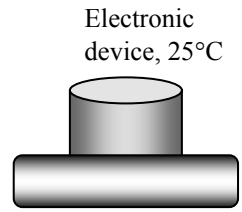

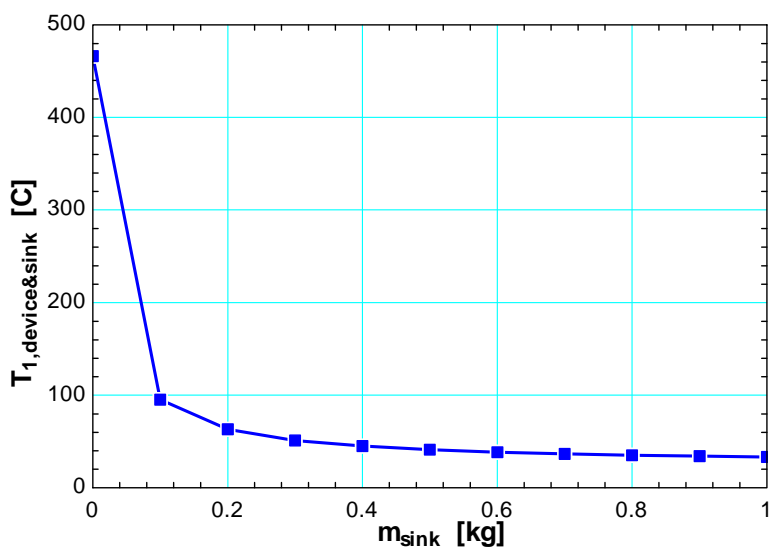

An electronic device is on for 5 minutes, and off for several hours. The temperature of the device at the end of the 5-min operating period is to be determined for the cases of operation with and without a heat sink.

Assumptions **1** The device and the heat sink are isothermal. **2** The thermal properties of the device and of the sink are constant. **3** Heat loss from the device during on time is disregarded since the highest possible temperature is to be determined.

Properties The specific heat of the device is given to be c_p = 850 J/kg.°C. The specific heat of aluminum at room temperature of 300 K is 902 J/kg.°C (Table A-3).

Analysis We take the device to be the system. Noting that electrical energy is supplied, the energy balance for this closed system can be expressed as

$$\underbrace{E_{\text{in}} - E_{\text{out}}}_{\substack{\text{Net energy transfer}\\ \text{by heat, work, and mass}}} = \underbrace{\Delta E_{\text{system}}}_{\substack{\text{Change in internal, kinetic,}\\ \text{potential, etc. energies}}}$$

$$W_{\text{e,in}} = \Delta U_{\text{device}} = m(u_2 - u_1)$$

$$\dot{W}_{\text{e,in}}\Delta t = mc(T_2 - T_1)$$

Substituting, the temperature of the device at the end of the process is determined to be

$$(25\text{ J/s})(5\times 60\text{ s}) = (0.020\text{ kg})(850\text{ J/kg.°C})(T_2 - 25)\text{°C} \;\rightarrow\; T_2 = \mathbf{466°C} \quad \text{(without the heat sink)}$$

Case 2 When a heat sink is attached, the energy balance can be expressed as

$$W_{\text{e,in}} = \Delta U_{\text{device}} + \Delta U_{\text{heat sink}}$$

$$\dot{W}_{\text{e,in}}\Delta t = mc(T_2 - T_1)_{\text{device}} + mc(T_2 - T_1)_{\text{heat sink}}$$

Substituting, the temperature of the device-heat sink combination is determined to be

$$(25\text{ J/s})(5\times 60\text{ s}) = (0.020\text{ kg})(850\text{ J/kg.°C})(T_2 - 25)\text{°C} + (0.500\text{ kg})(902\text{ J/kg.°C})(T_2 - 25)\text{°C}$$

$$T_2 = \mathbf{41.0°C} \quad \text{(with heat sink)}$$

Discussion These are the maximum temperatures. In reality, the temperatures will be lower because of the heat losses to the surroundings.

PROPRIETARY MATERIAL. © 2011 The McGraw-Hill Companies, Inc. Limited distribution permitted only to teachers and educators for course preparation. If you are a student using this Manual, you are using it without permission.

www.20file.org

4-95 Problem 4-94 is reconsidered. The effect of the mass of the heat sink on the maximum device temperature as the mass of heat sink varies from 0 kg to 1 kg is to be investigated. The maximum temperature is to be plotted against the mass of heat sink.

Analysis The problem is solved using EES, and the solution is given below.

```
"Knowns:"
"T_1 is the maximum temperature of the device"
Q_dot_out = 25 [W]
m_device=20 [g]
Cp_device=850 [J/kg-C]
A=5 [cm^2]
DELTAt=5 [min]
T_amb=25 [C]
{m_sink=0.5 [kg]}
"Cp_al taken from Table A-3(b) at 300K"
Cp_al=0.902 [kJ/kg-C]
T_2=T_amb

"Solution:"
"The device without the heat sink is considered to be a closed system."
"Conservation of Energy for the closed system:"
"E_dot_in - E_dot_out = DELTAE_dot,  we neglect DELTA KE and DELTA PE for the system, the device."
E_dot_in - E_dot_out = DELTAE_dot
E_dot_in =0
E_dot_out = Q_dot_out
"Use the solid material approximation to find the energy change of the device."
DELTAE_dot= m_device*convert(g,kg)*Cp_device*(T_2-T_1_device)/(DELTAt*convert(min,s))
"The device with the heat sink is considered to be a closed system."
"Conservation of Energy for the closed system:"
"E_dot_in - E_dot_out = DELTAE_dot,  we neglect DELTA KE and DELTA PE for the device with the heat sink."
E_dot_in - E_dot_out = DELTAE_dot_combined
"Use the solid material approximation to find the energy change of the device."
DELTAE_dot_combined= (m_device*convert(g,kg)*Cp_device*(T_2-T_1_device&sink)+m_sink*Cp_al*(T_2-
T_1_device&sink)*convert(kJ,J))/(DELTAt*convert(min,s))
```

m_{sink} [kg]	$T_{1,device\&sink}$ [C]
0	466.2
0.1	94.96
0.2	62.99
0.3	51.08
0.4	44.85
0.5	41.03
0.6	38.44
0.7	36.57
0.8	35.15
0.9	34.05
1	33.16

PROPRIETARY MATERIAL. © 2011 The McGraw-Hill Companies, Inc. Limited distribution permitted only to teachers and educators for course preparation. If you are a student using this Manual, you are using it without permission.

www.20file.org

4-96 The face of a person is slapped. For the specified temperature rise of the affected part, the impact velocity of the hand is to be determined.

Assumptions **1** The hand is brought to a complete stop after the impact. **2** The face takes the blow without significant movement. **3** No heat is transferred from the affected area to the surroundings, and thus the process is adiabatic. **4** No work is done on or by the system. **5** The potential energy change is zero, $\Delta PE = 0$ and $\Delta E = \Delta U + \Delta KE$.

Analysis We analyze this incident in a professional manner without involving any emotions. First, we identify the system, draw a sketch of it, and state our observations about the specifics of the problem. We take the hand and the affected portion of the face as the *system*. This is a *closed system* since it involves a fixed amount of mass (no mass transfer). We observe that the kinetic energy of the hand decreases during the process, as evidenced by a decrease in velocity from initial value to zero, while the internal energy of the affected area increases, as evidenced by an increase in the temperature. There seems to be no significant energy transfer between the system and its surroundings during this process. Under the stated assumptions and observations, the energy balance on the system can be expressed as

$$\underbrace{E_{in} - E_{out}}_{\substack{\text{Net energy transfer}\\ \text{by heat, work, and mass}}} = \underbrace{\Delta E_{system}}_{\substack{\text{Change in internal, kinetic,}\\ \text{potential, etc. energies}}}$$

$$0 = \Delta U_{\text{affected tissue}} + \Delta KE_{\text{hand}}$$

$$0 = (mc\Delta T)_{\text{affected tissue}} + [m(0 - V^2)/2]_{\text{hand}}$$

That is, the decrease in the kinetic energy of the hand must be equal to the increase in the internal energy of the affected area. Solving for the velocity and substituting the given quantities, the impact velocity of the hand is determined to be

$$V_{\text{hand}} = \sqrt{\frac{2(mc\Delta T)_{\text{affected tissue}}}{m_{\text{hand}}}}$$

$$V_{\text{hand}} = \sqrt{\frac{2(0.15\text{ kg})(3.8\text{ kJ/kg}\cdot°\text{C})(1.8°\text{C})}{1.2\text{ kg}}\left(\frac{1000\text{ m}^2/\text{s}^2}{1\text{ kJ/kg})}\right)}$$

$$= \mathbf{41.4\ m/s}\ (\text{or } 149\text{ km/h})$$

Discussion Reconstruction of events such as this by making appropriate assumptions are commonly used in forensic engineering.

PROPRIETARY MATERIAL. © 2011 The McGraw-Hill Companies, Inc. Limited distribution permitted only to teachers and educators for course preparation. If you are a student using this Manual, you are using it without permission.

www.20file.org

Special Topic: Biological Systems

4-97C Metabolism refers to the chemical activity in the cells associated with the burning of foods. The basal metabolic rate is the metabolism rate of a resting person, which is 84 W for an average man.

4-98C The food we eat is not entirely metabolized in the human body. The fraction of metabolizable energy contents are 95.5% for carbohydrates, 77.5% for proteins, and 97.7% for fats. Therefore, the metabolizable energy content of a food is not the same as the energy released when it is burned in a bomb calorimeter.

4-99C Yes. Each body rejects the heat generated during metabolism, and thus serves as a heat source. For an average adult male it ranges from 84 W at rest to over 1000 W during heavy physical activity. Classrooms are designed for a large number of occupants, and thus the total heat dissipated by the occupants must be considered in the design of heating and cooling systems of classrooms.

4-100C 1 kg of natural fat contains almost 8 times the metabolizable energy of 1 kg of natural carbohydrates. Therefore, a person who fills his stomach with carbohydrates will satisfy his hunger without consuming too many calories.

4-101 Six people are fast dancing in a room, and there is a resistance heater in another identical room. The room that will heat up faster is to be determined.

Assumptions **1** The rooms are identical in every other aspect. **2** Half of the heat dissipated by people is in sensible form. **3** The people are of average size.

Properties An average fast dancing person dissipates 600 Cal/h of energy (sensible and latent) (Table 4-2).

Analysis Three couples will dissipate

$$E = (6 \text{ persons})(600 \text{ Cal/h.person})(4.1868 \text{ kJ/Cal}) = 15{,}072 \text{ kJ/h} = 4190 \text{ W}$$

of energy. (About half of this is sensible heat). Therefore, the room with the **people dancing** will warm up much faster than the room with a 2-kW resistance heater.

PROPRIETARY MATERIAL. © 2011 The McGraw-Hill Companies, Inc. Limited distribution permitted only to teachers and educators for course preparation. If you are a student using this Manual, you are using it without permission.

www.20file.org

4-102 Two men are identical except one jogs for 30 min while the other watches TV. The weight difference between these two people in one month is to be determined.

Assumptions The two people have identical metabolism rates, and are identical in every other aspect.

Properties An average 68-kg person consumes 540 Cal/h while jogging, and 72 Cal/h while watching TV (Table 4-2).

Analysis An 80-kg person who jogs 0.5 h a day will have jogged a total of 15 h a month, and will consume

$$\Delta E_{\text{consumed}} = [(540-72)\ \text{Cal/h}](15\ \text{h})\left(\frac{4.1868\ \text{kJ}}{1\ \text{Cal}}\right)\left(\frac{80\ \text{kg}}{68\ \text{kg}}\right) = 34{,}578\ \text{kJ}$$

more calories than the person watching TV. The metabolizable energy content of 1 kg of fat is 33,100 kJ. Therefore, the weight difference between these two people in 1-month will be

$$\Delta m_{\text{fat}} = \frac{\Delta E_{\text{consumed}}}{\text{Energy content of fat}} = \frac{34{,}578\ \text{kJ}}{33{,}100\ \text{kJ/kg}} = \mathbf{1.045\ kg}$$

4-103 A bicycling woman is to meet her entire energy needs by eating 30-g candy bars. The number of candy bars she needs to eat to bicycle for 1-h is to be determined.

Assumptions The woman meets her entire calorie needs from candy bars while bicycling.

Properties An average 68-kg person consumes 639 Cal/h while bicycling, and the energy content of a 20-g candy bar is 105 Cal (Tables 4-1 and 4-2).

Analysis Noting that a 20-g candy bar contains 105 Calories of metabolizable energy, a 30-g candy bar will contain

$$E_{\text{candy}} = (105\ \text{Cal})\left(\frac{30\ \text{g}}{20\ \text{g}}\right) = 157.5\ \text{Cal}$$

of energy. If this woman is to meet her entire energy needs by eating 30-g candy bars, she will need to eat

$$N_{\text{candy}} = \frac{639\text{Cal/h}}{157.5\text{Cal}} \cong \mathbf{4\,candybars/h}$$

PROPRIETARY MATERIAL. © 2011 The McGraw-Hill Companies, Inc. Limited distribution permitted only to teachers and educators for course preparation. If you are a student using this Manual, you are using it without permission.

www.20file.org

4-104 A 75-kg man eats 1-L of ice cream. The length of time this man needs to jog to burn off these calories is to be determined.

Assumptions The man meets his entire calorie needs from the ice cream while jogging.

Properties An average 68-kg person consumes 540 Cal/h while jogging, and the energy content of a 100-ml of ice cream is 110 Cal (Tables 4-1 and 4-2).

Analysis The rate of energy consumption of a 55-kg person while jogging is

$$\dot{E}_{\text{consumed}} = (540 \text{ Cal/h})\left(\frac{75 \text{ kg}}{68 \text{ kg}}\right) = 596 \text{ Cal/h}$$

Noting that a 100-ml serving of ice cream has 110 Cal of metabolizable energy, a 1-liter box of ice cream will have 1100 Calories. Therefore, it will take

$$\Delta t = \frac{1100 \text{ Cal}}{596 \text{ Cal/h}} = \mathbf{1.85\ h}$$

of jogging to burn off the calories from the ice cream.

4-105 A man with 20-kg of body fat goes on a hunger strike. The number of days this man can survive on the body fat alone is to be determined.

Assumptions **1** The person is an average male who remains in resting position at all times. **2** The man meets his entire calorie needs from the body fat alone.

Properties The metabolizable energy content of fat is 33,100 Cal/kg. An average resting person burns calories at a rate of 72 Cal/h (Table 4-2).

Analysis The metabolizable energy content of 20 kg of body fat is

$$E_{\text{fat}} = (33{,}100 \text{ kJ/kg})(20 \text{ kg}) = 662{,}000 \text{ kJ}$$

The person will consume

$$E_{\text{consumed}} = (72 \text{ Cal/h})(24 \text{ h})\left(\frac{4.1868 \text{ kJ}}{1 \text{ Cal}}\right) = 7235 \text{ kJ/day}$$

Therefore, this person can survive

$$\Delta t = \frac{662{,}000 \text{ kJ}}{7235 \text{ kJ / day}} = \mathbf{91.5\ days}$$

on his body fat alone. This result is not surprising since people are known to survive over 100 days without any food intake.

PROPRIETARY MATERIAL. © 2011 The McGraw-Hill Companies, Inc. Limited distribution permitted only to teachers and educators for course preparation. If you are a student using this Manual, you are using it without permission.

www.20file.org

4-106 Two 50-kg women are identical except one eats her baked potato with 4 teaspoons of butter while the other eats hers plain every evening. The weight difference between these two woman in one year is to be determined.

Assumptions **1** These two people have identical metabolism rates, and are identical in every other aspect. **2** All the calories from the butter are converted to body fat.

Properties The metabolizable energy content of 1 kg of body fat is 33,100 kJ. The metabolizable energy content of 1 teaspoon of butter is 35 Calories (Table 4-1).

Analysis A person who eats 4 teaspoons of butter a day will consume

$$E_{\text{consumed}} = (35\text{ Cal/teaspoon})(4\text{ teaspoons/day})\left(\frac{365\text{ days}}{1\text{ year}}\right) = 51{,}100\text{ Cal/year}$$

Therefore, the woman who eats her potato with butter will gain

$$m_{\text{fat}} = \frac{51{,}100\text{ Cal}}{33{,}100\text{ kJ/kg}}\left(\frac{4.1868\text{ kJ}}{1\text{ Cal}}\right) = \mathbf{6.5\text{ kg}}$$

of additional body fat that year.

4-107 A woman switches from 1-L of regular cola a day to diet cola and 2 slices of apple pie. It is to be determined if she is now consuming more or less calories.

Properties The metabolizable energy contents are 300 Cal for a slice of apple pie, 87 Cal for a 200-ml regular cola, and 0 for the diet drink (Table 4-3).

Analysis The energy contents of 2 slices of apple pie and 1-L of cola are

$$E_{\text{pie}} = 2\times(300\text{ Cal}) = 600\text{ Cal}$$
$$E_{\text{cola}} = 5\times(87\text{ Cal}) = 435\text{ Cal}$$

Therefore, the woman is now consuming **more calories**.

4-108 A person drinks a 12-oz beer, and then exercises on a treadmill. The time it will take to burn the calories from a 12-oz can of regular and light beer are to be determined.

Assumptions The drinks are completely metabolized by the body.

Properties The metabolizable energy contents of regular and light beer are 150 and 100 Cal, respectively. Exercising on a treadmill burns calories at an average rate of 700 Cal/h (given).

Analysis The exercising time it will take to burn off beer calories is determined directly from

(*a*) Regular beer: $$\Delta t_{\text{regular beer}} = \frac{150\text{ Cal}}{700\text{ Cal/h}} = 0.214\text{ h} = \mathbf{12.9\text{ min}}$$

(*b*) Light beer: $$\Delta t_{\text{light beer}} = \frac{100\text{ Cal}}{700\text{ Cal/h}} = 0.143\text{ h} = \mathbf{8.6\text{ min}}$$

PROPRIETARY MATERIAL. © 2011 The McGraw-Hill Companies, Inc. Limited distribution permitted only to teachers and educators for course preparation. If you are a student using this Manual, you are using it without permission.

www.20file.org

4-109 A man and a woman have lunch at Burger King, and then shovel snow. The shoveling time it will take to burn off the lunch calories is to be determined for both.

Assumptions The food intake during lunch is completely metabolized by the body.

Properties The metabolizable energy contents of different foods are as given in the problem statement. Shoveling snow burns calories at a rate of 360 Cal/h for the woman and 480 Cal/h for the man (given).

Analysis The total calories consumed during lunch and the time it will take to burn them are determined for both the man and woman as follows:

*Man***:** Lunch calories = 720+400+225 = 1345 Cal.

$$\text{Shoveling time: } \Delta t_{\text{shoveling, man}} = \frac{1345 \text{ Cal}}{480 \text{ Cal/h}} = \mathbf{2.80\ h}$$

*Woman***:** Lunch calories = 330+400+0 = 730 Cal.

$$\text{Shoveling time: } \Delta t_{\text{shoveling, woman}} = \frac{730 \text{ Cal}}{360 \text{ Cal/h}} = \mathbf{2.03\ h}$$

4-110 Two friends have identical metabolic rates and lead identical lives, except they have different lunches. The weight difference between these two friends in a year is to be determined.

Assumptions **1** The diet and exercise habits of the people remain the same other than the lunch menus. **2** All the excess calories from the lunch are converted to body fat.

Properties The metabolizable energy content of body fat is 33,100 Cal/kg (text). The metabolizable energy contents of different foods are given in problem statement.

Analysis The person who has the double whopper sandwich consumes 1600 – 800 = 800 Cal more every day. The difference in calories consumed per year becomes

Calorie consumption difference = (800 Cal/day)(365 days/year) = 292,000 Cal/year

Therefore, assuming all the excess calories to be converted to body fat, the weight difference between the two persons after 1 year will be

$$\text{Weight difference} = \frac{\text{Calorie intake difference}}{\text{Enegy content of fat}} = \frac{\Delta E_{\text{intake}}}{e_{\text{fat}}} = \frac{292{,}000 \text{ Cal/yr}}{33{,}100 \text{ kJ/kg}}\left(\frac{4.1868 \text{ kJ}}{1 \text{ Cal}}\right) = \mathbf{36.9\ kg/yr}$$

or about 80 pounds of body fat per year.

PROPRIETARY MATERIAL. © 2011 The McGraw-Hill Companies, Inc. Limited distribution permitted only to teachers and educators for course preparation. If you are a student using this Manual, you are using it without permission.

www.20file.org

4-111E A person eats dinner at a fast-food restaurant. The time it will take for this person to burn off the dinner calories by climbing stairs is to be determined.

Assumptions The food intake from dinner is completely metabolized by the body.

Properties The metabolizable energy contents are 270 Cal for regular roast beef, 410 Cal for big roast beef, and 150 Cal for the drink. Climbing stairs burns calories at a rate of 400 Cal/h (given).

Analysis The total calories consumed during dinner and the time it will take to burn them by climbing stairs are determined to be

Dinner calories = 270+410+150 = 830 Cal.

Stair climbing time: $\Delta t = \dfrac{830\text{ Cal}}{400\text{ Cal/h}} = \mathbf{2.08\ h}$

4-112 Three people have different lunches. The person who consumed the most calories from lunch is to be determined.

Properties The metabolizable energy contents of different foods are 530 Cal for the Big Mac, 640 Cal for the whopper, 350 Cal for french fries, and 5 Cal for each olive (given).

Analysis The total calories consumed by each person during lunch are:

Person 1**:** Lunch calories = 530 Cal

Person 2**:** Lunch calories = **640 Cal**

Person 3**:** Lunch calories = 350+5×50 = 600 Cal

Therefore, the person with the Whopper will consume the most calories.

4-113 A 100-kg man decides to lose 10 kg by exercising without reducing his calorie intake. The number of days it will take for this man to lose 10 kg is to be determined.

Assumptions **1** The diet and exercise habits of the person remain the same other than the new daily exercise program. **2** The entire calorie deficiency is met by burning body fat.

Properties The metabolizable energy content of body fat is 33,100 Cal/kg (text).

Analysis The energy consumed by an average 68-kg adult during fast-swimming, fast dancing, jogging, biking, and relaxing are 860, 600, 540, 639, and 72 Cal/h, respectively (Table 4-2). The daily energy consumption of this 100-kg man is

$$\left[(860+600+540+639\text{ Cal/h})(1\text{h})+(72\text{ Cal/h})(23\text{ h})\right]\left(\frac{100\text{ kg}}{68\text{ kg}}\right)=6316\text{ Cal}$$

Therefore, this person burns 6316-4000 = 2316 more Calories than he takes in, which corresponds to

$$m_{\text{fat}}=\frac{2316\text{ Cal}}{33{,}100\text{ kJ/kg}}\left(\frac{4.1868\text{ kJ}}{1\text{ Cal}}\right)=0.293\text{ kg}$$

of body fat per day. Thus it will take only

$$\Delta t=\frac{10\text{ kg}}{0.293\text{ kg}}=\mathbf{34.1\ days}$$

for this man to lose 10 kg.

PROPRIETARY MATERIAL. © 2011 The McGraw-Hill Companies, Inc. Limited distribution permitted only to teachers and educators for course preparation. If you are a student using this Manual, you are using it without permission.

www.20file.org

4-114 The effect of supersizing in fast food restaurants on monthly weight gain is to be determined for a given case.

Properties The metabolizable energy content of 1 kg of body fat is 33,100 kJ.

Analysis The increase in the body fat mass due to extra 1000 calories is

$$m_{\text{fat}} = \frac{1000\ \text{Cal/day}}{33{,}100\ \text{kJ/kg}}\left(\frac{4.1868\ \text{kJ}}{1\ \text{Cal}}\right)(30\ \text{days/month}) = \mathbf{3.79\ kg/month}$$

4-115E The range of healthy weight for adults is usually expressed in terms of the *body mass index* (BMI) in SI units as $\text{BMI} = \frac{W(\text{kg})}{H^2(\text{m}^2)}$. This formula is to be converted to English units such that the weight is in pounds and the height in inches.

Analysis Noting that 1 kg = 2.2 lbm and 1 m =39.37 in, the weight in lbm must be divided by 2.2 to convert it to kg, and the height in inches must be divided by 39.37 to convert it to m before inserting them into the formula. Therefore,

$$\text{BMI} = \frac{W(\text{kg})}{H^2(\text{m}^2)} = \frac{W(\text{lbm})/2.2}{H^2(\text{in}^2)/(39.37)^2} = 705\frac{W(\text{lbm})}{H^2(\text{in}^2)}$$

Every person can calculate their own BMI using either SI or English units, and determine if it is in the healthy range.

PROPRIETARY MATERIAL. © 2011 The McGraw-Hill Companies, Inc. Limited distribution permitted only to teachers and educators for course preparation. If you are a student using this Manual, you are using it without permission.

www.20file.org

4-116 A person changes his/her diet to lose weight. The time it will take for the body mass index (BMI) of the person to drop from 30 to 20 is to be determined.

Assumptions The deficit in the calori intake is made up by burning body fat.

Properties The metabolizable energy contents are 350 Cal for a slice of pizza and 87 Cal for a 200-ml regular cola. The metabolizable energy content of 1 kg of body fat is 33,100 kJ.

Analysis The lunch calories before the diet is

$$E_{\text{old}} = 3 \times e_{\text{pizza}} + 2 \times e_{\text{coke}} = 3 \times (350\text{ Cal}) + 2 \times (87\text{ Cal}) = 1224\text{ Cal}$$

The lunch calories after the diet is

$$E_{\text{old}} = 2 \times e_{\text{pizza}} + 1 \times e_{\text{coke}} = 2 \times (350\text{ Cal}) + 1 \times (87\text{ Cal}) = 787\text{ Cal}$$

The calorie reduction is

$$E_{\text{reduction}} = 1224 - 787 = 437\text{ Cal}$$

The corresponding reduction in the body fat mass is

$$m_{\text{fat}} = \frac{437\text{ Cal}}{33{,}100\text{ kJ/kg}}\left(\frac{4.1868\text{ kJ}}{1\text{ Cal}}\right) = 0.05528\text{ kg}$$

The weight of the person before and after the diet is

$$W_1 = \text{BMI}_1 \times h^2{}_{\text{pizza}} = 30 \times (1.6\text{ m})^2 = 76.8\text{ kg}$$
$$W_2 = \text{BMI}_2 \times h^2{}_{\text{pizza}} = 20 \times (1.6\text{ m})^2 = 51.2\text{ kg}$$

Then it will take

$$\text{Time} = \frac{W_1 - W_2}{m_{\text{fat}}} = \frac{(76.8 - 51.2)\text{ kg}}{0.05528\text{ kg/day}} = \textbf{463 days}$$

for the BMI of this person to drop to 20.

PROPRIETARY MATERIAL. © 2011 The McGraw-Hill Companies, Inc. Limited distribution permitted only to teachers and educators for course preparation. If you are a student using this Manual, you are using it without permission.

www.20file.org

Review Problems

4-117 During a phase change, a constant pressure process becomes a constant temperature process. Hence,

$$c_p = \left.\frac{\partial h}{\partial T}\right|_T = \frac{\text{finite}}{0} = \text{infinite}$$

and the specific heat at constant pressure has no meaning. The specific heat at constant volume does have a meaning since

$$c_v = \left.\frac{\partial u}{\partial T}\right|_v = \frac{\text{finite}}{\text{finite}} = \text{finite}$$

4-118 Nitrogen is heated to experience a specified temperature change. The heat transfer is to be determined for two cases.

Assumptions **1** Nitrogen is an ideal gas since it is at a high temperature and probably low pressure relative to its critical point values of 126.2 K and 3.39 MPa. **2** The kinetic and potential energy changes are negligible, $\Delta ke \cong \Delta pe \cong 0$. **3** Constant specific heats can be used for nitrogen.

Properties The specific heats of nitrogen at the average temperature of (20+250)/2=135°C=408 K are c_p = 1.045 kJ/kg·K and c_v = 0.748 kJ/kg·K (Table A-2*b*).

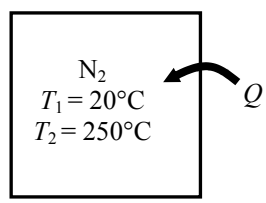

Analysis We take the nitrogen as the system. This is a *closed system* since no mass crosses the boundaries of the system. The energy balance for a constant-volume process can be expressed as

$$\underbrace{E_{\text{in}} - E_{\text{out}}}_{\substack{\text{Net energy transfer}\\ \text{by heat, work, and mass}}} = \underbrace{\Delta E_{\text{system}}}_{\substack{\text{Change in internal, kinetic,}\\ \text{potential, etc. energies}}}$$

$$Q_{\text{in}} = \Delta U = mc_v(T_2 - T_1)$$

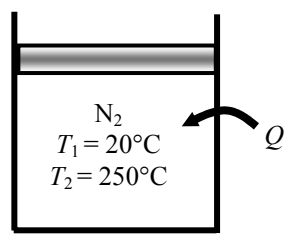

The energy balance during a constant-pressure process (such as in a piston-cylinder device) can be expressed as

$$\underbrace{E_{\text{in}} - E_{\text{out}}}_{\substack{\text{Net energy transfer}\\ \text{by heat, work, and mass}}} = \underbrace{\Delta E_{\text{system}}}_{\substack{\text{Change in internal, kinetic,}\\ \text{potential, etc. energies}}}$$

$$Q_{\text{in}} - W_{b,\text{out}} = \Delta U$$

$$Q_{\text{in}} = W_{b,\text{out}} + \Delta U$$

$$Q_{\text{in}} = \Delta H = mc_p(T_2 - T_1)$$

since $\Delta U + W_b = \Delta H$ during a constant pressure quasi-equilibrium process. Substituting for both cases,

$$Q_{\text{in},\,v=\text{const}} = mc_v(T_2 - T_1) = (10\text{ kg})(0.748\text{ kJ/kg}\cdot\text{K})(250-20)\text{K} = \mathbf{1720\,kJ}$$

$$Q_{\text{in},\,P=\text{const}} = mc_p(T_2 - T_1) = (10\text{ kg})(1.045\text{ kJ/kg}\cdot\text{K})(250-20)\text{K} = \mathbf{2404\ kJ}$$

PROPRIETARY MATERIAL. © 2011 The McGraw-Hill Companies, Inc. Limited distribution permitted only to teachers and educators for course preparation. If you are a student using this Manual, you are using it without permission.

www.20file.org

4-119 A classroom has 40 students, each dissipating 84 W of sensible heat. It is to be determined if it is necessary to turn the heater on in the room to avoid cooling of the room.

Properties Each person is said to be losing sensible heat to the room air at a rate of 84 W.

Analysis We take the room is losing heat to the outdoors at a rate of

$$\dot{Q}_{\text{loss}} = (12{,}000 \text{ kJ/h})\left(\frac{1 \text{ h}}{3600 \text{ s}}\right) = 3.33 \text{ kW}$$

The rate of sensible heat gain from the students is

$$\dot{Q}_{\text{gain}} = (84 \text{ W/student})(40 \text{ students}) = 3360 \text{ W} = 3.36 \text{ kW}$$

which is greater than the rate of heat loss from the room. Therefore, it is **not necessary** to turn the heater.

4-120E An insulated rigid vessel contains air. A paddle wheel supplies work to the air. The work supplied and final temperature are to be determined.

Assumptions **1** Air is an ideal gas since it is at a high temperature and low pressure relative to its critical point values of 238.5 R and 547 psia. **2** The kinetic and potential energy changes are negligible, $\Delta ke \cong \Delta pe \cong 0$. **3** Constant specific heats can be used for air.

Properties The specific heats of air at room temperature are c_p = 0.240 Btu/lbm·R and c_v = 0.171 Btu/lbm·R (Table A-2E*a*).

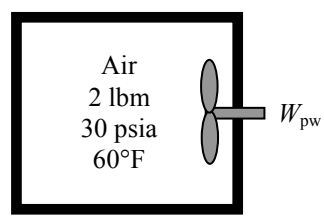

Analysis We take the air as the system. This is a *closed system* since no mass crosses the boundaries of the system. The energy balance for this system can be expressed as

$$\underbrace{E_{\text{in}} - E_{\text{out}}}_{\substack{\text{Net energy transfer}\\ \text{by heat, work, and mass}}} = \underbrace{\Delta E_{\text{system}}}_{\substack{\text{Change in internal, kinetic,}\\ \text{potential, etc. energies}}}$$

$$W_{\text{pw,in}} = \Delta U = mc_v(T_2 - T_1)$$

As the specific volume remains constant during this process, the ideal gas equation gives

$$T_2 = T_1\frac{P_2}{P_1} = (520 \text{ R})\frac{40 \text{ psia}}{30 \text{ psia}} = 693.3 \text{ R} = \mathbf{233.3°F}$$

Substituting,

$$W_{\text{pw,in}} = mc_v(T_2 - T_1) = (2 \text{ lbm})(0.171 \text{ Btu/lbm}\cdot\text{R})(693.3 - 520)\text{R} = \mathbf{59.3\ Btu}$$

PROPRIETARY MATERIAL. © 2011 The McGraw-Hill Companies, Inc. Limited distribution permitted only to teachers and educators for course preparation. If you are a student using this Manual, you are using it without permission.

www.20file.org

4-121

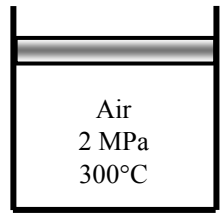

Air at a given state is expanded polytropically in a piston-cylinder device to a specified pressure. The final temperature is to be determined.

Analysis The polytropic relations for an ideal gas give

$$T_2 = T_1\left(\frac{P_2}{P_1}\right)^{n-1/n} = (300+273\text{ K})\left(\frac{80\text{ kPa}}{2000\text{ kPa}}\right)^{0.5/1.5} = \mathbf{196\ K = -77°C}$$

4-122

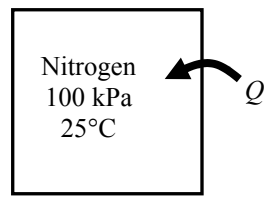

Nitrogen in a rigid vessel is heated. The work done and heat transfer are to be determined.

Assumptions **1** Nitrogen is an ideal gas since it is at a high temperature and low pressure relative to its critical point values of 126.2 K and 3.39 MPa. **2** The kinetic and potential energy changes are negligible, $\Delta ke \cong \Delta pe \cong 0$. **3** Constant specific heats at room temperature can be used for nitrogen.

Properties For nitrogen, c_v = 0.743 kJ/kg·K at room temperature (Table A-2*a*).

Analysis We take the nitrogen as the system. This is a *closed system* since no mass crosses the boundaries of the system. The energy balance for this system can be expressed as

$$\underbrace{E_{in} - E_{out}}_{\substack{\text{Net energy transfer}\\ \text{by heat, work, and mass}}} = \underbrace{\Delta E_{system}}_{\substack{\text{Change in internal, kinetic,}\\ \text{potential, etc. energies}}}$$

$$Q_{in} = \Delta U = mc_v(T_2 - T_1)$$

There is no work done since the vessel is rigid:

$$w = \mathbf{0\ kJ/kg}$$

Since the specific volume is constant during the process, the final temperature is determined from ideal gas equation to be

$$T_2 = T_1\frac{P_2}{P_1} = (298\text{ K})\frac{300\text{ kPa}}{100\text{ psia}} = 894\text{ K}$$

Substituting,

$$q_{in} = c_v(T_1 - T_2) = (0.743\text{ kJ/kg}\cdot\text{K})(894-298)\text{K} = \mathbf{442.8\ kJ/kg}$$

PROPRIETARY MATERIAL. © 2011 The McGraw-Hill Companies, Inc. Limited distribution permitted only to teachers and educators for course preparation. If you are a student using this Manual, you are using it without permission.

www.20file.org

4-123 A well-insulated rigid vessel contains saturated liquid water. Electrical work is done on water. The final temperature is to be determined.

Assumptions **1** The tank is stationary and thus the kinetic and potential energy changes are zero. **2** The thermal energy stored in the tank itself is negligible.

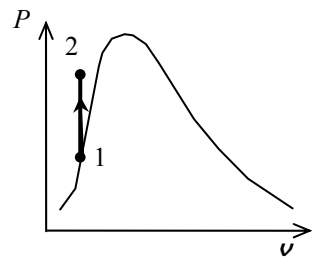

Analysis We take the contents of the tank as the system. This is a closed system since no mass enters or leaves. The energy balance for this stationary closed system can be expressed as

$$\underbrace{E_{\text{in}} - E_{\text{out}}}_{\substack{\text{Net energy transfer}\\ \text{by heat, work, and mass}}} = \underbrace{\Delta E_{\text{system}}}_{\substack{\text{Change in internal, kinetic,}\\ \text{potential, etc. energies}}}$$

$$W_{e,\text{in}} = \Delta U = m(u_2 - u_1)$$

The amount of electrical work added during 30 minutes period is

$$W_{\text{e,in}} = \mathbf{V}I\Delta t = (50\text{ V})(10\text{ A})(30\times 60\text{ s})\left(\frac{1\text{ W}}{1\text{ VA}}\right) = 900{,}000\text{ J} = 900\text{ kJ}$$

The properties at the initial state are (Table A-4)

$$u_1 = u_{f\,@40°\text{C}} = 167.53\text{ kJ/kg}$$

$$v_1 = v_{f\,@40°\text{C}} = 0.001008\text{ m}^3/\text{kg}..$$

Substituting,

$$W_{e,\text{in}} = m(u_2 - u_1) \longrightarrow u_2 = u_1 + \frac{W_{e,\text{in}}}{m} = 167.53\text{ kJ/kg} + \frac{900\text{ kJ}}{3\text{ kg}} = 467.53\text{ kJ/kg}$$

The final state is compressed liquid. Noting that the specific volume is constant during the process, the final temperature is determined using EES to be

$$\left.\begin{aligned} u_2 &= 467.53\text{ kJ/kg} \\ v_2 &= v_1 = 0.001008\text{ m}^3/\text{kg} \end{aligned}\right\} T_2 = \mathbf{118.9°C} \quad \text{(from EES)}$$

Discussion We cannot find this temperature directly from steam tables at the end of the book. Approximating the final compressed liquid state as saturated liquid at the given internal energy, the final temperature is determined from Table A-4 to be

$$T_2 \cong T_{\text{sat@}\,u=467.53\text{ kJ/kg}} = 111.5°\text{C}$$

Note that this approximation resulted in an answer, which is not very close to the exact answer determined using EES.

PROPRIETARY MATERIAL. © 2011 The McGraw-Hill Companies, Inc. Limited distribution permitted only to teachers and educators for course preparation. If you are a student using this Manual, you are using it without permission.

www.20file.org

4-124 The boundary work expression during a polytropic process of an ideal gas is to be derived.

Assumptions The process is quasi-equilibrium.

Analysis For a polytropic process,

$$P_1 v_1^n = P_2 v_2^n = \text{Constant}$$

Substituting this into the boundary work expression gives

$$\begin{aligned} w_{b,\text{out}} &= \int_1^2 P dv = P_1 v_1^n \int_1^2 v^{-n} dv = \frac{P_1 v_1}{1-n}(v_2^{1-n} - v_1^{1-n}) \\ &= \frac{P_1}{1-n}\left(\frac{v_2}{v_2^n} v_1^n - \frac{v_1}{v_1^n} v_1^n\right) \\ &= \frac{P_1 v_1}{1-n}(v_2^{1-n} v_1^{n-1} - 1) \\ &= \frac{RT_1}{1-n}\left[\left(\frac{v_2}{v_1}\right)^{1-n} - 1\right] \end{aligned}$$

When the specific volume ratio is eliminated with the expression for the constant,

$$w_{b,\text{out}} = \frac{RT_1}{1-n}\left[\left(\frac{P_2}{P_1}\right)^{(n-1)/n} - 1\right]$$

where $n \neq 1$

PROPRIETARY MATERIAL. © 2011 The McGraw-Hill Companies, Inc. Limited distribution permitted only to teachers and educators for course preparation. If you are a student using this Manual, you are using it without permission.

www.20file.org

4-125 A cylinder equipped with an external spring is initially filled with air at a specified state. Heat is transferred to the air, and both the temperature and pressure rise. The total boundary work done by the air, and the amount of work done against the spring are to be determined, and the process is to be shown on a P-V diagram.

Assumptions **1** The process is quasi-equilibrium. **2** The spring is a linear spring.

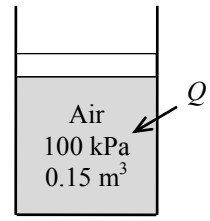

Analysis (*a*) The pressure of the gas changes linearly with volume during this process, and thus the process curve on a P-V diagram will be a straight line. Then the boundary work during this process is simply the area under the process curve, which is a trapezoidal. Thus,

$$W_{\text{b,out}} = \text{Area} = \frac{P_1 + P_2}{2}(V_2 - V_1)$$

$$= \frac{(100+800)\text{kPa}}{2}(0.45-0.15)\text{m}^3\left(\frac{1\text{ kJ}}{1\text{ kPa}\cdot\text{m}^3}\right)$$

$$= \mathbf{135\ kJ}$$

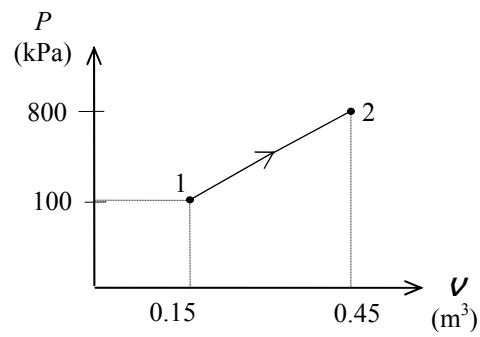

(*b*) If there were no spring, we would have a constant pressure process at P = 100 kPa. The work done during this process is

$$W_{\text{b,out,no spring}} = \int_1^2 P\,dV = P(V_2 - V_1)$$

$$= (100\text{ kPa})(0.45-0.15)\text{m}^3/\text{kg}\left(\frac{1\text{ kJ}}{1\text{ kPa}\cdot\text{m}^3}\right)$$

$$= 30\text{ kJ}$$

Thus,

$$W_{\text{spring}} = W_b - W_{\text{b,no spring}} = 135 - 30 = \mathbf{105\ kJ}$$

PROPRIETARY MATERIAL. © 2011 The McGraw-Hill Companies, Inc. Limited distribution permitted only to teachers and educators for course preparation. If you are a student using this Manual, you are using it without permission.

www.20file.org

4-126 A cylinder equipped with a set of stops for the piston is initially filled with saturated liquid-vapor mixture of water a specified pressure. Heat is transferred to the water until the volume increases by 20%. The initial and final temperature, the mass of the liquid when the piston starts moving, and the work done during the process are to be determined, and the process is to be shown on a *P-v* diagram.

Assumptions The process is quasi-equilibrium.

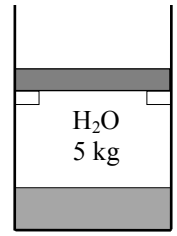

Analysis (*a*) Initially the system is a saturated mixture at 125 kPa pressure, and thus the initial temperature is

$$T_1 = T_{\text{sat@125 kPa}} = \mathbf{106.0°C}$$

The total initial volume is

$$V_1 = m_f v_f + m_g v_g = 2\times 0.001048 + 3\times 1.3750 = 4.127 \text{ m}^3$$

Then the total and specific volumes at the final state are

$$V_3 = 1.2V_1 = 1.2\times 4.127 = 4.953 \text{ m}^3$$

$$v_3 = \frac{V_3}{m} = \frac{4.953 \text{ m}^3}{5 \text{ kg}} = 0.9905 \text{ m}^3/\text{kg}$$

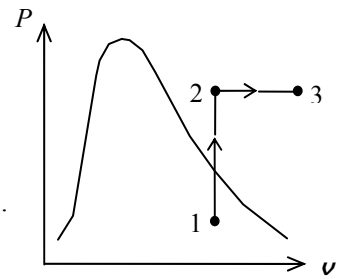

Thus,

$$\left.\begin{array}{l} P_3 = 300 \text{ kPa} \\ v_3 = 0.9905 \text{ m}^3/\text{kg} \end{array}\right\} T_3 = \mathbf{373.6°C}$$

(*b*) When the piston first starts moving, P_2 = 300 kPa and $V_2 = V_1 = 4.127$ m^3. The specific volume at this state is

$$v_2 = \frac{V_2}{m} = \frac{4.127 \text{ m}^3}{5 \text{ kg}} = 0.8254 \text{ m}^3/\text{kg}$$

which is greater than v_g = 0.60582 m^3/kg at 300 kPa. Thus **no liquid** is left in the cylinder when the piston starts moving.

(*c*) No work is done during process 1-2 since $V_1 = V_2$. The pressure remains constant during process 2-3 and the work done during this process is

$$W_b = \int_2^3 P dV = P_2(V_3 - V_2) = (300 \text{ kPa})(4.953 - 4.127)\text{m}^3\left(\frac{1 \text{ kJ}}{1 \text{ kPa}\cdot\text{m}^3}\right) = \mathbf{247.6 \text{ kJ}}$$

PROPRIETARY MATERIAL. © 2011 The McGraw-Hill Companies, Inc. Limited distribution permitted only to teachers and educators for course preparation. If you are a student using this Manual, you are using it without permission.

www.20file.org

4-127E A spherical balloon is initially filled with air at a specified state. The pressure inside is proportional to the square of the diameter. Heat is transferred to the air until the volume doubles. The work done is to be determined.

Assumptions **1** Air is an ideal gas. **2** The process is quasi-equilibrium.

Properties The gas constant of air is R = 0.06855 Btu/lbm.R (Table A-1E).

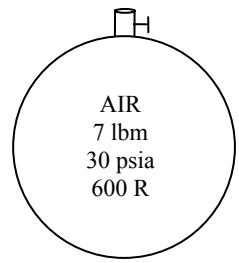

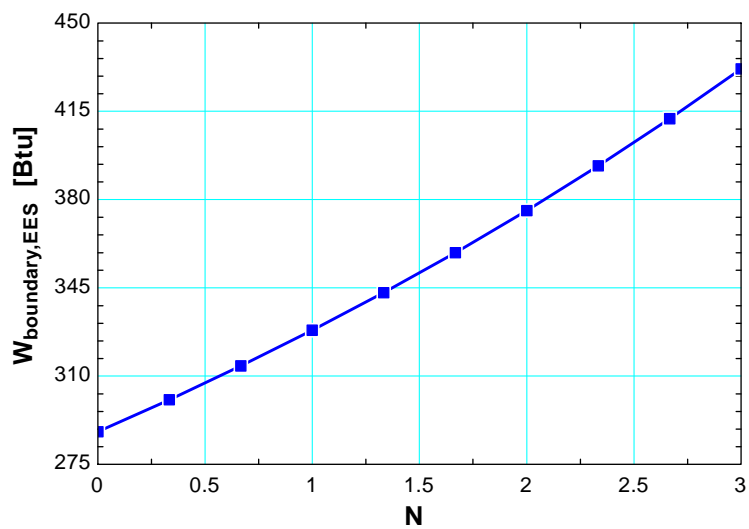

Analysis The dependence of pressure on volume can be expressed as

$$V = \frac{1}{6}\pi D^3 \longrightarrow D = \left(\frac{6V}{\pi}\right)^{1/3}$$

$$P \propto D^2 \longrightarrow P = kD^2 = k\left(\frac{6V}{\pi}\right)^{2/3}$$

or,

$$k\left(\frac{6}{\pi}\right)^{2/3} = P_1 V_1^{-2/3} = P_2 V_2^{-2/3}$$

Also,

$$\frac{P_2}{P_1} = \left(\frac{V_2}{V_1}\right)^{2/3} = 2^{2/3} = 1.587$$

and

$$\frac{P_1 V_1}{T_1} = \frac{P_2 V_2}{T_2} \longrightarrow T_2 = \frac{P_2 V_2}{P_1 V_1} T_1 = 1.587 \times 2 \times (600\text{ R}) = 1905\text{ R}$$

Thus,

$$W_b = \int_1^2 P dV = \int_1^2 k\left(\frac{6V}{\pi}\right)^{2/3} dV = \frac{3k}{5}\left(\frac{6}{\pi}\right)^{2/3}\left(V_2^{5/3} - V_1^{5/3}\right) = \frac{3}{5}(P_2 V_2 - P_1 V_1)$$

$$= \frac{3}{5} mR(T_2 - T_1) = \frac{3}{5}(7\text{ lbm})(0.06855\text{ Btu/lbm}\cdot\text{R})(1905 - 600)\text{R}$$

$$= \mathbf{376\ Btu}$$

PROPRIETARY MATERIAL. © 2011 The McGraw-Hill Companies, Inc. Limited distribution permitted only to teachers and educators for course preparation. If you are a student using this Manual, you are using it without permission.

www.20file.org

4-128E Problem 4-127E is reconsidered. Using the integration feature, the work done is to be determined and compared to the 'hand calculated' result.

Analysis The problem is solved using EES, and the solution is given below.

```
N=2
m=7 [lbm]
P_1=30 [psia]
T_1=600 [R]
V_2=2*V_1
R=R_u/molarmass(air)
R_u=1545 [ft-lbf/lbmol-R]
P_1*Convert(psia,lbf/ft^2)*V_1=m*R*T_1
V_1=4*pi*(D_1/2)^3/3
C=P_1/D_1^N
(D_1/D_2)^3=V_1/V_2
P_2=C*D_2^N
P_2*Convert(psia,lbf/ft^2)*V_2=m*R*T_2

P=C*D^N*Convert(psia,lbf/ft^2)
V=4*pi*(D/2)^3/3

W_boundary_EES=integral(P,V,V_1,V_2)*convert(ft-lbf,Btu)
W_boundary_HAND=pi*C/(2*(N+3))*(D_2^(N+3)-D_1^(N+3))*convert(ft-lbf,Btu)*convert(ft^2,in^2)
```

N	$W_{boundary}$ [Btu]
0	287.9
0.3333	300.6
0.6667	314
1	328.1
1.333	343.1
1.667	358.9
2	375.6
2.333	393.3
2.667	412
3	431.8

PROPRIETARY MATERIAL. © 2011 The McGraw-Hill Companies, Inc. Limited distribution permitted only to teachers and educators for course preparation. If you are a student using this Manual, you are using it without permission.

www.20file.org

4-129 A cylinder is initially filled with saturated R-134a vapor at a specified pressure. The refrigerant is heated both electrically and by heat transfer at constant pressure for 6 min. The electric current is to be determined, and the process is to be shown on a T-v diagram.

Assumptions **1** The cylinder is stationary and thus the kinetic and potential energy changes are negligible. **2** The thermal energy stored in the cylinder itself and the wires is negligible. **3** The compression or expansion process is quasi-equilibrium.

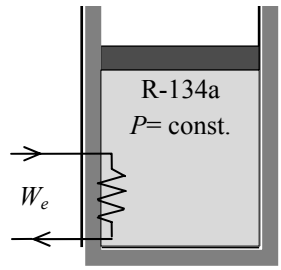

Analysis We take the contents of the cylinder as the system. This is a closed system since no mass enters or leaves. The energy balance for this stationary closed system can be expressed as

$$\underbrace{E_{\text{in}} - E_{\text{out}}}_{\substack{\text{Net energy transfer}\\ \text{by heat, work, and mass}}} = \underbrace{\Delta E_{\text{system}}}_{\substack{\text{Change in internal, kinetic,}\\ \text{potential, etc. energies}}}$$

$$Q_{\text{in}} + W_{\text{e,in}} - W_{b,out} = \Delta U \quad (\text{since } Q = \text{KE} = \text{PE} = 0)$$

$$Q_{\text{in}} + W_{\text{e,in}} = m(h_2 - h_1)$$

$$Q_{\text{in}} + (\text{V}I\Delta t) = m(h_2 - h_1)$$

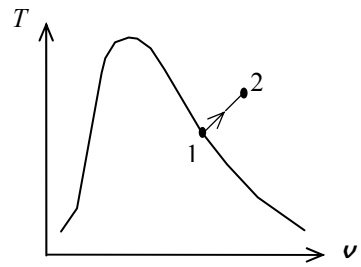

since $\Delta U + W_{\text{b}} = \Delta H$ during a constant pressure quasi-equilibrium process. The properties of R-134a are (Tables A-11 through A-13)

$$\left.\begin{array}{l} P_1 = 240 \text{ kPa} \\ \text{sat. vapor} \end{array}\right\} h_1 = h_{g@240\text{kPa}} = 247.28 \text{ kJ/kg}$$

$$\left.\begin{array}{l} P_2 = 240 \text{ kPa} \\ T_1 = 70°\text{C} \end{array}\right\} h_2 = 314.51 \text{ kJ/kg}$$

Substituting,

$$300{,}000 \text{ VAs} + (110 \text{ V})(I)(6 \times 60 \text{ s}) = (12 \text{ kg})(314.51 - 247.28)\text{kJ/kg}\left(\frac{1000 \text{ VA}}{1 \text{ kJ/s}}\right)$$

$$I = \mathbf{12.8\ A}$$

PROPRIETARY MATERIAL. © 2011 The McGraw-Hill Companies, Inc. Limited distribution permitted only to teachers and educators for course preparation. If you are a student using this Manual, you are using it without permission.

www.20file.org

4-130 Saturated water vapor contained in a spring-loaded piston-cylinder device is condensed until it is saturated liquid at a specified temperature. The heat transfer is to be determined.

Assumptions **1** The cylinder is stationary and thus the kinetic and potential energy changes are zero. **2** There are no work interactions involved other than the boundary work. **3** The thermal energy stored in the cylinder itself is negligible. **4** The compression or expansion process is quasi-equilibrium.

Analysis We take the contents of the cylinder as the system. This is a closed system since no mass enters or leaves. The energy balance for this stationary closed system can be expressed as

$$\underbrace{E_{\text{in}} - E_{\text{out}}}_{\substack{\text{Net energy transfer}\\ \text{by heat, work, and mass}}} = \underbrace{\Delta E_{\text{system}}}_{\substack{\text{Change in internal, kinetic,}\\ \text{potential, etc. energies}}}$$

$$W_{b,\text{in}} - Q_{\text{out}} = \Delta U = m(u_2 - u_1) \quad \text{(since KE = PE = 0)}$$

$$Q_{\text{out}} = W_{b,\text{in}} - m(u_2 - u_1)$$

$$q_{\text{out}} = w_{b,in} - (u_2 - u_1)$$

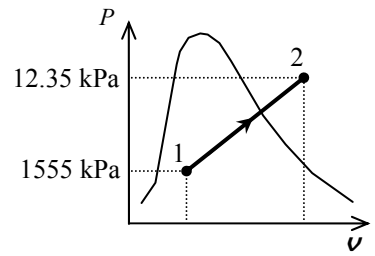

The properties at the initial and final states are (Table A-4),

$$P_1 = P_{\text{sat@200°C}} = 1555 \text{ kPa}$$

$$v_1 = v_{g@200°\text{C}} = 0.1272 \text{ m}^3/\text{kg}$$

$$u_1 = u_{g@200°\text{C}} = 2594.2 \text{ kJ/kg}$$

$$P_2 = P_{\text{sat@50°C}} = 12.35 \text{ kPa}$$

$$v_2 = v_{f@50°\text{C}} = 0.001012 \text{ m}^3/\text{kg}$$

$$u_2 = u_{f@50°\text{C}} = 209.33 \text{ kJ/kg}$$

Since this is a linear process, the work done is equal to the area under the process line 1-2:

$$w_{b,\text{out}} = \text{Area} = \frac{P_1 + P_2}{2}(v_2 - v_1)$$

$$= \frac{(1555 + 12.35)\text{kPa}}{2}(0.001012 - 0.1272 \text{ m}^3/\text{kg})\left(\frac{1 \text{ kJ}}{1 \text{ kPa} \cdot \text{m}^3}\right) = -98.9 \text{ kJ/kg}$$

Thus,

$$w_{b,\text{in}} = 98.9 \text{ kJ/kg}$$

Substituting into energy balance equation gives

$$q_{\text{out}} = w_{b,in} - (u_2 - u_1) = 98.9 \text{ kJ/kg} - (209.33 - 2594.2) \text{ kJ/kg} = \mathbf{2484 \text{ kJ/kg}}$$

PROPRIETARY MATERIAL. © 2011 The McGraw-Hill Companies, Inc. Limited distribution permitted only to teachers and educators for course preparation. If you are a student using this Manual, you are using it without permission.

www.20file.org

4-131 A cylinder is initially filled with helium gas at a specified state. Helium is compressed polytropically to a specified temperature and pressure. The heat transfer during the process is to be determined.

Assumptions **1** Helium is an ideal gas with constant specific heats. **2** The cylinder is stationary and thus the kinetic and potential energy changes are negligible. **3** The thermal energy stored in the cylinder itself is negligible. **4** The compression or expansion process is quasi-equilibrium.

Properties The gas constant of helium is R = 2.0769 kPa.m^3/kg.K (Table A-1). Also, c_v = 3.1156 kJ/kg.K (Table A-2).

Analysis The mass of helium and the exponent n are determined to be

$$m = \frac{P_1 V_1}{RT_1} = \frac{(150\text{ kPa})(0.5\text{ m}^3)}{(2.0769\text{ kPa}\cdot\text{m}^3/\text{kg}\cdot\text{K})(293\text{ K})} = 0.123\text{ kg}$$

$$\frac{P_1 V_1}{RT_1} = \frac{P_2 V_2}{RT_2} \longrightarrow V_2 = \frac{T_2 P_1}{T_1 P_2} V_1 = \frac{413\text{ K}}{293\text{ K}} \times \frac{150\text{ kPa}}{400\text{ kPa}} \times 0.5\text{ m}^3 = 0.264\text{ m}^3$$

$$P_2 V_2^n = P_1 V_1^n \longrightarrow \left(\frac{P_2}{P_1}\right) = \left(\frac{V_1}{V_2}\right)^n \longrightarrow \frac{400}{150} = \left(\frac{0.5}{0.264}\right)^n \longrightarrow n = 1.536$$

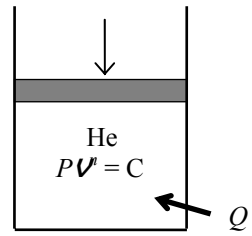

Then the boundary work for this polytropic process can be determined from

$$W_{b,in} = -\int_1^2 P\,dV = -\frac{P_2 V_2 - P_1 V_1}{1-n} = -\frac{mR(T_2 - T_1)}{1-n}$$

$$= -\frac{(0.123\text{ kg})(2.0769\text{ kJ/kg}\cdot\text{K})(413-293)\text{K}}{1-1.536} = 57.2\text{ kJ}$$

We take the contents of the cylinder as the system. This is a closed system since no mass enters or leaves. Taking the direction of heat transfer to be to the cylinder, the energy balance for this stationary closed system can be expressed as

$$\underbrace{E_{in} - E_{out}}_{\substack{\text{Net energy transfer}\\ \text{by heat, work, and mass}}} = \underbrace{\Delta E_{system}}_{\substack{\text{Change in internal, kinetic,}\\ \text{potential, etc. energies}}}$$

$$Q_{in} + W_{b,in} = \Delta U = m(u_2 - u_1)$$

$$Q_{in} = m(u_2 - u_1) - W_{b,in}$$

$$= mc_v(T_2 - T_1) - W_{b,in}$$

Substituting,

Q_{in} = (0.123 kg)(3.1156 kJ/kg·K)(413 - 293)K - (57.2 kJ) = **-11.2 kJ**

The negative sign indicates that heat is lost from the system.

PROPRIETARY MATERIAL. © 2011 The McGraw-Hill Companies, Inc. Limited distribution permitted only to teachers and educators for course preparation. If you are a student using this Manual, you are using it without permission.

www.20file.org

4-132 Nitrogen gas is expanded in a polytropic process. The work done and the heat transfer are to be determined.

Assumptions **1** Nitrogen is an ideal gas since it is at a high temperature and low pressure relative to its critical point values of 126.2 K and 3.39 MPa. **2** The kinetic and potential energy changes are negligible, $\Delta ke \cong \Delta pe \cong 0$. **3** Constant specific heats can be used.

Properties The properties of nitrogen are $R = 0.2968$ kJ/kg·K and $c_v = 0.743$ kJ/kg·K (Table A-2*a*).

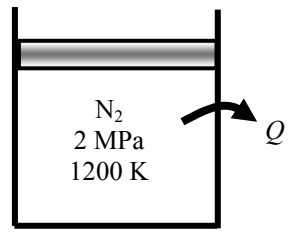

Analysis We take nitrogen in the cylinder as the system. This is a *closed system* since no mass crosses the boundaries of the system. The energy balance for this system can be expressed as

$$\underbrace{E_{\text{in}} - E_{\text{out}}}_{\substack{\text{Net energy transfer}\\ \text{by heat, work, and mass}}} = \underbrace{\Delta E_{\text{system}}}_{\substack{\text{Change in internal, kinetic,}\\ \text{potential, etc. energies}}}$$

$$Q_{\text{in}} - W_{b,\text{out}} = \Delta U = mc_v(T_2 - T_1)$$

Using the boundary work relation for the polytropic process of an ideal gas gives

$$w_{b,\text{out}} = \frac{RT_1}{1-n}\left[\left(\frac{P_2}{P_1}\right)^{(n-1)/n} - 1\right] = \frac{(0.2968\,\text{kJ/kg}\cdot\text{K})(1200\,\text{K})}{1-1.45}\left[\left(\frac{120}{2000}\right)^{0.45/1.45} - 1\right] = \mathbf{404.1\,kJ/kg}$$

The temperature at the final state is

$$T_2 = T_1\left(\frac{P_2}{P_1}\right)^{(n-1)/n} = (1200\,\text{K})\left(\frac{200\,\text{kPa}}{2000\,\text{kPa}}\right)^{0.45/1.45} = 587.3\,\text{K}$$

Substituting into the energy balance equation,

$$q_{\text{in}} = w_{b,\text{out}} + c_v(T_2 - T_1) = 404.1\,\text{kJ/kg} + (0.743\,\text{kJ/kg}\cdot\text{K})(587.3 - 1200)\text{K} = \mathbf{-51.1\,kJ/kg}$$

The negative sign indicates that heat is lost from the device. That is,

$$q_{\text{out}} = \mathbf{51.1\,kJ/kg}$$

4-133 A cylinder and a rigid tank initially contain the same amount of an ideal gas at the same state. The temperature of both systems is to be raised by the same amount. The amount of extra heat that must be transferred to the cylinder is to be determined.

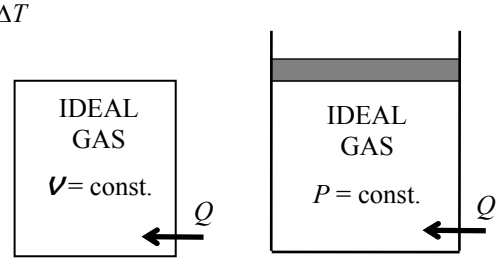

Analysis In the absence of any work interactions, other than the boundary work, the ΔH and ΔU represent the heat transfer for ideal gases for constant pressure and constant volume processes, respectively. Thus the extra heat that must be supplied to the air maintained at constant pressure is

$$Q_{\text{in, extra}} = \Delta H - \Delta U = mc_p\Delta T - mc_v\Delta T = m(c_p - c_v)\Delta T = mR\Delta T$$

where

$$R = \frac{R_u}{M} = \frac{8.314\,\text{kJ/kmol}\cdot\text{K}}{25\,\text{kg/kmol}} = 0.3326\,\text{kJ/kg}\cdot\text{K}$$

Substituting,

$$Q_{\text{in, extra}} = (12\,\text{kg})(0.3326\,\text{kJ/kg}\cdot\text{K})(15\,\text{K}) = \mathbf{59.9\,kJ}$$

PROPRIETARY MATERIAL. © 2011 The McGraw-Hill Companies, Inc. Limited distribution permitted only to teachers and educators for course preparation. If you are a student using this Manual, you are using it without permission.

www.20file.org

4-134

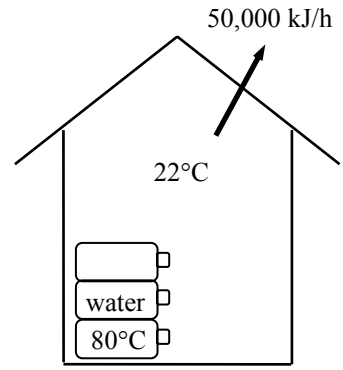

The heating of a passive solar house at night is to be assisted by solar heated water. The length of time that the electric heating system would run that night with or without solar heating are to be determined.

Assumptions **1** Water is an incompressible substance with constant specific heats. **2** The energy stored in the glass containers themselves is negligible relative to the energy stored in water. **3** The house is maintained at 22°C at all times.

Properties The density and specific heat of water at room temperature are ρ = 1 kg/L and c = 4.18 kJ/kg·°C (Table A-3).

Analysis (a) The total mass of water is

$$m_w = \rho V = (1\text{ kg/L})(50 \times 20\text{ L}) = 1000\text{ kg}$$

Taking the contents of the house, including the water as our system, the energy balance relation can be written as

$$\underbrace{E_{\text{in}} - E_{\text{out}}}_{\substack{\text{Net energy transfer}\\ \text{by heat, work, and mass}}} = \underbrace{\Delta E_{\text{system}}}_{\substack{\text{Change in internal, kinetic,}\\ \text{potential, etc. energies}}}$$

$$W_{\text{e,in}} - Q_{\text{out}} = \Delta U = (\Delta U)_{\text{water}} + (\Delta U)_{\text{air}}$$
$$= (\Delta U)_{\text{water}} = mc(T_2 - T_1)_{\text{water}}$$

or,

$$\dot{W}_{\text{e,in}}\Delta t - Q_{\text{out}} = [mc(T_2 - T_1)]_{\text{water}}$$

Substituting,

(15 kJ/s)Δt - (50,000 kJ/h)(10 h) = (1000 kg)(4.18 kJ/kg·°C)(22 - 80)°C

It gives

Δt = 17,170 s = **4.77 h**

(b) If the house incorporated no solar heating, the energy balance relation above would simplify further to

$$\dot{W}_{\text{e,in}}\Delta t - Q_{\text{out}} = 0$$

Substituting,

(15 kJ/s)Δt - (50,000 kJ/h)(10 h) = 0

It gives

Δt = 33,333 s = **9.26 h**

PROPRIETARY MATERIAL. © 2011 The McGraw-Hill Companies, Inc. Limited distribution permitted only to teachers and educators for course preparation. If you are a student using this Manual, you are using it without permission.

www.20file.org

4-135

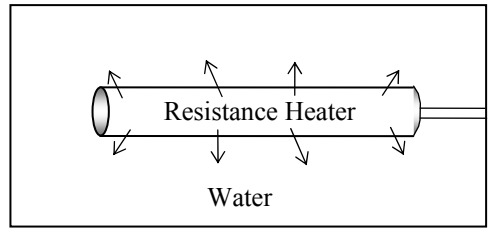

An electric resistance heater is immersed in water. The time it will take for the electric heater to raise the water temperature to a specified temperature is to be determined.

Assumptions **1** Water is an incompressible substance with constant specific heats. **2** The energy stored in the container itself and the heater is negligible. **3** Heat loss from the container is negligible.

Properties The specific heat of water at room temperature is c = 4.18 kJ/kg·°C (Table A-3).

Analysis Taking the water in the container as the system, the energy balance can be expressed as

$$\underbrace{E_{\text{in}} - E_{\text{out}}}_{\substack{\text{Net energy transfer}\\ \text{by heat, work, and mass}}} = \underbrace{\Delta E_{\text{system}}}_{\substack{\text{Change in internal, kinetic,}\\ \text{potential, etc. energies}}}$$

$$W_{\text{e,in}} = (\Delta U)_{\text{water}}$$

$$\dot{W}_{\text{e,in}}\Delta t = mc(T_2 - T_1)_{\text{water}}$$

Substituting,

(1800 J/s)Δt = (40 kg)(4180 J/kg·°C)(80 - 20)°C

Solving for Δt gives

Δt = **5573 s = 92.9 min = 1.55 h**

4-136

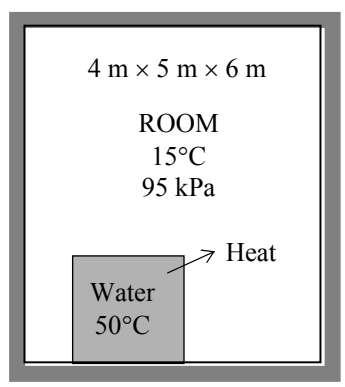

One ton of liquid water at 50°C is brought into a room. The final equilibrium temperature in the room is to be determined.

Assumptions **1** The room is well insulated and well sealed. **2** The thermal properties of water and air are constant.

Properties The gas constant of air is R = 0.287 kPa.m^3/kg.K (Table A-1). The specific heat of water at room temperature is c = 4.18 kJ/kg·°C (Table A-3).

Analysis The volume and the mass of the air in the room are

$$V = 4 \times 5 \times 6 = 120 \text{ m}^3$$

$$m_{\text{air}} = \frac{P_1 V_1}{RT_1} = \frac{(95 \text{ kPa})(120 \text{ m}^3)}{(0.2870 \text{ kPa} \cdot \text{m}^3/\text{kg} \cdot \text{K})(288 \text{ K})} = 137.9 \text{ kg}$$

Taking the contents of the room, including the water, as our system, the energy balance can be written as

$$\underbrace{E_{\text{in}} - E_{\text{out}}}_{\substack{\text{Net energy transfer}\\ \text{by heat, work, and mass}}} = \underbrace{\Delta E_{\text{system}}}_{\substack{\text{Change in internal, kinetic,}\\ \text{potential, etc. energies}}}$$

$$0 = \Delta U = (\Delta U)_{\text{water}} + (\Delta U)_{\text{air}}$$

or

$$[mc(T_2 - T_1)]_{\text{water}} + [mc_v(T_2 - T_1)]_{\text{air}} = 0$$

Substituting,

$$(1000 \text{ kg})(4.18 \text{ kJ/kg} \cdot °\text{C})(T_f - 50)°\text{C} + (137.9 \text{ kg})(0.718 \text{ kJ/kg} \cdot °\text{C})(T_f - 15)°\text{C} = 0$$

It gives

T_f = **49.2°C**

where T_f is the final equilibrium temperature in the room.

PROPRIETARY MATERIAL. © 2011 The McGraw-Hill Companies, Inc. Limited distribution permitted only to teachers and educators for course preparation. If you are a student using this Manual, you are using it without permission.

www.20file.org

4-137

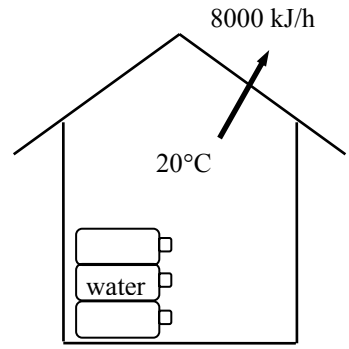

A room is to be heated by 1 ton of hot water contained in a tank placed in the room. The minimum initial temperature of the water is to be determined if it to meet the heating requirements of this room for a 24-h period.

Assumptions **1** Water is an incompressible substance with constant specific heats. **2** Air is an ideal gas with constant specific heats. **3** The energy stored in the container itself is negligible relative to the energy stored in water. **4** The room is maintained at 20°C at all times. **5** The hot water is to meet the heating requirements of this room for a 24-h period.

Properties The specific heat of water at room temperature is c = 4.18 kJ/kg·°C (Table A-3).

Analysis Heat loss from the room during a 24-h period is

$$Q_{\text{loss}} = (8000 \text{ kJ/h})(24 \text{ h}) = 192{,}000 \text{ kJ}$$

Taking the contents of the room, including the water, as our system, the energy balance can be written as

$$\underbrace{E_{\text{in}} - E_{\text{out}}}_{\substack{\text{Net energy transfer}\\ \text{by heat, work, and mass}}} = \underbrace{\Delta E_{\text{system}}}_{\substack{\text{Change in internal, kinetic,}\\ \text{potential, etc. energies}}}$$

$$-Q_{\text{out}} = \Delta U = (\Delta U)_{\text{water}} + (\Delta U)_{\text{air}}^{\nearrow 0}$$

or

$$-Q_{\text{out}} = [mc(T_2 - T_1)]_{\text{water}}$$

Substituting,

$$-192{,}000 \text{ kJ} = (1000 \text{ kg})(4.18 \text{ kJ/kg·°C})(20 - T_1)$$

It gives

$$T_1 = \mathbf{65.9°C}$$

where T_1 is the temperature of the water when it is first brought into the room.

PROPRIETARY MATERIAL. © 2011 The McGraw-Hill Companies, Inc. Limited distribution permitted only to teachers and educators for course preparation. If you are a student using this Manual, you are using it without permission.

www.20file.org

4-138

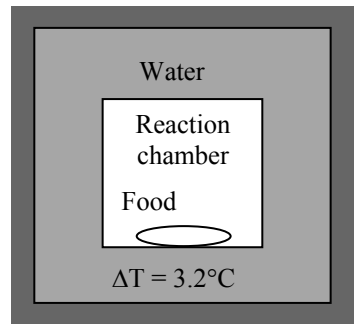

A sample of a food is burned in a bomb calorimeter, and the water temperature rises by 3.2°C when equilibrium is established. The energy content of the food is to be determined.

Assumptions **1** Water is an incompressible substance with constant specific heats. **2** Air is an ideal gas with constant specific heats. **3** The energy stored in the reaction chamber is negligible relative to the energy stored in water. **4** The energy supplied by the mixer is negligible.

Properties The specific heat of water at room temperature is c = 4.18 kJ/kg·°C (Table A-3). The constant volume specific heat of air at room temperature is c_v = 0.718 kJ/kg·°C (Table A-2).

Analysis The chemical energy released during the combustion of the sample is transferred to the water as heat. Therefore, disregarding the change in the sensible energy of the reaction chamber, the energy content of the food is simply the heat transferred to the water. Taking the water as our system, the energy balance can be written as

$$\underbrace{E_{\text{in}} - E_{\text{out}}}_{\substack{\text{Net energy transfer}\\ \text{by heat, work, and mass}}} = \underbrace{\Delta E_{\text{system}}}_{\substack{\text{Change in internal, kinetic,}\\ \text{potential, etc. energies}}} \rightarrow Q_{\text{in}} = \Delta U$$

or

$$Q_{in} = (\Delta U)_{\text{water}} = [mc(T_2 - T_1)]_{\text{water}}$$

Substituting,

$$Q_{\text{in}} = (3\text{ kg})(4.18\text{ kJ/kg·°C})(3.2\text{°C}) = 40.13\text{ kJ}$$

for a 2-g sample. Then the energy content of the food per unit mass is

$$\frac{40.13\text{ kJ}}{2\text{ g}}\left(\frac{1000\text{ g}}{1\text{ kg}}\right) = \mathbf{20{,}060\ \ kJ/kg}$$

To make a rough estimate of the error involved in neglecting the thermal energy stored in the reaction chamber, we treat the entire mass within the chamber as air and determine the change in sensible internal energy:

$$(\Delta U)_{\text{chamber}} = [mc_v(T_2 - T_1)]_{\text{chamber}} = (0.102\text{ kg})(0.718\text{ kJ/kg·}^\circ\text{C})(3.2^\circ\text{C}) = 0.23\text{ kJ}$$

which is less than 1% of the internal energy change of water. Therefore, it is reasonable to disregard the change in the sensible energy content of the reaction chamber in the analysis.

PROPRIETARY MATERIAL. © 2011 The McGraw-Hill Companies, Inc. Limited distribution permitted only to teachers and educators for course preparation. If you are a student using this Manual, you are using it without permission.

www.20file.org

4-139

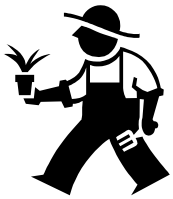

A man drinks one liter of cold water at 3°C in an effort to cool down. The drop in the average body temperature of the person under the influence of this cold water is to be determined.

Assumptions **1** Thermal properties of the body and water are constant. **2** The effect of metabolic heat generation and the heat loss from the body during that time period are negligible.

Properties The density of water is very nearly 1 kg/L, and the specific heat of water at room temperature is $c = 4.18$ kJ/kg·°C (Table A-3). The average specific heat of human body is given to be 3.6 kJ/kg.°C.

Analysis. The mass of the water is

$$m_w = \rho V = (1\text{ kg/L})(1\text{ L}) = 1\text{ kg}$$

We take the man and the water as our system, and disregard any heat and mass transfer and chemical reactions. Of course these assumptions may be acceptable only for very short time periods, such as the time it takes to drink the water. Then the energy balance can be written as

$$\underbrace{E_{\text{in}} - E_{\text{out}}}_{\substack{\text{Net energy transfer}\\ \text{by heat, work, and mass}}} = \underbrace{\Delta E_{\text{system}}}_{\substack{\text{Change in internal, kinetic,}\\ \text{potential, etc. energies}}}$$

$$0 = \Delta U = \Delta U_{\text{body}} + \Delta U_{\text{water}}$$

or

$$[mc(T_2 - T_1)]_{\text{body}} + [mc(T_2 - T_1)]_{\text{water}} = 0$$

Substituting

$$(68\text{ kg})(3.6\text{ kJ/kg}\cdot^\circ\text{C})(T_f - 39)^\circ\text{C} + (1\text{ kg})(4.18\text{ kJ/kg}\cdot^\circ\text{C})(T_f - 3)^\circ\text{C} = 0$$

It gives

$$T_f = 38.4°\text{C}$$

Then

$$\Delta T = 39 - 38.4 = \mathbf{0.6°C}$$

Therefore, the average body temperature of this person should drop about half a degree celsius.

PROPRIETARY MATERIAL. © 2011 The McGraw-Hill Companies, Inc. Limited distribution permitted only to teachers and educators for course preparation. If you are a student using this Manual, you are using it without permission.

www.20file.org

4-140

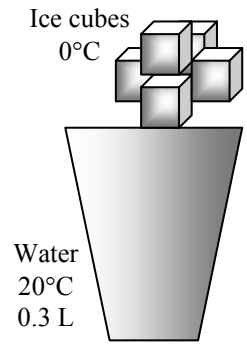

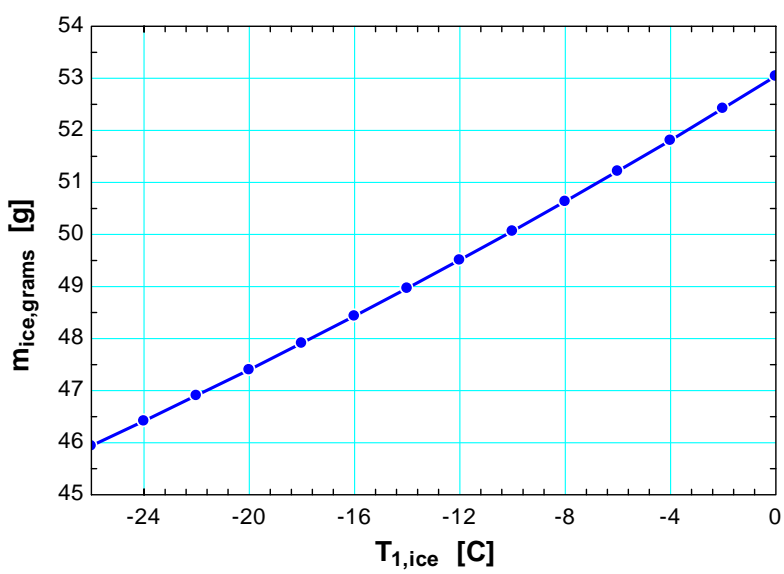

A 0.3-L glass of water at 20°C is to be cooled with ice to 5°C. The amount of ice or cold water that needs to be added to the water is to be determined.

Assumptions **1** Thermal properties of the ice and water are constant. **2** Heat transfer to the glass is negligible. **3** There is no stirring by hand or a mechanical device (it will add energy).

Properties The density of water is 1 kg/L, and the specific heat of water at room temperature is $c = 4.18$ kJ/kg·°C (Table A-3). The specific heat of ice at about 0°C is $c = 2.11$ kJ/kg·°C (Table A-3). The melting temperature and the heat of fusion of ice at 1 atm are 0°C and 333.7 kJ/kg,.

Analysis (*a*) The mass of the water is

$$m_w = \rho V = (1\text{ kg/L})(0.3\text{ L}) = 0.3\text{ kg}$$

We take the ice and the water as our system, and disregard any heat and mass transfer. This is a reasonable assumption since the time period of the process is very short. Then the energy balance can be written as

$$\underbrace{E_{\text{in}} - E_{\text{out}}}_{\substack{\text{Net energy transfer}\\ \text{by heat, work, and mass}}} = \underbrace{\Delta E_{\text{system}}}_{\substack{\text{Change in internal, kinetic,}\\ \text{potential, etc. energies}}}$$

$$0 = \Delta U$$

$$0 = \Delta U_{\text{ice}} + \Delta U_{\text{water}}$$

$$[mc(0^\circ\text{C} - T_1)_{\text{solid}} + mh_{if} + mc(T_2 - 0^\circ\text{C})_{\text{liquid}}]_{\text{ice}} + [mc(T_2 - T_1)]_{\text{water}} = 0$$

Noting that $T_{1,\text{ ice}} = 0$°C and $T_2 = 5$°C and substituting gives

$$m[0 + 333.7\text{ kJ/kg} + (4.18\text{ kJ/kg·°C})(5-0)\text{°C}] + (0.3\text{ kg})(4.18\text{ kJ/kg·°C})(5-20)\text{°C} = 0$$

$$m = 0.0546\text{ kg} = \mathbf{54.6\ g}$$

(*b*) When $T_{1,\text{ ice}} = -20$°C instead of 0°C, substituting gives

$$m[(2.11\text{ kJ/kg·°C})[0-(-20)]\text{°C} + 333.7\text{ kJ/kg} + (4.18\text{ kJ/kg·°C})(5-0)\text{°C}]$$
$$+ (0.3\text{ kg})(4.18\text{ kJ/kg·°C})(5-20)\text{°C} = 0$$

$$m = 0.0487\text{ kg} = \mathbf{48.7\ g}$$

Cooling with cold water can be handled the same way. All we need to do is replace the terms for ice by a term for cold water at 0°C:

$$(\Delta U)_{\text{coldwater}} + (\Delta U)_{\text{water}} = 0$$
$$[mc(T_2 - T_1)]_{\text{coldwater}} + [mc(T_2 - T_1)]_{\text{water}} = 0$$

Substituting,

$$[m_{\text{cold water}}(4.18\text{ kJ/kg·°C})(5-0)\text{°C}] + (0.3\text{ kg})(4.18\text{ kJ/kg·°C})(5-20)\text{°C} = 0$$

It gives

$$m = 0.9\text{ kg} = \mathbf{900\ g}$$

Discussion Note that this is about 16 times the amount of ice needed, and it explains why we use ice instead of water to cool drinks. Also, the temperature of ice does not seem to make a significant difference.

PROPRIETARY MATERIAL. © 2011 The McGraw-Hill Companies, Inc. Limited distribution permitted only to teachers and educators for course preparation. If you are a student using this Manual, you are using it without permission.

www.20file.org

4-141 Problem 4-140 is reconsidered. The effect of the initial temperature of the ice on the final mass of ice required as the ice temperature varies from -26°C to 0°C is to be investigated. The mass of ice is to be plotted against the initial temperature of ice.

Analysis The problem is solved using EES, and the solution is given below.

```
"Knowns"
rho_water = 1 [kg/L]
V = 0.3 [L]
T_1_ice = 0 [C]
T_1 = 20 [C]
T_2 = 5 [C]
C_ice = 2.11 [kJ/kg-C]
C_water = 4.18 [kJ/kg-C]
h_if = 333.7 [kJ/kg]
T_1_ColdWater = 0 [C]

m_water = rho_water*V "[kg]" "The mass of the water"
"The system is the water plus the ice.  Assume a short time period and neglect
any heat  and mass transfer.  The energy balance becomes:"
E_in - E_out = DELTAE_sys "[kJ]"
E_in = 0 "[kJ]"
E_out = 0"[kJ]"
DELTAE_sys = DELTAU_water+DELTAU_ice"[kJ]"
DELTAU_water = m_water*C_water*(T_2 - T_1)"[kJ]"
DELTAU_ice = DELTAU_solid_ice+DELTAU_melted_ice"[kJ]"
DELTAU_solid_ice =m_ice*C_ice*(0-T_1_ice) + m_ice*h_if"[kJ]"
DELTAU_melted_ice=m_ice*C_water*(T_2 - 0)"[kJ]"
m_ice_grams=m_ice*convert(kg,g)"[g]"
"Cooling with Cold Water:"
DELTAE_sys = DELTAU_water+DELTAU_ColdWater"[kJ]"
DELTAU_water = m_water*C_water*(T_2_ColdWater - T_1)"[kJ]"
DELTAU_ColdWater = m_ColdWater*C_water*(T_2_ColdWater - T_1_ColdWater)"[kJ]"
m_ColdWater_grams=m_ColdWater*convert(kg,g)"[g]"
```

$T_{1,ice}$ [C]	$m_{ice,grams}$ [g]
-26	45.94
-24	46.42
-22	46.91
-20	47.4
-18	47.91
-16	48.43
-14	48.97
-12	49.51
-10	50.07
-8	50.64
-6	51.22
-4	51.81
-2	52.42
0	53.05

PROPRIETARY MATERIAL. © 2011 The McGraw-Hill Companies, Inc. Limited distribution permitted only to teachers and educators for course preparation. If you are a student using this Manual, you are using it without permission.

www.20file.org

4-142

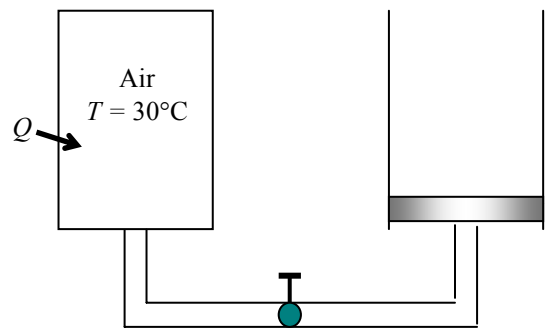

A rigid tank filled with air is connected to a cylinder with zero clearance. The valve is opened, and air is allowed to flow into the cylinder. The temperature is maintained at 30°C at all times. The amount of heat transfer with the surroundings is to be determined.

Assumptions **1** Air is an ideal gas. **2** The kinetic and potential energy changes are negligible, $\Delta ke \cong \Delta pe \cong 0$. **3** There are no work interactions involved other than the boundary work.

Properties The gas constant of air is $R = 0.287$ kPa.m^3/kg.K (Table A-1).

Analysis We take the entire air in the tank and the cylinder to be the system. This is a closed system since no mass crosses the boundary of the system. The energy balance for this closed system can be expressed as

$$\underbrace{E_{\text{in}} - E_{\text{out}}}_{\substack{\text{Net energy transfer}\\ \text{by heat, work, and mass}}} = \underbrace{\Delta E_{\text{system}}}_{\substack{\text{Change in internal, kinetic,}\\ \text{potential, etc. energies}}}$$

$$Q_{\text{in}} - W_{\text{b,out}} = \Delta U = m(u_2 - u_1) = 0$$

$$Q_{\text{in}} = W_{\text{b,out}}$$

since $u = u(T)$ for ideal gases, and thus $u_2 = u_1$ when $T_1 = T_2$. The initial volume of air is

$$\frac{P_1 V_1}{T_1} = \frac{P_2 V_2}{T_2} \longrightarrow V_2 = \frac{P_1}{P_2}\frac{T_2}{T_1} V_1 = \frac{400 \text{ kPa}}{200 \text{ kPa}} \times 1 \times (0.4 \text{ m}^3) = 0.80 \text{ m}^3$$

The pressure at the piston face always remains constant at 200 kPa. Thus the boundary work done during this process is

$$W_{\text{b,out}} = \int_1^2 P dV = P_2(V_2 - V_1) = (200 \text{ kPa})(0.8 - 0.4)\text{m}^3 \left(\frac{1 \text{ kJ}}{1 \text{ kPa} \cdot \text{m}^3}\right) = 80 \text{ kJ}$$

Therefore, the heat transfer is determined from the energy balance to be

$$W_{\text{b,out}} = Q_{\text{in}} = \mathbf{80\ kJ}$$

PROPRIETARY MATERIAL. © 2011 The McGraw-Hill Companies, Inc. Limited distribution permitted only to teachers and educators for course preparation. If you are a student using this Manual, you are using it without permission.

www.20file.org

4-143

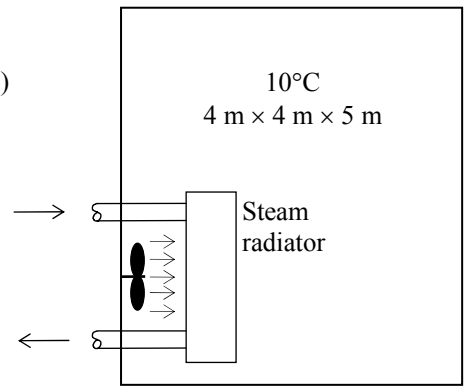

A well-insulated room is heated by a steam radiator, and the warm air is distributed by a fan. The average temperature in the room after 30 min is to be determined.

Assumptions **1** Air is an ideal gas with constant specific heats at room temperature. **2** The kinetic and potential energy changes are negligible. **3** The air pressure in the room remains constant and thus the air expands as it is heated, and some warm air escapes.

Properties The gas constant of air is $R = 0.287$ kPa.m^3/kg.K (Table A-1). Also, $c_p = 1.005$ kJ/kg.K for air at room temperature (Table A-2).

Analysis We first take the radiator as the system. This is a closed system since no mass enters or leaves. The energy balance for this closed system can be expressed as

$$\underbrace{E_{\text{in}} - E_{\text{out}}}_{\substack{\text{Net energy transfer}\\ \text{by heat, work, and mass}}} = \underbrace{\Delta E_{\text{system}}}_{\substack{\text{Change in internal, kinetic,}\\ \text{potential, etc. energies}}}$$

$$-Q_{\text{out}} = \Delta U = m(u_2 - u_1) \quad (\text{since } W = \text{KE} = \text{PE} = 0)$$

$$Q_{\text{out}} = m(u_1 - u_2)$$

Using data from the steam tables (Tables A-4 through A-6), some properties are determined to be

$$\left.\begin{array}{l} P_1 = 200 \text{ kPa} \\ T_1 = 200°\text{C} \end{array}\right\} \begin{array}{l} v_1 = 1.08049 \text{ m}^3/\text{kg} \\ u_1 = 2654.6 \text{ kJ/kg} \end{array}$$

$$\left.\begin{array}{l} P_2 = 100 \text{ kPa} \\ (v_2 = v_1) \end{array}\right\} \begin{array}{ll} v_f = 0.001043, & v_g = 1.6941 \text{ m}^3/\text{kg} \\ u_f = 417.40, & u_{fg} = 2088.2 \text{ kJ/kg} \end{array}$$

$$x_2 = \frac{v_2 - v_f}{v_{fg}} = \frac{1.08049 - 0.001043}{1.6941 - 0.001043} = 0.6376$$

$$u_2 = u_f + x_2 u_{fg} = 417.40 + 0.6376 \times 2088.2 = 1748.7 \text{ kJ/kg}$$

$$m = \frac{V_1}{v_1} = \frac{0.015 \text{ m}^3}{1.08049 \text{ m}^3/\text{kg}} = 0.0139 \text{ kg}$$

Substituting, $Q_{\text{out}} = (0.0139 \text{ kg})(2654.6 - 1748.7)\text{kJ/kg} = 12.58 \text{ kJ}$

The volume and the mass of the air in the room are $V = 4\times4\times5 = 80$ m^3 and

$$m_{\text{air}} = \frac{P_1 V_1}{R T_1} = \frac{(100 \text{ kPa})(80 \text{ m}^3)}{(0.2870 \text{ kPa}\cdot\text{m}^3/\text{kg}\cdot\text{K})(283 \text{ K})} = 98.5 \text{ kg}$$

The amount of fan work done in 30 min is

$$W_{\text{fan,in}} = \dot{W}_{\text{fan,in}} \Delta t = (0.120 \text{ kJ/s})(30 \times 60 \text{ s}) = 216 \text{kJ}$$

We now take the air in the room as the system. The energy balance for this closed system is expressed as

$$E_{\text{in}} - E_{\text{out}} = \Delta E_{\text{system}}$$

$$Q_{\text{in}} + W_{\text{fan,in}} - W_{\text{b,out}} = \Delta U$$

$$Q_{\text{in}} + W_{\text{fan,in}} = \Delta H \cong m c_p (T_2 - T_1)$$

since the boundary work and ΔU combine into ΔH for a constant pressure expansion or compression process. It can also be expressed as

$$(\dot{Q}_{\text{in}} + \dot{W}_{\text{fan,in}})\Delta t = m c_{p,\text{avg}} (T_2 - T_1)$$

Substituting, (12.58 kJ) + (216 kJ) = (98.5 kg)(1.005 kJ/kg°C)(T_2 - 10)°C

which yields

T_2 = **12.3°C**

Therefore, the air temperature in the room rises from 10°C to 12.3°C in 30 min.

PROPRIETARY MATERIAL. © 2011 The McGraw-Hill Companies, Inc. Limited distribution permitted only to teachers and educators for course preparation. If you are a student using this Manual, you are using it without permission.

www.20file.org

4-144

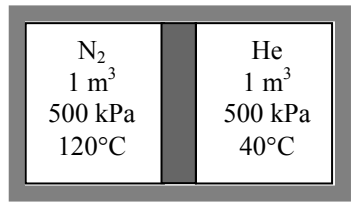

An insulated cylinder is divided into two parts. One side of the cylinder contains N_2 gas and the other side contains He gas at different states. The final equilibrium temperature in the cylinder when thermal equilibrium is established is to be determined for the cases of the piston being fixed and moving freely.

Assumptions **1** Both N_2 and He are ideal gases with constant specific heats. **2** The energy stored in the container itself is negligible. **3** The cylinder is well-insulated and thus heat transfer is negligible.

Properties The gas constants and the constant volume specific heats are R = 0.2968 kPa.m^3/kg.K is c_v = 0.743 kJ/kg·°C for N_2, and R = 2.0769 kPa.m^3/kg.K is c_v = 3.1156 kJ/kg·°C for He (Tables A-1 and A-2)

Analysis The mass of each gas in the cylinder is

$$m_{N_2} = \left(\frac{P_1 V_1}{RT_1}\right)_{N_2} = \frac{(500\text{ kPa})(1\text{ m}^3)}{(0.2968\text{ kPa}\cdot\text{m}^3/\text{kg}\cdot\text{K})(393\text{ K})} = 4.287\text{ kg}$$

$$m_{He} = \left(\frac{P_1 V_1}{RT_1}\right)_{He} = \frac{(500\text{ kPa})(1\text{ m}^3)}{(2.0769\text{ kPa}\cdot\text{m}^3/\text{kg}\cdot\text{K})(313\text{ K})} = 0.7691\text{ kg}$$

Taking the entire contents of the cylinder as our system, the 1st law relation can be written as

$$\underbrace{E_{in} - E_{out}}_{\substack{\text{Net energy transfer}\\ \text{by heat, work, and mass}}} = \underbrace{\Delta E_{system}}_{\substack{\text{Change in internal, kinetic,}\\ \text{potential, etc. energies}}}$$

$$0 = \Delta U = (\Delta U)_{N_2} + (\Delta U)_{He}$$

$$0 = [mc_v(T_2 - T_1)]_{N_2} + [mc_v(T_2 - T_1)]_{He}$$

Substituting,

$$(4.287\text{ kg})(0.743\text{ kJ/kg}\cdot°\text{C})(T_f - 120)°\text{C} + (0.7691\text{ kg})(3.1156\text{ kJ/kg}\cdot°\text{C})(T_f - 40)°\text{C} = 0$$

It gives

T_f = **85.7°C**

where T_f is the final equilibrium temperature in the cylinder.

The answer would be the **same** if the piston were not free to move since it would effect only pressure, and not the specific heats.

Discussion Using the relation $PV = NR_uT$, it can be shown that the total number of moles in the cylinder is 0.153 + 0.192 = 0.345 kmol, and the final pressure is 515 kPa.

PROPRIETARY MATERIAL. © 2011 The McGraw-Hill Companies, Inc. Limited distribution permitted only to teachers and educators for course preparation. If you are a student using this Manual, you are using it without permission.

www.20file.org

4-145

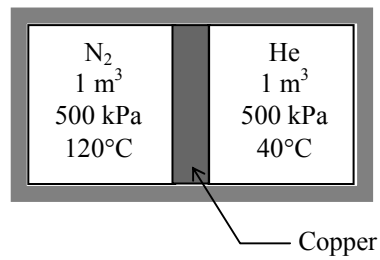

An insulated cylinder is divided into two parts. One side of the cylinder contains N_2 gas and the other side contains He gas at different states. The final equilibrium temperature in the cylinder when thermal equilibrium is established is to be determined for the cases of the piston being fixed and moving freely.

Assumptions **1** Both N_2 and He are ideal gases with constant specific heats. **2** The energy stored in the container itself, except the piston, is negligible. **3** The cylinder is well-insulated and thus heat transfer is negligible. **4** Initially, the piston is at the average temperature of the two gases.

Properties The gas constants and the constant volume specific heats are R = 0.2968 kPa.m^3/kg.K is c_v = 0.743 kJ/kg·°C for N_2, and R = 2.0769 kPa.m^3/kg.K is c_v = 3.1156 kJ/kg·°C for He (Tables A-1 and A-2). The specific heat of copper piston is c = 0.386 kJ/kg·°C (Table A-3).

Analysis The mass of each gas in the cylinder is

$$m_{N_2} = \left(\frac{P_1 V_1}{RT_1}\right)_{N_2} = \frac{(500\text{ kPa})(1\text{ m}^3)}{(0.2968\text{ kPa}\cdot\text{m}^3/\text{kg}\cdot\text{K})(393\text{ K})} = 4.287\text{ kg}$$

$$m_{He} = \left(\frac{P_1 V_1}{RT_1}\right)_{He} = \frac{(500\text{ kPa})(1\text{ m}^3)}{(2.0769\text{ kPa}\cdot\text{m}^3/\text{kg}\cdot\text{K})(313\text{ K})} = 0.7691\text{ kg}$$

Taking the entire contents of the cylinder as our system, the 1st law relation can be written as

$$\underbrace{E_{in} - E_{out}}_{\substack{\text{Net energy transfer}\\ \text{by heat, work, and mass}}} = \underbrace{\Delta E_{system}}_{\substack{\text{Change in internal, kinetic,}\\ \text{potential, etc. energies}}}$$

$$0 = \Delta U = (\Delta U)_{N_2} + (\Delta U)_{He} + (\Delta U)_{Cu}$$

$$0 = [mc_v(T_2 - T_1)]_{N_2} + [mc_v(T_2 - T_1)]_{He} + [mc(T_2 - T_1)]_{Cu}$$

where

$$T_{1,\,Cu} = (120 + 40)/2 = 80°\text{C}$$

Substituting,

$$(4.287\text{ kg})(0.743\text{ kJ/kg}\cdot{}^\circ\text{C})(T_f - 120)°\text{C} + (0.7691\text{ kg})(3.1156\text{ kJ/kg}\cdot{}^\circ\text{C})(T_f - 40)°\text{C}$$
$$+ (8\text{ kg})(0.386\text{ kJ/kg}\cdot{}^\circ\text{C})(T_f - 80)°\text{C} = 0$$

It gives

T_f = **83.7°C**

where T_f is the final equilibrium temperature in the cylinder.

The answer would be the **same** if the piston were not free to move since it would effect only pressure, and not the specific heats.

PROPRIETARY MATERIAL. © 2011 The McGraw-Hill Companies, Inc. Limited distribution permitted only to teachers and educators for course preparation. If you are a student using this Manual, you are using it without permission.

www.20file.org

4-146 Problem 4-145 is reconsidered. The effect of the mass of the copper piston on the final equilibrium temperature as the mass of piston varies from 1 kg to 10 kg is to be investigated. The final temperature is to be plotted against the mass of piston.

Analysis The problem is solved using EES, and the solution is given below.

```
"Knowns:"
R_u=8.314 [kJ/kmol-K]
V_N2[1]=1 [m^3]
Cv_N2=0.743 [kJ/kg-K]  "From Table A-2(a) at 27C"
R_N2=0.2968 [kJ/kg-K]  "From Table A-2(a)"
T_N2[1]=120 [C]
P_N2[1]=500 [kPa]
V_He[1]=1 [m^3]
Cv_He=3.1156 [kJ/kg-K] "From Table A-2(a) at 27C"
T_He[1]=40 [C]
P_He[1]=500 [kPa]
R_He=2.0769 [kJ/kg-K]  "From Table A-2(a)"
m_Pist=8 [kg]
Cv_Pist=0.386 [kJ/kg-K]  "Use Cp for Copper from Table A-3(b) at 27C"

"Solution:"
"mass calculations:"
P_N2[1]*V_N2[1]=m_N2*R_N2*(T_N2[1]+273)
P_He[1]*V_He[1]=m_He*R_He*(T_He[1]+273)

"The entire cylinder is considered to be a closed system, neglecting the piston."
"Conservation of Energy for the closed system:"
"E_in - E_out = DELTAE_negPist,  we neglect DELTA KE and DELTA PE for the cylinder."
E_in - E_out = DELTAE_neglPist
E_in =0 [kJ]
E_out = 0 [kJ]

"At the final equilibrium state, N2 and He will have a common temperature."
DELTAE_neglPist= m_N2*Cv_N2*(T_2_neglPist-T_N2[1])+m_He*Cv_He*(T_2_neglPist-T_He[1])
"The entire cylinder is considered to be a closed system, including the piston."
"Conservation of Energy for the closed system:"
"E_in - E_out = DELTAE_withPist,  we neglect DELTA KE and DELTA PE for the cylinder."
E_in - E_out = DELTAE_withPist

"At the final equilibrium state, N2 and He will have a common temperature."
DELTAE_withPist= m_N2*Cv_N2*(T_2_withPist-T_N2[1])+m_He*Cv_He*(T_2_withPist-
T_He[1])+m_Pist*Cv_Pist*(T_2_withPist-T_Pist[1])
T_Pist[1]=(T_N2[1]+T_He[1])/2
"Total volume of gases:"
V_total=V_N2[1]+V_He[1]
"Final pressure at equilibrium:"
"Neglecting effect of piston, P_2 is:"
P_2_neglPist*V_total=N_total*R_u*(T_2_neglPist+273)

"Including effect of piston, P_2 is:"
N_total=m_N2/molarmass(nitrogen)+m_He/molarmass(Helium)
P_2_withPist*V_total=N_total*R_u*(T_2_withPist+273)
```

PROPRIETARY MATERIAL. © 2011 The McGraw-Hill Companies, Inc. Limited distribution permitted only to teachers and educators for course preparation. If you are a student using this Manual, you are using it without permission.

www.20file.org

m_{Pist} [kg]	$T_{2,neglPist}$ [C]	$T_{2,withPist}$ [C]
1	85.65	85.29
2	85.65	84.96
3	85.65	84.68
4	85.65	84.43
5	85.65	84.2
6	85.65	83.99
7	85.65	83.81
8	85.65	83.64
9	85.65	83.48
10	85.65	83.34

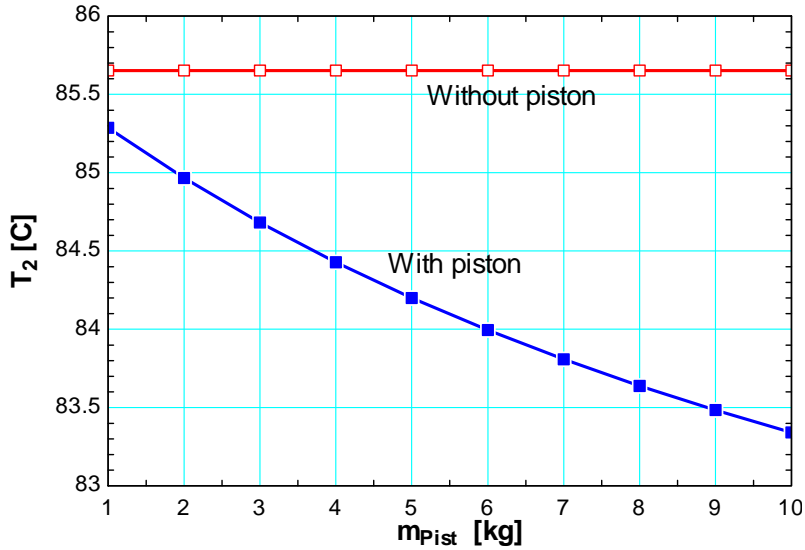

PROPRIETARY MATERIAL. © 2011 The McGraw-Hill Companies, Inc. Limited distribution permitted only to teachers and educators for course preparation. If you are a student using this Manual, you are using it without permission.

www.20file.org

4-147

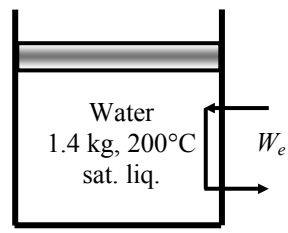

A piston-cylinder device initially contains saturated liquid water. An electric resistor placed in the tank is turned on until the tank contains saturated water vapor. The volume of the tank, the final temperature, and the power rating of the resistor are to be determined.

Assumptions **1** The cylinder is stationary and thus the kinetic and potential energy changes are zero. **2** There are no work interactions.

Properties The initial properties of steam are (Table A-4)

$$\left.\begin{array}{l} T_1 = 200°\text{C} \\ x_1 = 0 \end{array}\right\} \begin{array}{l} v_1 = 0.001157 \text{ m}^3/\text{kg} \\ h_1 = 852.26 \text{ kJ/kg} \\ P_1 = 1554.9 \text{ kPa} \end{array}$$

Analysis (*a*) We take the contents of the cylinder as the system. This is a closed system since no mass enters or leaves. Noting that the volume of the system is constant and thus there is no boundary work, the energy balance for this stationary closed system can be expressed as

$$\underbrace{E_{\text{in}} - E_{\text{out}}}_{\substack{\text{Net energy transfer} \\ \text{by heat, work, and mass}}} = \underbrace{\Delta E_{\text{system}}}_{\substack{\text{Change in internal, kinetic,} \\ \text{potential, etc. energies}}}$$

$$W_{\text{e,in}} - W_{\text{b,out}} = \Delta U = m(u_2 - u_1) \quad (\text{since } Q = \text{KE} = \text{PE} = 0)$$

$$W_{\text{e,in}} = W_{\text{b,out}} + \Delta U = \Delta H = m(h_2 - h_1)$$

since

$$W_{\text{b,out}} + \Delta U = \Delta H \quad \text{for a constant-pressure process.}$$

The initial and final volumes are

$$V_1 = mv_1 = (1.4 \text{ kg})(0.001157 \text{ m}^3/\text{kg}) = 0.001619 \text{ m}^3$$

$$V_2 = 4(0.001619 \text{ m}^3) = \mathbf{0.006476 \text{ m}^3}$$

(b) Now, the final state can be fixed by calculating specific volume

$$v_2 = \frac{V_2}{m} = \frac{0.006476 \text{ m}^3}{1.4 \text{ kg}} = 0.004626 \text{ m}^3/\text{kg}$$

The final state is saturated mixture and both pressure and temperature remain constant during the process. Other properties are

$$\left.\begin{array}{l} P_2 = P_1 = 1554.9 \text{ kPa} \\ v_2 = 0.004626 \text{ m}^3/\text{kg} \end{array}\right\} \begin{array}{l} T_2 = T_1 = \mathbf{200°C} \\ h_2 = 905.65 \text{ kJ/kg} \\ x_2 = 0.02752 \end{array} \quad \text{(Table A-4 or EES)}$$

(*c*) Substituting,

$$W_{\text{e,in}} = (1.4 \text{ kg})(905.65 - 852.26)\text{kJ/kg} = 74.75 \text{ kJ}$$

Finally, the power rating of the resistor is

$$\dot{W}_{\text{e,in}} = \frac{W_{\text{e,in}}}{\Delta t} = \frac{74.75 \text{ kJ}}{20 \times 60 \text{ s}} = \mathbf{0.0623 \text{ kW}}$$

PROPRIETARY MATERIAL. © 2011 The McGraw-Hill Companies, Inc. Limited distribution permitted only to teachers and educators for course preparation. If you are a student using this Manual, you are using it without permission.

www.20file.org

4-148

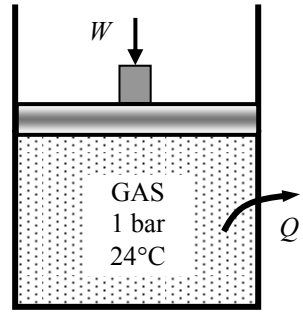

A piston-cylinder device contains an ideal gas. An external shaft connected to the piston exerts a force. For an isothermal process of the ideal gas, the amount of heat transfer, the final pressure, and the distance that the piston is displaced are to be determined.

Assumptions **1** The kinetic and potential energy changes are negligible, $\Delta ke \cong \Delta pe \cong 0$. **2** The friction between the piston and the cylinder is negligible.

Analysis (*a*) We take the ideal gas in the cylinder to be the system. This is a closed system since no mass crosses the system boundary. The energy balance for this stationary closed system can be expressed as

$$\underbrace{E_{\text{in}} - E_{\text{out}}}_{\substack{\text{Net energy transfer}\\ \text{by heat, work, and mass}}} = \underbrace{\Delta E_{\text{system}}}_{\substack{\text{Change in internal, kinetic,}\\ \text{potential, etc. energies}}}$$

$$W_{\text{b,in}} - Q_{\text{out}} = \Delta U_{\text{ideal gas}} \cong mc_v (T_2 - T_1)_{\text{ideal gas}}) = 0 \quad (\text{since } T_2 = T_1 \text{ and } KE = PE = 0)$$

$$W_{\text{b,in}} = Q_{\text{out}}$$

Thus, the amount of heat transfer is equal to the boundary work input

$$Q_{\text{out}} = W_{\text{b,in}} = \mathbf{0.1\,kJ}$$

(*b*) The relation for the isothermal work of an ideal gas may be used to determine the final volume in the cylinder. But we first calculate initial volume

$$V_1 = \frac{\pi D^2}{4} L_1 = \frac{\pi (0.12\text{ m})^2}{4}(0.2\text{ m}) = 0.002262\text{ m}^3$$

Then,

$$W_{\text{b,in}} = -P_1 V_1 \ln\left(\frac{V_2}{V_1}\right)$$

$$0.1\text{ kJ} = -(100\text{ kPa})(0.002262\text{ m}^3)\ln\left(\frac{V_2}{0.002262\text{ m}^3}\right) \longrightarrow V_2 = 0.001454\text{ m}^3$$

The final pressure can be determined from ideal gas relation applied for an isothermal process

$$P_1 V_1 = P_2 V_2 \longrightarrow (100\text{ kPa})(0.002262\text{ m}^3) = P_2(0.001454\text{ m}^3) \longrightarrow P_2 = \mathbf{155.6\,kPa}$$

(*c*) The final position of the piston and the distance that the piston is displaced are

$$V_2 = \frac{\pi D^2}{4} L_2 \longrightarrow 0.001454\text{ m}^3 = \frac{\pi (0.12\text{ m})^2}{4} L_2 \longrightarrow L_2 = 0.1285\text{ m}$$

$$\Delta L = L_1 - L_2 = 0.20 - 0.1285 = 0.07146\text{ m} = \mathbf{7.1\,cm}$$

PROPRIETARY MATERIAL. © 2011 The McGraw-Hill Companies, Inc. Limited distribution permitted only to teachers and educators for course preparation. If you are a student using this Manual, you are using it without permission.

www.20file.org

4-149

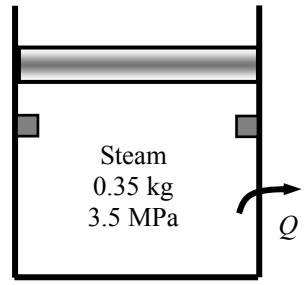

A piston-cylinder device with a set of stops contains superheated steam. Heat is lost from the steam. The pressure and quality (if mixture), the boundary work, and the heat transfer until the piston first hits the stops and the total heat transfer are to be determined.

Assumptions **1** The kinetic and potential energy changes are negligible, $\Delta ke \cong \Delta pe \cong 0$. **2** The friction between the piston and the cylinder is negligible.

Analysis (*a*) We take the steam in the cylinder to be the system. This is a closed system since no mass crosses the system boundary. The energy balance for this stationary closed system can be expressed as

$$\underbrace{E_{in} - E_{out}}_{\substack{\text{Net energy transfer}\\ \text{by heat, work, and mass}}} = \underbrace{\Delta E_{system}}_{\substack{\text{Change in internal, kinetic,}\\ \text{potential, etc. energies}}}$$

$$W_{b,in} - Q_{out} = \Delta U \quad (\text{since KE} = \text{PE} = 0)$$

Denoting when piston first hits the stops as state (2) and the final state as (3), the energy balance relations may be written as

$$W_{b,in} - Q_{out,1\text{-}2} = m(u_2 - u_1)$$
$$W_{b,in} - Q_{out,1\text{-}3} = m(u_3 - u_1)$$

The properties of steam at various states are (Tables A-4 through A-6)

$$T_{sat@3.5\ MPa} = 242.56°C$$
$$T_1 = T_1 + \Delta T_{sat} = 242.56 + 7.4 = 250°C$$

$$\left.\begin{array}{l} P_1 = 3.5\ \text{MPa} \\ T_1 = 250°C \end{array}\right\} \begin{array}{l} v_1 = 0.05875\ \text{m}^3/\text{kg} \\ u_1 = 2623.9\ \text{kJ/kg} \end{array}$$

$$\left.\begin{array}{l} P_2 = P_1 = 3.5\ \text{MPa} \\ x_2 = 0 \end{array}\right\} \begin{array}{l} v_2 = 0.001235\ \text{m}^3/\text{kg} \\ u_2 = 1045.4\ \text{kJ/kg} \end{array}$$

$$\left.\begin{array}{l} v_3 = v_2 = 0.001235\ \text{m}^3/\text{kg} \\ T_3 = 200°C \end{array}\right\} \begin{array}{l} x_3 = \mathbf{0.00062} \\ P_3 = \mathbf{1555\ kPa} \\ u_3 = 851.55\ \text{kJ/kg} \end{array}$$

(*b*) Noting that the pressure is constant until the piston hits the stops during which the boundary work is done, it can be determined from its definition as

$$W_{b,in} = mP_1(v_1 - v_2) = (0.35\ \text{kg})(3500\ \text{kPa})(0.05875 - 0.001235)\text{m}^3 = \mathbf{70.45\ kJ}$$

(*c*) Substituting into energy balance relations,

$$Q_{out,1\text{-}2} = 70.45\ \text{kJ} - (0.35\ \text{kg})(1045.4 - 2623.9)\text{kJ/kg} = \mathbf{622.9\ kJ}$$

(*d*) $$Q_{out,1\text{-}3} = 70.45\ \text{kJ} - (0.35\ \text{kg})(851.55 - 2623.9)\text{kJ/kg} = \mathbf{690.8\ kJ}$$

PROPRIETARY MATERIAL. © 2011 The McGraw-Hill Companies, Inc. Limited distribution permitted only to teachers and educators for course preparation. If you are a student using this Manual, you are using it without permission.

www.20file.org

4-150

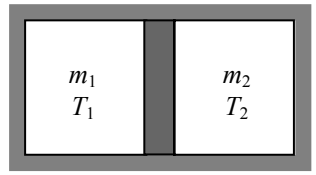

An insulated rigid tank is divided into two compartments, each compartment containing the same ideal gas at different states. The two gases are allowed to mix. The simplest expression for the mixture temperature in a specified format is to be obtained.

Analysis We take the both compartments together as the system. This is a closed system since no mass enters or leaves. The energy balance for this stationary closed system can be expressed as

$$\underbrace{E_{\text{in}} - E_{\text{out}}}_{\substack{\text{Net energy transfer}\\ \text{by heat, work, and mass}}} = \underbrace{\Delta E_{\text{system}}}_{\substack{\text{Change in internal, kinetic,}\\ \text{potential, etc. energies}}}$$

$$0 = \Delta U \quad (\text{since } Q = W = \text{KE} = \text{PE} = 0)$$

$$0 = m_1 c_v (T_3 - T_1) + m_2 c_v (T_3 - T_2)$$

$$(m_1 + m_2) T_3 = m_1 T_1 + m_2 T_2$$

and $\quad m_3 = m_1 + m_2$

Solving for final temperature, we find

$$T_3 = \frac{m_1}{m_3} T_1 + \frac{m_2}{m_3} T_2$$

4-151 A relation for the explosive energy of a fluid is given. A relation is to be obtained for the explosive energy of an ideal gas, and the value for air at a specified state is to be evaluated.

Properties The specific heat ratio for air at room temperature is $k = 1.4$.

Analysis The explosive energy per unit volume is given as

$$e_{\text{explosion}} = \frac{u_1 - u_2}{v_1}$$

For an ideal gas,

$$u_1 - u_2 = c_v (T_1 - T_2)$$

$$c_p - c_v = R$$

$$v_1 = \frac{RT_1}{P_1}$$

and thus

$$\frac{c_v}{R} = \frac{c_v}{c_p - c_v} = \frac{1}{c_p / c_v - 1} = \frac{1}{k-1}$$

Substituting,

$$e_{\text{explosion}} = \frac{c_v (T_1 - T_2)}{RT_1 / P_1} = \frac{P_1}{k-1}\left(1 - \frac{T_2}{T_1}\right)$$

which is the desired result.

Using the relation above, the total explosive energy of 20 m³ of air at 5 MPa and 100°C when the surroundings are at 20°C is determined to be

$$E_{\text{explosion}} = V e_{\text{explosion}} = \frac{P_1 V_1}{k-1}\left(1 - \frac{T_2}{T_1}\right) = \frac{(5000\ \text{kPa})(20\ \text{m}^3)}{1.4 - 1}\left(1 - \frac{293\ \text{K}}{373\ \text{K}}\right)\left(\frac{1\ \text{kJ}}{1\ \text{kPa} \cdot \text{m}^3}\right) = \mathbf{53{,}619\ kJ}$$

PROPRIETARY MATERIAL. © 2011 The McGraw-Hill Companies, Inc. Limited distribution permitted only to teachers and educators for course preparation. If you are a student using this Manual, you are using it without permission.

www.20file.org

4-152

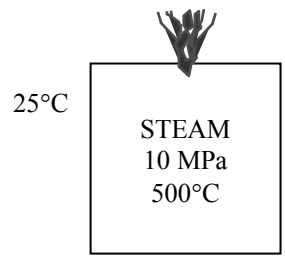

Using the relation for explosive energy given in the previous problem, the explosive energy of steam and its TNT equivalent at a specified state are to be determined.

Assumptions Steam condenses and becomes a liquid at room temperature after the explosion.

Properties The properties of steam at the initial and the final states are (Table A-4 through A-6)

$$\left.\begin{array}{l} P_1 = 10 \text{ MPa} \\ T_1 = 500°\text{C} \end{array}\right\} \begin{array}{l} v_1 = 0.032811 \text{ m}^3/\text{kg} \\ u_1 = 3047.0 \text{ kJ/kg} \end{array}$$

$$\left.\begin{array}{l} T_2 = 25°\text{C} \\ \text{Comp. liquid} \end{array}\right\} u_2 \cong u_{f@25°\text{C}} = 104.83 \text{ kJ/kg}$$

Analysis The mass of the steam is

$$m = \frac{V}{v_1} = \frac{20 \text{ m}^3}{0.032811 \text{ m}^3/\text{kg}} = 609.6 \text{ kg}$$

Then the total explosive energy of the steam is determined from

$$E_{\text{explosive}} = m(u_1 - u_2) = (609.6 \text{ kg})(3047.0 - 104.83)\text{kJ/kg} = \mathbf{1{,}793{,}436\ kJ}$$

which is equivalent to

$$\frac{1{,}793{,}436 \text{ kJ}}{3250 \text{ kJ/kg of TNT}} = \mathbf{551.8\ kg\ of\ TNT}$$

PROPRIETARY MATERIAL. © 2011 The McGraw-Hill Companies, Inc. Limited distribution permitted only to teachers and educators for course preparation. If you are a student using this Manual, you are using it without permission.

www.20file.org

4-153

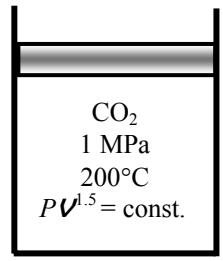

Carbon dioxide is compressed polytropically in a piston-cylinder device. The final temperature is to be determined treating the carbon dioxide as an ideal gas and a van der Waals gas.

Assumptions The process is quasi-equilibrium.

Properties The gas constant of carbon dioxide is R = 0.1889 kJ/kg·K (Table A-1).

Analysis (*a*) The initial specific volume is

$$v_1 = \frac{RT_1}{P_1} = \frac{(0.1889\ \text{kJ/kg}\cdot\text{K})(473\ \text{K})}{1000\ \text{kPa}} = 0.08935\ \text{m}^3/\text{kg}$$

From polytropic process expression,

$$v_2 = v_1\left(\frac{P_1}{P_2}\right)^{1/n} = (0.08935\ \text{m}^3/\text{kg})\left(\frac{1000}{3000}\right)^{1/1.5} = 0.04295\ \text{m}^3/\text{kg}$$

The final temperature is then

$$T_2 = \frac{P_2 v_2}{R} = \frac{(3000\ \text{kPa})(0.04295\ \text{m}^3/\text{kg})}{0.1889\ \text{kJ/kg}\cdot\text{K}} = \mathbf{682.1\ K}$$

(b) The van der Waals equation of state for carbon dioxide is

$$\left(P + \frac{365.8}{\bar{v}^2}\right)(\bar{v} - 0.0428) = R_u T$$

When this is applied to the initial state, the result is

$$\left(1000 + \frac{365.8}{\bar{v}_1^2}\right)(\bar{v}_1 - 0.0428) = (8.314)(473)$$

whose solution by iteration or by EES is

$$\bar{v}_1 = 3.882\ \text{m}^3/\text{kmol}$$

The final molar specific volume is then

$$\bar{v}_2 = \bar{v}_1\left(\frac{P_1}{P_2}\right)^{1/n} = (3.882\ \text{m}^3/\text{kmol})\left(\frac{1000}{3000}\right)^{1/1.5} = 1.866\ \text{m}^3/\text{kmol}$$

Substitution of the final molar specific volume into the van der Waals equation of state produces

$$T_2 = \frac{1}{R_u}\left(P + \frac{365.8}{\bar{v}^2}\right)(\bar{v} - 0.0428) = \frac{1}{8.314}\left(3000 + \frac{365.8}{(1.866)^2}\right)(1.866 - 0.0428) = \mathbf{680.9\ K}$$

PROPRIETARY MATERIAL. © 2011 The McGraw-Hill Companies, Inc. Limited distribution permitted only to teachers and educators for course preparation. If you are a student using this Manual, you are using it without permission.

www.20file.org

4-154

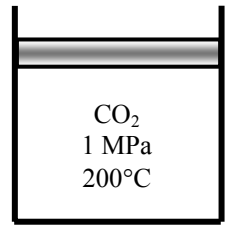

Carbon dioxide contained in a spring-loaded piston-cylinder device is compressed in a polytropic process. The final temperature is to be determined using the compressibility factor.

Properties The gas constant, the critical pressure, and the critical temperature of CO_2 are, from Table A-1,

$$R = 0.1889 \text{ kPa·m}^3\text{/kg·K}, \qquad T_{cr} = 304.2 \text{ K}, \qquad P_{cr} = 7.39 \text{ MPa}$$

Analysis From the compressibility chart at the initial state (Fig. A-15 or EES),

$$\left.\begin{aligned} T_{R1} &= \frac{T_1}{T_{cr}} = \frac{473 \text{ K}}{304.2 \text{ K}} = 1.55 \\ P_{R1} &= \frac{P_1}{P_{cr}} = \frac{1 \text{ MPa}}{7.39 \text{ MPa}} = 0.135 \end{aligned}\right\} Z_1 = 0.991$$

The specific volume does not change during the process. Then,

$$v_1 = v_2 = \frac{Z_1 R T_1}{P_1} = \frac{(0.991)(0.1889 \text{ kPa} \cdot \text{m}^3/\text{kg} \cdot \text{K})(473 \text{ K})}{1000 \text{ kPa}} = 0.08855 \text{ m}^3/\text{kg}$$

At the final state,

$$\left.\begin{aligned} P_{R2} &= \frac{P_2}{P_{cr}} = \frac{3 \text{ MPa}}{7.39 \text{ MPa}} = 0.406 \\ v_{R2} &= \frac{v_{2,\text{actual}}}{RT_{cr}/P_{cr}} = \frac{0.08855 \text{ m}^3/\text{kg}}{(0.1889 \text{ kPa} \cdot \text{m}^3/\text{kg} \cdot \text{K})(304.2 \text{ K})/(7390 \text{ kPa})} = 11.4 \end{aligned}\right\} Z_2 = 1.0$$

Thus,

$$T_2 = \frac{P_2 v_2}{Z_2 R} = \frac{(3000 \text{ kPa})(0.08855 \text{ m}^3/\text{kg})}{(1.0)(0.1889 \text{ kPa} \cdot \text{m}^3/\text{kg} \cdot \text{K})} = \mathbf{1406 \text{ K}}$$

PROPRIETARY MATERIAL. © 2011 The McGraw-Hill Companies, Inc. Limited distribution permitted only to teachers and educators for course preparation. If you are a student using this Manual, you are using it without permission.

www.20file.org

4-

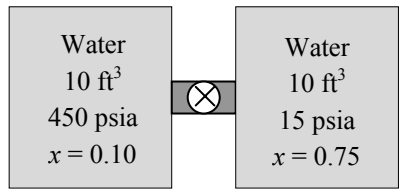

155E Two adiabatic tanks containing water at different states are connected by a valve. The valve is now opened, allowing the water vapor from the high-pressure tank to move to the low-pressure tank until the pressure in the two becomes equal. The final pressure and the final mass in each tank are to be determined.

Assumptions **1** The system is stationary and thus the kinetic and potential energy changes are zero. **2** There are no heat or work interactions involved

Analysis We take both tanks as the system. This is a closed system since no mass enters or leaves. The energy balance for this stationary closed system can be expressed as

$$\underbrace{E_{\text{in}} - E_{\text{out}}}_{\substack{\text{Net energy transfer}\\ \text{by heat, work, and mass}}} = \underbrace{\Delta E_{\text{system}}}_{\substack{\text{Change in internal, kinetic,}\\ \text{potential, etc. energies}}}$$

$$0 = \Delta U = U_2 - U_1 = 0$$

$$U_1 = U_2$$

$$m_{1,A}u_{1,A} + m_{1,B}u_{1,B} = m_{2,A}u_{2,A} + m_{2,B}u_{2,B}$$

where the high-pressure and low-pressure tanks are denoted by A and B, respectively. The specific volume in each tank is

$$\left.\begin{array}{l} P_{1,A} = 450 \text{ psia} \\ x_{1,A} = 0.10 \end{array}\right\} \begin{array}{l} v_{1,A} = v_f + xv_{fg} = 0.01955 + (0.10)(1.0324 - 0.01955) = 0.12084 \text{ ft}^3/\text{lbm} \\ u_{1,A} = u_f + xu_{fg} = 435.67 + (0.10)(683.52) = 504.02 \text{ Btu/lbm} \end{array}$$

$$\left.\begin{array}{l} P_{1,B} = 15 \text{ psia} \\ x_{1,B} = 0.75 \end{array}\right\} \begin{array}{l} v_{1,B} = v_f + xv_{fg} = 0.01672 + (0.75)(26.297 - 0.01672) = 19.727 \text{ ft}^3/\text{lbm} \\ u_{1,B} = u_f + xu_{fg} = 181.16 + (0.75)(896.52) = 853.55 \text{ Btu/lbm} \end{array}$$

The total mass contained in the tanks is

$$m = \frac{V_A}{v_{1,A}} + \frac{V_B}{v_{1,B}} = \frac{10 \text{ ft}^3}{0.12084 \text{ ft}^3/\text{lbm}} + \frac{10 \text{ ft}^3}{19.727 \text{ ft}^3/\text{lbm}} = 82.75 + 0.5069 = 83.26 \text{ lbm}$$

Similarly, the initial total internal energy contained in both tanks is

$$U_1 = m_{1,A}u_{1,A} + m_{1,B}u_{1,B} = (82.75)(504.02) + (0.5069)(853.55) = 42{,}155 \text{ kJ}$$

The internal energy and the specific volume are

$$u_1 = u_2 = \frac{U_1}{m} = \frac{42{,}155 \text{ Btu}}{83.26 \text{ lbm}} = 506.3 \text{ Btu/lbm}$$

$$v_1 = v_2 = \frac{V}{m} = \frac{20 \text{ ft}^3}{83.26 \text{ lbm}} = 0.2402 \text{ ft}^3/\text{lbm}$$

Now, the final state is fixed. The pressure in this state may be obtained by iteration in water tables (Table A-5E). We used EES to get the exact result:

$$P_2 = \mathbf{313 \text{ psia}}$$

Since the specific volume is now the same in both tanks, and both tanks have the same volume, the mass is equally divided between the tanks at the end of this process,

$$m_{2,A} = m_{2,B} = \frac{m}{2} = \frac{83.26 \text{ lbm}}{2} = \mathbf{41.63 \text{ lbm}}$$

PROPRIETARY MATERIAL. © 2011 The McGraw-Hill Companies, Inc. Limited distribution permitted only to teachers and educators for course preparation. If you are a student using this Manual, you are using it without permission.

www.20file.org

Fundamentals of Engineering (FE) Exam Problems

4-156 A frictionless piston-cylinder device and a rigid tank contain 3 kmol of an ideal gas at the same temperature, pressure and volume. Now heat is transferred, and the temperature of both systems is raised by 10°C. The amount of extra heat that must be supplied to the gas in the cylinder that is maintained at constant pressure is

(a) 0 kJ (b) 27 kJ (c) 83 kJ (d) 249 kJ (e) 300 kJ

Answer (d) 249 kJ

Solution Solved by EES Software. Solutions can be verified by copying-and-pasting the following lines on a blank EES screen. (Similar problems and their solutions can be obtained easily by modifying numerical values).

```
"Note that Cp-Cv=R, and thus Q_diff=m*R*dT=N*Ru*dT"
N=3 "kmol"
Ru=8.314 "kJ/kmol.K"
T_change=10
Q_diff=N*Ru*T_change

"Some Wrong Solutions with Common Mistakes:"
W1_Qdiff=0 "Assuming they are the same"
W2_Qdiff=Ru*T_change  "Not using mole numbers"
W3_Qdiff=Ru*T_change/N "Dividing by N instead of multiplying"
W4_Qdiff=N*Rair*T_change; Rair=0.287  "using R instead of Ru"
```

4-157 The specific heat of a material is given in a strange unit to be C = 3.60 kJ/kg.°F. The specific heat of this material in the SI units of kJ/kg.°C is

(a) 2.00 kJ/kg.°C (b) 3.20 kJ/kg.°C (c) 3.60 kJ/kg.°C (d) 4.80 kJ/kg.°C (e) 6.48 kJ/kg.°C

Answer (e) 6.48 kJ/kg.°C

Solution Solved by EES Software. Solutions can be verified by copying-and-pasting the following lines on a blank EES screen. (Similar problems and their solutions can be obtained easily by modifying numerical values).

```
C=3.60 "kJ/kg.F"
C_SI=C*1.8 "kJ/kg.C"

"Some Wrong Solutions with Common Mistakes:"
W1_C=C "Assuming they are the same"
W2_C=C/1.8 "Dividing by 1.8 instead of multiplying"
```

PROPRIETARY MATERIAL. © 2011 The McGraw-Hill Companies, Inc. Limited distribution permitted only to teachers and educators for course preparation. If you are a student using this Manual, you are using it without permission.

www.20file.org

4-158 A 3-m^3 rigid tank contains nitrogen gas at 500 kPa and 300 K. Now heat is transferred to the nitrogen in the tank and the pressure of nitrogen rises to 800 kPa. The work done during this process is

(a) 500 kJ (b) 1500 kJ (c) 0 kJ (d) 900 kJ (e) 2400 kJ

Answer (b) 0 kJ

Solution Solved by EES Software. Solutions can be verified by copying-and-pasting the following lines on a blank EES screen. (Similar problems and their solutions can be obtained easily by modifying numerical values).

```
V=3 "m^3"
P1=500 "kPa"
T1=300 "K"
P2=800 "kPa"
W=0 "since constant volume"

"Some Wrong Solutions with Common Mistakes:"
R=0.297
W1_W=V*(P2-P1) "Using W=V*DELTAP"
W2_W=V*P1
W3_W=V*P2
W4_W=R*T1*ln(P1/P2)
```

4-159 A 0.5-m^3 cylinder contains nitrogen gas at 600 kPa and 300 K. Now the gas is compressed isothermally to a volume of 0.1 m^3. The work done on the gas during this compression process is

(a) 720 kJ (b) 483 kJ (c) 240 kJ (d) 175 kJ (e) 143 kJ

Answer (b) 483 kJ

Solution Solved by EES Software. Solutions can be verified by copying-and-pasting the following lines on a blank EES screen. (Similar problems and their solutions can be obtained easily by modifying numerical values).

```
R=8.314/28
V1=0.5 "m^3"
V2=0.1 "m^3"
P1=600 "kPa"
T1=300 "K"
P1*V1=m*R*T1
W=m*R*T1* ln(V2/V1) "constant temperature"

"Some Wrong Solutions with Common Mistakes:"
W1_W=R*T1* ln(V2/V1)   "Forgetting m"
W2_W=P1*(V1-V2) "Using V*DeltaP"
P1*V1/T1=P2*V2/T1
W3_W=(V1-V2)*(P1+P2)/2 "Using P_ave*Delta V"
W4_W=P1*V1-P2*V2 "Using W=P1V1-P2V2"
```

PROPRIETARY MATERIAL. © 2011 The McGraw-Hill Companies, Inc. Limited distribution permitted only to teachers and educators for course preparation. If you are a student using this Manual, you are using it without permission.

www.20file.org

4-160 A well-sealed room contains 60 kg of air at 200 kPa and 25°C. Now solar energy enters the room at an average rate of 0.8 kJ/s while a 120-W fan is turned on to circulate the air in the room. If heat transfer through the walls is negligible, the air temperature in the room in 30 min will be

(a) 25.6°C (b) 49.8°C (c) 53.4°C (d) 52.5°C (e) 63.4°C

Answer (e) 63.4°C

Solution Solved by EES Software. Solutions can be verified by copying-and-pasting the following lines on a blank EES screen. (Similar problems and their solutions can be obtained easily by modifying numerical values).

```
R=0.287 "kJ/kg.K"
Cv=0.718 "kJ/kg.K"
m=60 "kg"
P1=200 "kPa"
T1=25 "C"
Qsol=0.8 "kJ/s"
time=30*60 "s"
Wfan=0.12 "kJ/s"
"Applying energy balance E_in-E_out=dE_system gives"
time*(Wfan+Qsol)=m*Cv*(T2-T1)

"Some Wrong Solutions with Common Mistakes:"
Cp=1.005 "kJ/kg.K"
time*(Wfan+Qsol)=m*Cp*(W1_T2-T1)  "Using Cp instead of Cv "
time*(-Wfan+Qsol)=m*Cv*(W2_T2-T1) "Subtracting Wfan instead of adding"
time*Qsol=m*Cv*(W3_T2-T1) "Ignoring Wfan"
time*(Wfan+Qsol)/60=m*Cv*(W4_T2-T1) "Using min for time instead of s"
```

4-161 A 2-kW baseboard electric resistance heater in a vacant room is turned on and kept on for 15 min. The mass of the air in the room is 75 kg, and the room is tightly sealed so that no air can leak in or out. The temperature rise of air at the end of 15 min is

(a) 8.5°C (b) 12.4°C (c) 24.0°C (d) 33.4°C (e) 54.8°C

Answer (d) 33.4°C

Solution Solved by EES Software. Solutions can be verified by copying-and-pasting the following lines on a blank EES screen. (Similar problems and their solutions can be obtained easily by modifying numerical values).

```
R=0.287 "kJ/kg.K"
Cv=0.718 "kJ/kg.K"
m=75 "kg"
time=15*60 "s"
W_e=2 "kJ/s"
"Applying energy balance E_in-E_out=dE_system gives"
time*W_e=m*Cv*DELTAT "kJ"

"Some Wrong Solutions with Common Mistakes:"
Cp=1.005 "kJ/kg.K"
time*W_e=m*Cp*W1_DELTAT "Using Cp instead of Cv"
time*W_e/60=m*Cv*W2_DELTAT "Using min for time instead of s"
```

PROPRIETARY MATERIAL. © 2011 The McGraw-Hill Companies, Inc. Limited distribution permitted only to teachers and educators for course preparation. If you are a student using this Manual, you are using it without permission.

www.20file.org

4-162 A room contains 75 kg of air at 100 kPa and 15°C. The room has a 250-W refrigerator (the refrigerator consumes 250 W of electricity when running), a 120-W TV, a 1.8-kW electric resistance heater, and a 50-W fan. During a cold winter day, it is observed that the refrigerator, the TV, the fan, and the electric resistance heater are running continuously but the air temperature in the room remains constant. The rate of heat loss from the room that day is

(a) 5832 kJ/h (b) 6192 kJ/h (c) 7560 kJ/h (d) 7632 kJ/h (e) 7992 kJ/h

Answer (e) 7992 kJ/h

Solution Solved by EES Software. Solutions can be verified by copying-and-pasting the following lines on a blank EES screen. (Similar problems and their solutions can be obtained easily by modifying numerical values).

```
R=0.287 "kJ/kg.K"
Cv=0.718 "kJ/kg.K"
m=75 "kg"
P_1=100 "kPa"
T_1=15 "C"
time=30*60 "s"
W_ref=0.250 "kJ/s"
W_TV=0.120 "kJ/s"
W_heater=1.8 "kJ/s"
W_fan=0.05 "kJ/s"

"Applying energy balance E_in-E_out=dE_system gives E_out=E_in since T=constant and dE=0"
E_gain=W_ref+W_TV+W_heater+W_fan
Q_loss=E_gain*3600 "kJ/h"

"Some Wrong Solutions with Common Mistakes:"
E_gain1=-W_ref+W_TV+W_heater+W_fan "Subtracting Wrefrig instead of adding"
W1_Qloss=E_gain1*3600 "kJ/h"
E_gain2=W_ref+W_TV+W_heater-W_fan "Subtracting Wfan instead of adding"
W2_Qloss=E_gain2*3600 "kJ/h"
E_gain3=-W_ref+W_TV+W_heater-W_fan "Subtracting Wrefrig and Wfan instead of adding"
W3_Qloss=E_gain3*3600 "kJ/h"
E_gain4=W_ref+W_heater+W_fan "Ignoring the TV"
W4_Qloss=E_gain4*3600 "kJ/h"
```

PROPRIETARY MATERIAL. © 2011 The McGraw-Hill Companies, Inc. Limited distribution permitted only to teachers and educators for course preparation. If you are a student using this Manual, you are using it without permission.

www.20file.org

4-163 A piston-cylinder device contains 5 kg of air at 400 kPa and 30°C. During a quasi-equilibrium isothermal expansion process, 15 kJ of boundary work is done by the system, and 3 kJ of paddle-wheel work is done on the system. The heat transfer during this process is

(a) 12 kJ (b) 18 kJ (c) 2.4 kJ (d) 3.5 kJ (e) 60 kJ

Answer (a) 12 kJ

Solution Solved by EES Software. Solutions can be verified by copying-and-pasting the following lines on a blank EES screen. (Similar problems and their solutions can be obtained easily by modifying numerical values).

```
R=0.287 "kJ/kg.K"
Cv=0.718 "kJ/kg.K"
m=5 "kg"
P_1=400 "kPa"
T=30 "C"
Wout_b=15 "kJ"
Win_pw=3 "kJ"
"Noting that T=constant and thus dE_system=0, applying energy balance E_in-E_out=dE_system gives"
Q_in+Win_pw-Wout_b=0

"Some Wrong Solutions with Common Mistakes:"
W1_Qin=Q_in/Cv "Dividing by Cv"
W2_Qin=Win_pw+Wout_b "Adding both quantities"
W3_Qin=Win_pw "Setting it equal to paddle-wheel work"
W4_Qin=Wout_b "Setting it equal to boundaru work"
```

PROPRIETARY MATERIAL. © 2011 The McGraw-Hill Companies, Inc. Limited distribution permitted only to teachers and educators for course preparation. If you are a student using this Manual, you are using it without permission.

www.20file.org

4-164 A container equipped with a resistance heater and a mixer is initially filled with 3.6 kg of saturated water vapor at 120°C. Now the heater and the mixer are turned on; the steam is compressed, and there is heat loss to the surrounding air. At the end of the process, the temperature and pressure of steam in the container are measured to be 300°C and 0.5 MPa. The net energy transfer to the steam during this process is

(a) 274 kJ (b) 914 kJ (c) 1213 kJ (d) 988 kJ (e) 1291 kJ

Answer (d) 988 kJ

Solution Solved by EES Software. Solutions can be verified by copying-and-pasting the following lines on a blank EES screen. (Similar problems and their solutions can be obtained easily by modifying numerical values).

```
m=3.6 "kg"
T1=120 "C"
x1=1 "saturated vapor"
P2=500 "kPa"
T2=300 "C"
u1=INTENERGY(Steam_IAPWS,T=T1,x=x1)
u2=INTENERGY(Steam_IAPWS,T=T2,P=P2)
"Noting that Eout=0 and dU_system=m*(u2-u1), applying energy balance E_in-E_out=dE_system gives"
E_out=0
E_in=m*(u2-u1)

"Some Wrong Solutions with Common Mistakes:"
Cp_steam=1.8723 "kJ/kg.K"
Cv_steam=1.4108 "kJ/kg.K"
W1_Ein=m*Cp_Steam*(T2-T1) "Assuming ideal gas and using Cp"
W2_Ein=m*Cv_steam*(T2-T1) "Assuming ideal gas and using Cv"
W3_Ein=u2-u1 "Not using mass"
h1=ENTHALPY(Steam_IAPWS,T=T1,x=x1)
h2=ENTHALPY(Steam_IAPWS,T=T2,P=P2)
W4_Ein=m*(h2-h1)  "Using enthalpy"
```

PROPRIETARY MATERIAL. © 2011 The McGraw-Hill Companies, Inc. Limited distribution permitted only to teachers and educators for course preparation. If you are a student using this Manual, you are using it without permission.

www.20file.org

4-165 A 6-pack canned drink is to be cooled from 18°C to 3°C. The mass of each canned drink is 0.355 kg. The drinks can be treated as water, and the energy stored in the aluminum can itself is negligible. The amount of heat transfer from the 6 canned drinks is

(a) 22 kJ (b) 32 kJ (c) 134 kJ (d) 187 kJ (e) 223 kJ

Answer (c) 134 kJ

Solution Solved by EES Software. Solutions can be verified by copying-and-pasting the following lines on a blank EES screen. (Similar problems and their solutions can be obtained easily by modifying numerical values).

```
C=4.18 "kJ/kg.K"
m=6*0.355 "kg"
T1=18 "C"
T2=3 "C"
DELTAT=T2-T1 "C"
"Applying energy balance E_in-E_out=dE_system and noting that dU_system=m*C*DELTAT gives"
-Q_out=m*C*DELTAT "kJ"

"Some Wrong Solutions with Common Mistakes:"
-W1_Qout=m*C*DELTAT/6 "Using one can only"
-W2_Qout=m*C*(T1+T2) "Adding temperatures instead of subtracting"
-W3_Qout=m*1.0*DELTAT  "Using specific heat of air or forgetting specific heat"
```

4-166 A glass of water with a mass of 0.45 kg at 20°C is to be cooled to 0°C by dropping ice cubes at 0°C into it. The latent heat of fusion of ice is 334 kJ/kg, and the specific heat of water is 4.18 kJ/kg.°C. The amount of ice that needs to be added is

(a) 56 g (b) 113 g (c) 124 g (d) 224 g (e) 450 g

Answer (b) 113 g

Solution Solved by EES Software. Solutions can be verified by copying-and-pasting the following lines on a blank EES screen. (Similar problems and their solutions can be obtained easily by modifying numerical values).

```
C=4.18 "kJ/kg.K"
h_melting=334 "kJ/kg.K"
m_w=0.45 "kg"
T1=20 "C"
T2=0 "C"
DELTAT=T2-T1 "C"
"Noting that there is no energy transfer with the surroundings and the latent heat of melting of ice is
transferred form the water, and applying energy balance E_in-E_out=dE_system to ice+water gives"
dE_ice+dE_w=0
dE_ice=m_ice*h_melting
dE_w=m_w*C*DELTAT "kJ"

"Some Wrong Solutions with Common Mistakes:"
W1_mice*h_melting*(T1-T2)+m_w*C*DELTAT=0  "Multiplying h_latent by temperature difference"
W2_mice=m_w "taking mass of water to be equal to the mass of ice"
```

PROPRIETARY MATERIAL. © 2011 The McGraw-Hill Companies, Inc. Limited distribution permitted only to teachers and educators for course preparation. If you are a student using this Manual, you are using it without permission.

www.20file.org

4-167 A 2-kW electric resistance heater submerged in 5-kg water is turned on and kept on for 10 min. During the process, 300 kJ of heat is lost from the water. The temperature rise of water is

(a) 0.4°C (b) 43.1°C (c) 57.4°C (d) 71.8°C (e) 180.0°C

Answer (b) 43.1°C

Solution Solved by EES Software. Solutions can be verified by copying-and-pasting the following lines on a blank EES screen. (Similar problems and their solutions can be obtained easily by modifying numerical values).

```
C=4.18 "kJ/kg.K"
m=5 "kg"
Q_loss=300 "kJ"
time=10*60 "s"
W_e=2 "kJ/s"
"Applying energy balance E_in-E_out=dE_system gives"
time*W_e-Q_loss = dU_system
dU_system=m*C*DELTAT "kJ"

"Some Wrong Solutions with Common Mistakes:"
time*W_e = m*C*W1_T "Ignoring heat loss"
time*W_e+Q_loss = m*C*W2_T  "Adding heat loss instead of subtracting"
time*W_e-Q_loss = m*1.0*W3_T "Using specific heat of air or not using specific heat"
```

4-168 1.5 kg of liquid water initially at 12°C is to be heated to 95°C in a teapot equipped with a 800 W electric heating element inside. The specific heat of water can be taken to be 4.18 kJ/kg.°C, and the heat loss from the water during heating can be neglected. The time it takes to heat the water to the desired temperature is

(a) 5.9 min (b) 7.3 min (c) 10.8 min (d) 14.0 min (e) 17.0 min

Answer (c) 10.8 min

Solution Solved by EES Software. Solutions can be verified by copying-and-pasting the following lines on a blank EES screen. (Similar problems and their solutions can be obtained easily by modifying numerical values).

```
C=4.18 "kJ/kg.K"
m=1.5 "kg"
T1=12 "C"
T2=95 "C"
Q_loss=0 "kJ"
W_e=0.8 "kJ/s"
"Applying energy balance E_in-E_out=dE_system gives"
(time*60)*W_e-Q_loss = dU_system  "time in minutes"
dU_system=m*C*(T2-T1) "kJ"

"Some Wrong Solutions with Common Mistakes:"
W1_time*60*W_e-Q_loss = m*C*(T2+T1) "Adding temperatures instead of subtracting"
W2_time*60*W_e-Q_loss = C*(T2-T1) "Not using mass"
```

PROPRIETARY MATERIAL. © 2011 The McGraw-Hill Companies, Inc. Limited distribution permitted only to teachers and educators for course preparation. If you are a student using this Manual, you are using it without permission.

www.20file.org

4-169 An ordinary egg with a mass of 0.1 kg and a specific heat of 3.32 kJ/kg.°C is dropped into boiling water at 95°C. If the initial temperature of the egg is 5°C, the maximum amount of heat transfer to the egg is

(a) 12 kJ (b) 30 kJ (c) 24 kJ (d) 18 kJ (e) infinity

Answer (b) 30 kJ

Solution Solved by EES Software. Solutions can be verified by copying-and-pasting the following lines on a blank EES screen. (Similar problems and their solutions can be obtained easily by modifying numerical values).

```
C=3.32 "kJ/kg.K"
m=0.1 "kg"
T1=5 "C"
T2=95 "C"
"Applying energy balance E_in-E_out=dE_system gives"
E_in = dU_system
dU_system=m*C*(T2-T1) "kJ"

"Some Wrong Solutions with Common Mistakes:"
W1_Ein = m*C*T2  "Using T2 only"
W2_Ein=m*(ENTHALPY(Steam_IAPWS,T=T2,x=1)-ENTHALPY(Steam_IAPWS,T=T2,x=0))  "Using h_fg"
```

4-170 An apple with an average mass of 0.18 kg and average specific heat of 3.65 kJ/kg.°C is cooled from 22°C to 5°C. The amount of heat transferred from the apple is

(a) 0.85 kJ (b) 62.1 kJ (c) 17.7 kJ (d) 11.2 kJ (e) 7.1 kJ

Answer (d) 11.2 kJ

Solution Solved by EES Software. Solutions can be verified by copying-and-pasting the following lines on a blank EES screen. (Similar problems and their solutions can be obtained easily by modifying numerical values).

```
C=3.65 "kJ/kg.K"
m=0.18 "kg"
T1=22 "C"
T2=5 "C"
"Applying energy balance E_in-E_out=dE_system gives"
-Q_out = dU_system
dU_system=m*C*(T2-T1) "kJ"

"Some Wrong Solutions with Common Mistakes:"
-W1_Qout =C*(T2-T1) "Not using mass"
-W2_Qout =m*C*(T2+T1) "adding temperatures"
```

PROPRIETARY MATERIAL. © 2011 The McGraw-Hill Companies, Inc. Limited distribution permitted only to teachers and educators for course preparation. If you are a student using this Manual, you are using it without permission.

www.20file.org

4-171 The specific heat at constant pressure for an ideal gas is given by $c_p = 0.9+(2.7\times10^{-4})T$ (kJ/kg · K) where T is in kelvin. The change in the enthalpy for this ideal gas undergoing a process in which the temperature changes from 27 to 47°C is most nearly

(a) 19.7 kJ/kg (b) 22.0 kJ/kg (c) 25.5 kJ/kg (d) 29.7 kJ/kg (e) 32.1 kJ/kg

Answer (a) 19.7 kJ/kg

Solution Solved by EES Software. Solutions can be verified by copying-and-pasting the following lines on a blank EES screen. (Similar problems and their solutions can be obtained easily by modifying numerical values).

```
T1=(27+273) [K]
T2=(47+273) [K]
"Performing the necessary integration, we obtain"
DELTAh=0.9*(T2-T1)+2.7E-4/2*(T2^2-T1^2)
```

4–172 The specific heat at constant volume for an ideal gas is given by $c_v = 0.7+(2.7\times10^{-4})T$ (kJ/kg · K) where T is in kelvin. The change in the enthalpy for this ideal gas undergoing a process in which the temperature changes from 27 to 127°C is most nearly

(a) 70 kJ/kg (b) 72.1 kJ/kg (c) 79.5 kJ/kg (d) 82.1 kJ/kg (e) 84.0 kJ/kg

Answer (c) 79.5 kJ/kg

Solution Solved by EES Software. Solutions can be verified by copying-and-pasting the following lines on a blank EES screen. (Similar problems and their solutions can be obtained easily by modifying numerical values).

```
T1=(27+273) [K]
T2=(127+273) [K]
"Performing the necessary integration, we obtain"
DELTAh=0.7*(T2-T1)+2.7E-4/2*(T2^2-T1^2)
```

PROPRIETARY MATERIAL. © 2011 The McGraw-Hill Companies, Inc. Limited distribution permitted only to teachers and educators for course preparation. If you are a student using this Manual, you are using it without permission.

www.20file.org

4-173 An ideal gas has a gas constant R = 0.3 kJ/kg·K and a constant-volume specific heat c_v = 0.7 kJ/kg·K. If the gas has a temperature change of 100°C, choose the correct answer for each of the following:

1. The change in enthalpy is, in kJ/kg

(*a*) 30 (*b*) 70 (*c*) 100 (*d*) insufficient information to determine

Answer (c) 100

2. The change in internal energy is, in kJ/kg

(*a*) 30 (*b*) 70 (*c*) 100 (*d*) insufficient information to determine

Answer (b) 70

3. The work done is, in kJ/kg

(*a*) 30 (*b*) 70 (*c*) 100 (*d*) insufficient information to determine

Answer (d) insufficient information to determine

4. The heat transfer is, in kJ/kg

(*a*) 30 (*b*) 70 (*c*) 100 (*d*) insufficient information to determine

Answer (d) insufficient information to determine

5. The change in the pressure-volume product is, in kJ/kg

(*a*) 30 (*b*) 70 (*c*) 100 (*d*) insufficient information to determine

Answer (a) 30

Solution Solved by EES Software. Solutions can be verified by copying-and-pasting the following lines on a blank EES screen. (Similar problems and their solutions can be obtained easily by modifying numerical values).

```
R=0.3 [kJ/kg-K]
c_v=0.7  [kJ/kg-K]
DELTAT=100 [K]

"(I)"
c_p=R+c_v
DELTAh=c_p*DELTAT
"(II)"
DELTAu=c_v*DELTAT
"(V)"
PV=R*DELTAT
```

PROPRIETARY MATERIAL. © 2011 The McGraw-Hill Companies, Inc. Limited distribution permitted only to teachers and educators for course preparation. If you are a student using this Manual, you are using it without permission.

www.20file.org

4-174 An ideal gas undergoes a constant temperature (isothermal) process in a closed system. The heat transfer and work are, respectively

(*a*) 0, $-c_v\Delta T$ (*b*) $c_v\Delta T$, 0 (*c*) $c_p\Delta T$, $R\Delta T$ (*d*) $R\ln(T_2/T_1)$, $R\ln(T_2/T_1)$

Answer (*d*) $R\ln(T_2/T_1)$, $R\ln(T_2/T_1)$

4-175 An ideal gas under goes a constant volume (isochoric) process in a closed system. The heat transfer and work are, respectively

(*a*) 0, $-c_v\Delta T$ (*b*) $c_v\Delta T$, 0 (*c*) $c_p\Delta T$, $R\Delta T$ (*d*) $R\ln(T_2/T_1)$, $R\ln(T_2/T_1)$

Answer (*b*) $c_v\Delta T$, 0

4-176 An ideal gas under goes a constant pressure (isobaric) process in a closed system. The heat transfer and work are, respectively

(*a*) 0, $-c_v\Delta T$ (*b*) $c_v\Delta T$, 0 (*c*) $c_p\Delta T$, $R\Delta T$ (*d*) $R\ln(T_2/T_1)$, $R\ln(T_2/T_1)$

Answer (*c*) $c_p\Delta T$, $R\Delta T$

4-177 An ideal gas under goes a constant entropy (isentropic) process in a closed system. The heat transfer and work are, respectively

(*a*) 0, $-c_v\Delta T$ (*b*) $c_v\Delta T$, 0 (*c*) $c_p\Delta T$, $R\Delta T$ (*d*) $R\ln(T_2/T_1)$, $R\ln(T_2/T_1)$

Answer (*a*) 0, $-c_v\Delta T$

4-178 … 4-183 Design and Essay Problems

4-182 A claim that fruits and vegetables are cooled by 6°C for each percentage point of weight loss as moisture during vacuum cooling is to be evaluated.

Analysis Assuming the fruits and vegetables are cooled from 30ºC and 0ºC, the average heat of vaporization can be taken to be 2466 kJ/kg, which is the value at 15ºC, and the specific heat of products can be taken to be 4 kJ/kg.ºC. Then the vaporization of 0.01 kg water will lower the temperature of 1 kg of produce by 24.66/4 = 6ºC. Therefore, the vacuum cooled products will lose 1 percent moisture for each 6ºC drop in temperature. Thus the claim is **reasonable**.

PROPRIETARY MATERIAL. © 2011 The McGraw-Hill Companies, Inc. Limited distribution permitted only to teachers and educators for course preparation. If you are a student using this Manual, you are using it without permission.